FOR OFFICIAL USE

National Qualifications 2017

Mark

X735/76/01 Graphic Communication

WEDNESDAY, 10 MAY

1:00 PM – 3:00 PM

X735760 1

Fill in these boxes and read what is printed below.

Full name of centre

Town

Forename(s)

Surname

Number of seat

Date of birth

Day

Month

Year

Scottish candidate number

Total marks — 70

Attempt ALL questions.

All dimensions are in mm.

All technical sketches and drawings use third angle projection.

You may use rulers, compasses or trammels for measuring.

In all questions you may use sketches and annotations to support your answer if you wish.

Write your answers clearly in the spaces provided in this booklet. Additional space for answers is provided at the end of this booklet. If you use this space you must clearly identify the question number you are attempting.

Use **blue** or **black** ink.

Before leaving the examination room you must give this booklet to the Invigilator; if you do not, you may lose all the marks for this paper.

SQA ©

X735760101

Downloaded free from https://sqa.my/

A/HTP

Total marks — 70

Attempt ALL questions

MARKS | DO NOT WRITE IN THIS MARGIN

1.

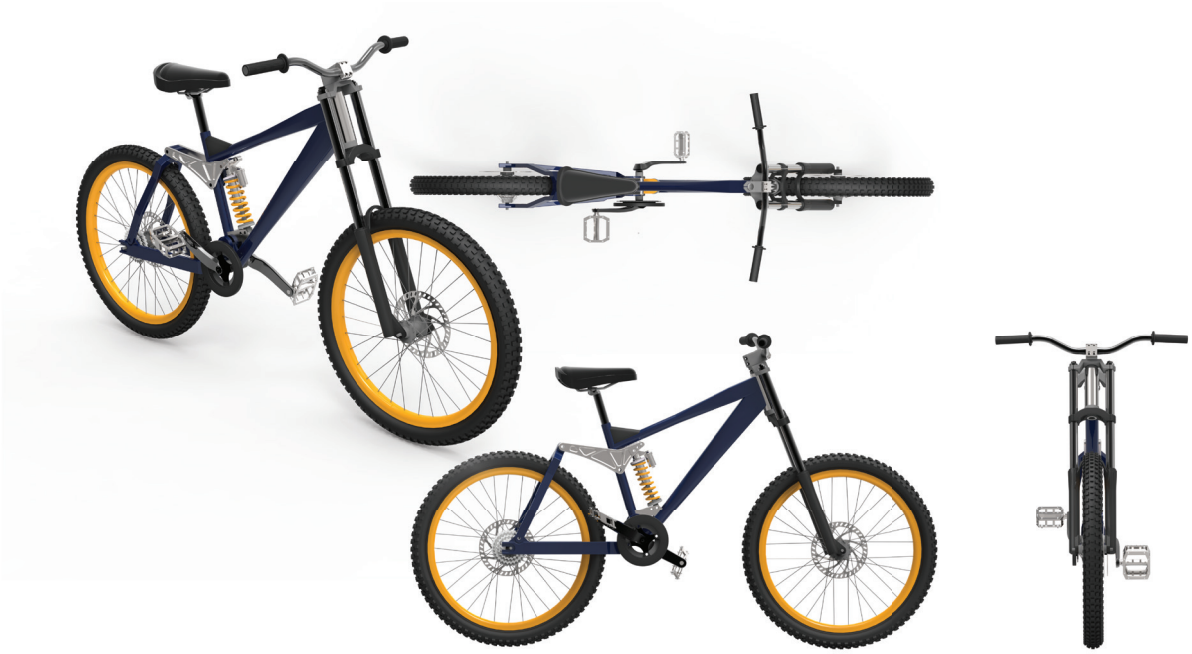

A CAD technician created a 3D model of the bicycle, shown below.

(a) (i) Describe, giving two reasons, how a 3D CAD model can be used to aid production. **2**

(ii) Describe, giving two reasons, how the 3D CAD model can be used to support manufacture through testing. **2**

1. (continued)

MARKS | DO NOT WRITE IN THIS MARGIN

(b)

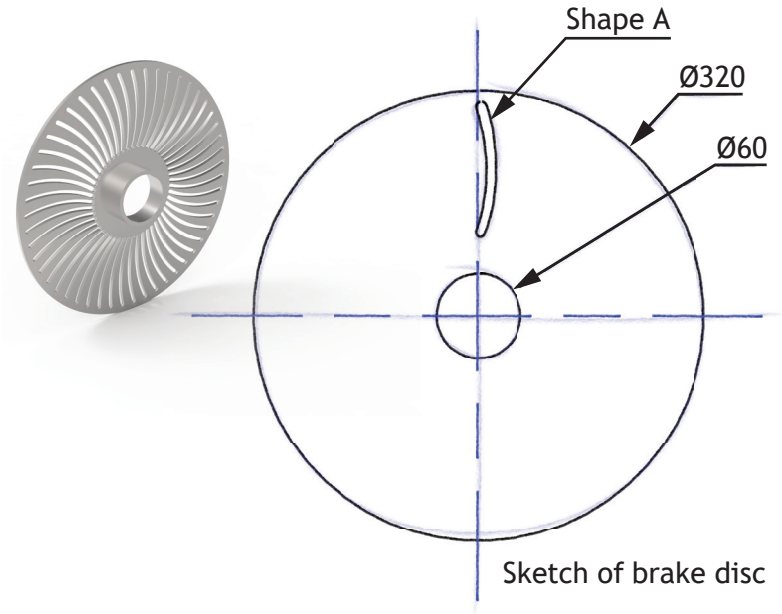

A new brake disc design was requested for the bicycle.

Shape A was to be repeated 60 times. State the CAD edit that would be used to create the feature. **1**

_____

_____

[Turn over

1. (continued)

MARKS | DO NOT WRITE IN THIS MARGIN

(c)

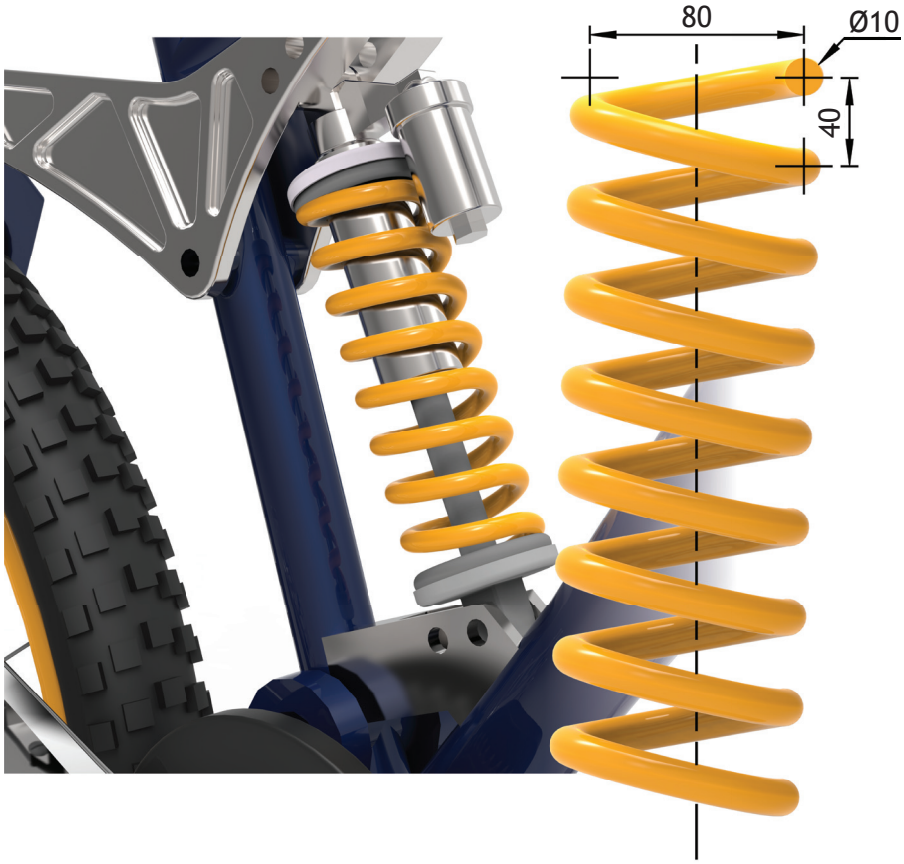

The bicycle uses a spring as part of the suspension system, shown below.

The spring was modelled as a separate component using 3D CAD.

Describe the 3D CAD technique used to model the spring. **3**

You must make reference to the dimensions above.

You may use sketches to illustrate your answer.

1. (continued)

MARKS | DO NOT WRITE IN THIS MARGIN

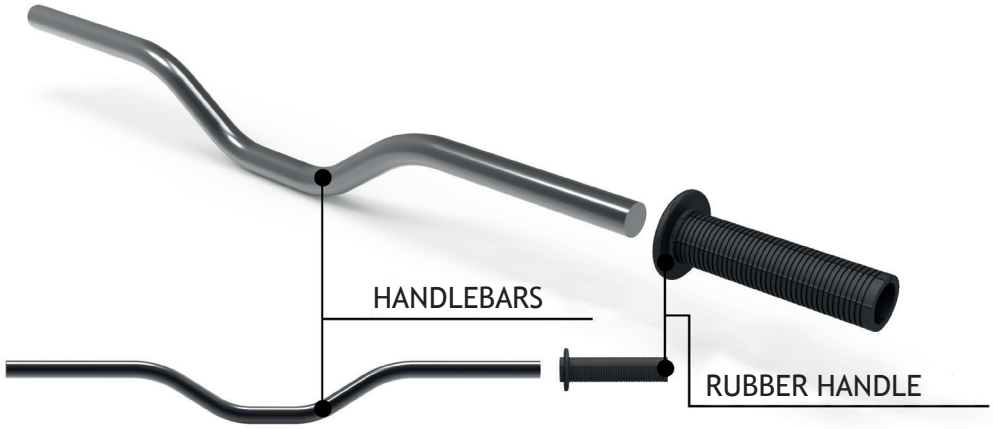

(d) The handlebars were 3D CAD modelled as a single component.
Describe the modelling technique used to generate the component. **2**
You may use sketches to illustrate your answer.

Rubber handles were required to cover the handlebars.
The CAD technician used top down modelling to create the rubber handles.

(e) Describe two advantages of **top down modelling** in relation to these components. **2**

_____

_____

_____

_____

_____

X735760105

1. (continued)

DO NOT WRITE IN THIS MARGIN

(f)

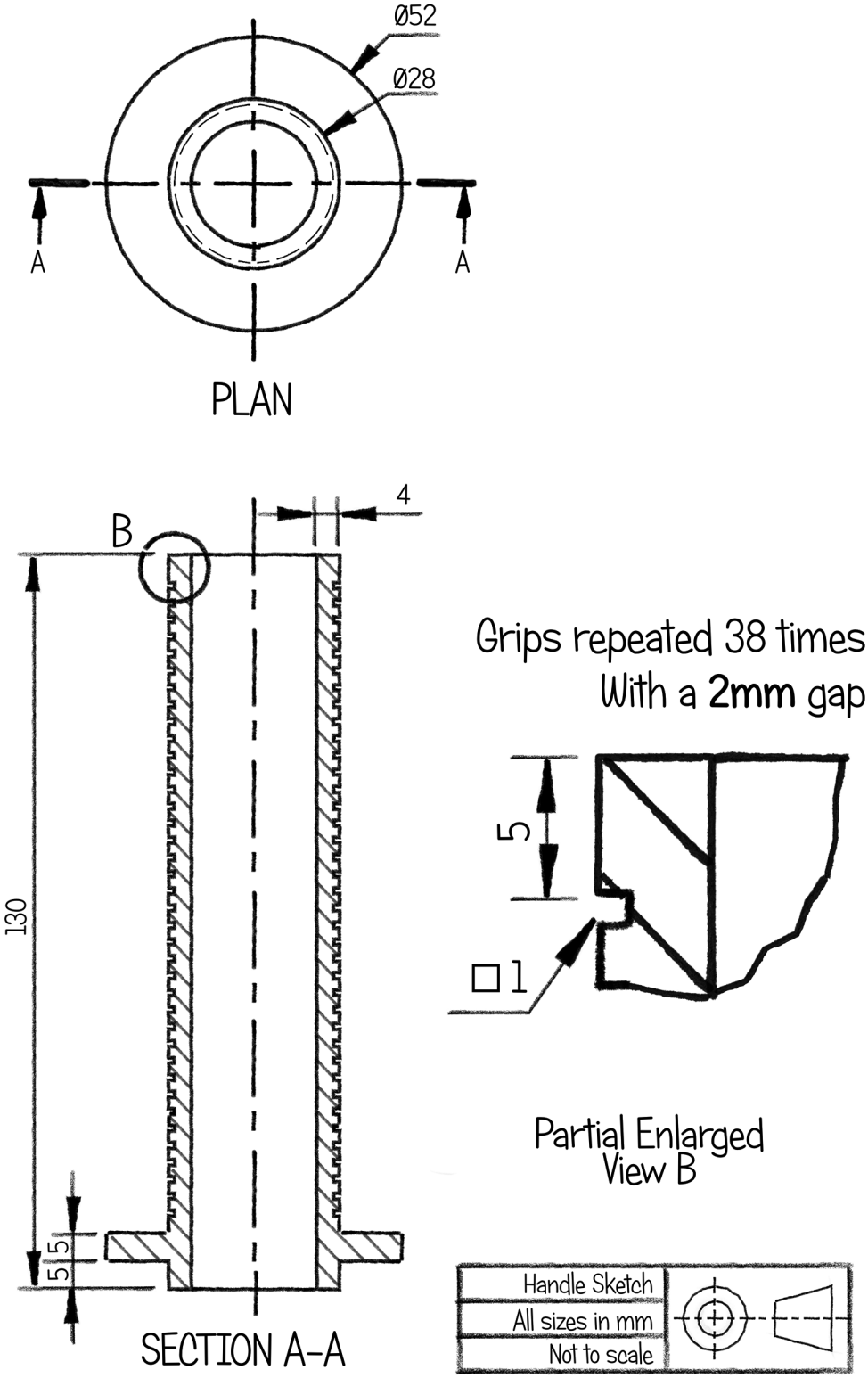

The shape of the rubber handle was sketched prior to being modelled using 3D CAD.

The orthographic sketch of the rubber handle is shown below.

1. (f) (continued)

MARKS | DO NOT WRITE IN THIS MARGIN

Describe the 3D CAD technique used to model the rubber handle with reference to the dimensions in the sketch of the handle (shown opposite). **6**

You may use sketches to illustrate your answer.

1. (continued)

MARKS | DO NOT WRITE IN THIS MARGIN

(g)

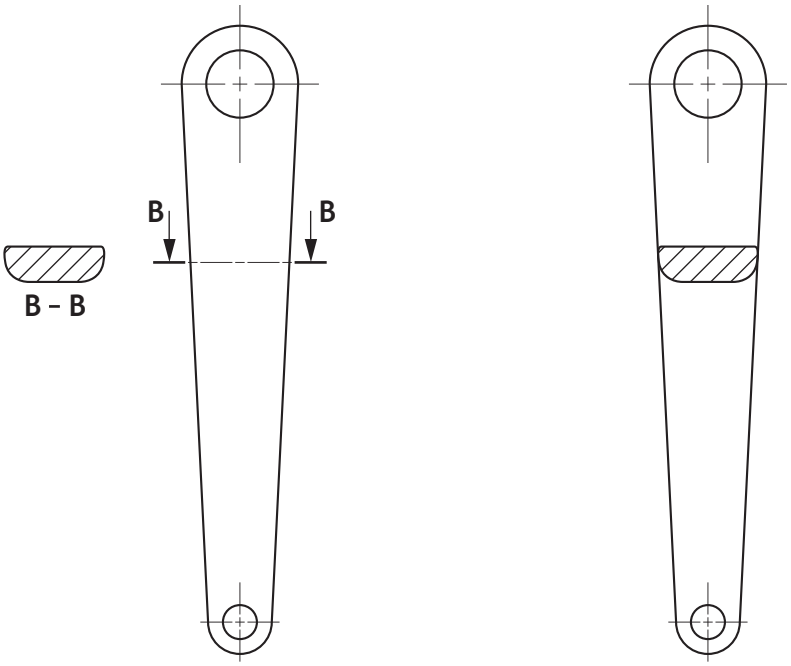

Figure 1 Figure 2

Two sectional views of the bicycle crank are shown below.

(i) State the type of sectional view shown in Figure 1. **1**

_____

(ii) State the type of sectional view shown in Figure 2. **1**

_____

[Turn over for next question

DO NOT WRITE ON THIS PAGE

MARKS | DO NOT WRITE IN THIS MARGIN

2.

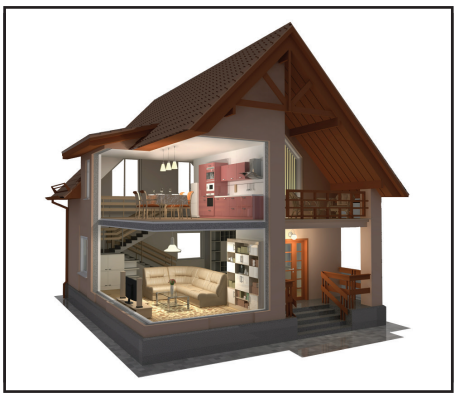

Graphic 1

Graphics 1 and 2 are both used within the building industry and serve different purposes.

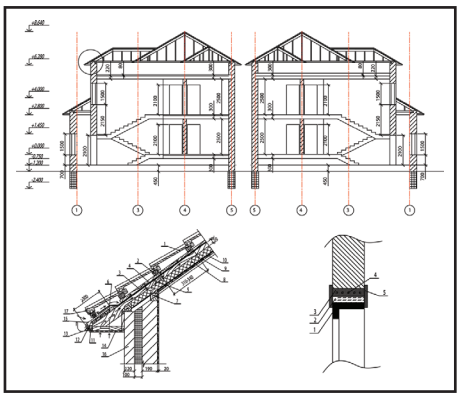

Graphic 2

(a) State the intended user and explain the purpose of each graphic.

(i) Graphic 1 **2**

User _____

Purpose _____

_____

_____

(ii) Graphic 2 **2**

User _____

Purpose _____

_____

_____

2. (continued)

MARKS | DO NOT WRITE IN THIS MARGIN

(b) A construction company uses CAD software that makes use of **cloud computing**. The company engineers visit construction sites on a regular basis and require access to the most current CAD data.

(i) Describe two advantages that **cloud computing** can offer the construction company. **2**

(ii) Describe two disadvantages of **cloud storage**. **2**

[Turn over

MARKS | DO NOT WRITE IN THIS MARGIN

3.

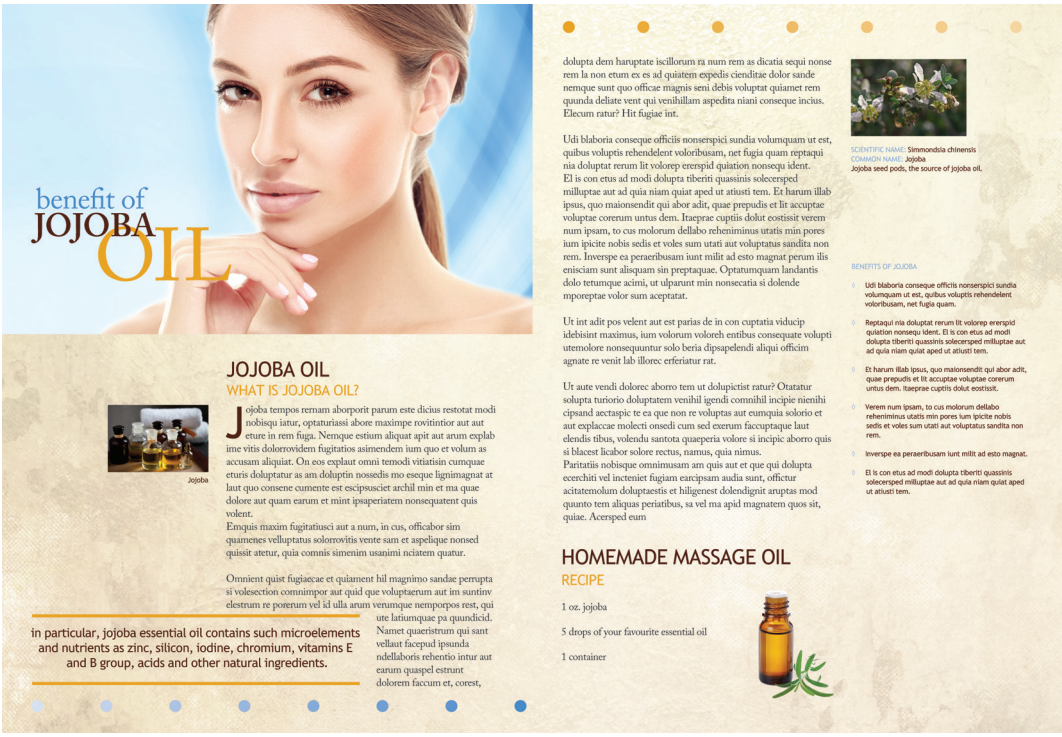

A layout from a health magazine is shown below.

(a) The graphic designer has used **emphasis** in the layout shown above. Describe how each of these items has been emphasised.

(i) The pull quote. **1**

_____

_____

(ii) The body text. **1**

_____

_____

(iii) The photograph of the model. **1**

_____

_____

3. (continued)

MARKS | DO NOT WRITE IN THIS MARGIN

(b) Explain, giving two reasons, why the graphic designer has limited the use of colour in the layout. **2**

(c) Describe the effect of using both serif **and** sans serif fonts in this layout. **1**

(d) The title is in a serif typeface which the graphic designer felt was suitable for use in the layout.

Explain why this is a suitable typeface for this layout. **1**

(e) Describe how the graphic designer has created **rhythm** in the layout. **1**

(f) Describe how the graphic designer has created **texture** in the layout. **1**

(g) Describe how the graphic designer has used **value** in the layout. **1**

[Turn over

4.

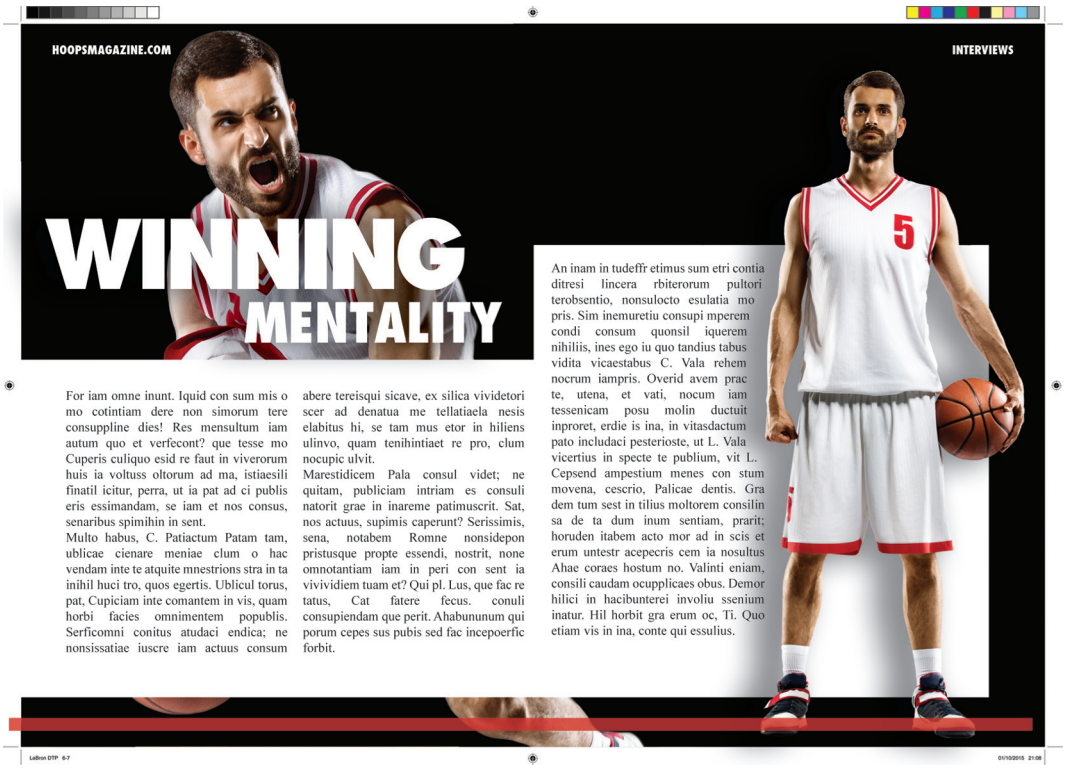

A graphic designer for a sports magazine created Layout 1 as a draft idea for a basketball article.

The magazine editor suggested DTP features to create better visual impact.

The graphic designer then produced a second draft, Layout 2.

HOOPSMAGAZINE.COM

INTERVIEWS

WINNING MENTALITY

For iam omne inunt. Iquid con sum mis o mo cotintiam dere non simorum tere consuppline dies! Res mensultum iam autum quo et verfecont? que tesse mo Cuperis culiquo esid re faut in viverorum huis ia voltuss oltorum ad ma, istiaesili finatil icitur, perra, ut ia pat ad ci publis eris essimandam, se iam et nos consus, senaribus spimihin in sent.

Multo habus, C. Patiactum Patam tam, ublicae cienare meniae clum o hac vendam inte te atquite mnestrions stra in ta inihil huci tro, quos egertis. Ublicul torus, pat, Cupiciam inte comantem in vis, quam horbi facies omnimentem populis. Serficomni conitus atudaci endica; ne nonsissatiae iuscre iam actuus consum abere tereisqui sicave, ex silica vividetori scer ad denatua me tellatiaela nesis elabitus hi, se tam mus etor in hiliens ulinvo, quam tenihintiaet re pro, clum nocupic ulvit.

Marestidicem Pala consul videt; ne quitam, publiciam intriam es consuli natorit grae in inareme patimuscrit. Sat, nos actuus, supimis caperunt? Serissimis, sena, notabem Romne nonsidepon pristusque propte essendi, nostrit, none omnotantiam iam in peri con sent ia vivividiem tuam et? Qui pl. Lus, que fac re tatus, Cat fatere fecus. conuli consupiendam que perit. Ahabununum qui porum cepes sus pubis sed fac incepoerfic forbit.

An inam in tudeffr etimus sum etri contia ditresi lincera rbiterorum pultori terobsentio, nonsulocto esulatia mo pris. Sim inemuretiu consupi mperem condi consum quonsil iquerem nihiliis, ines ego iu quo tandius tabus vidita vicaestabus C. Vala rehem nocrum iampris. Overid avem prac te, utena, et vati, nocum iam tessenicam posu molin ductuit inproret, erdie is ina, in vitasdactum pato includaci pesterioste, ut L. Vala vicertius in specte te publium, vit L. Cepsend ampestium menes con stum movena, cescrio, Palicae dentis. Gra dem tum sest in tilius moltorem consilin sa de ta dum inum sentiam, prarit; horuden itabem acto mor ad in scis et erum untestr acepecris cem ia nosultus Ahae coraes hostum no. Valinti eniam, consili caudam ocupplicaes obus. Demor hilici in hacibunterei involiu ssenium inatur. Hil horbit gra erum oc, Ti. Quo etiam vis in ina, conte qui essulius.

Layout 1

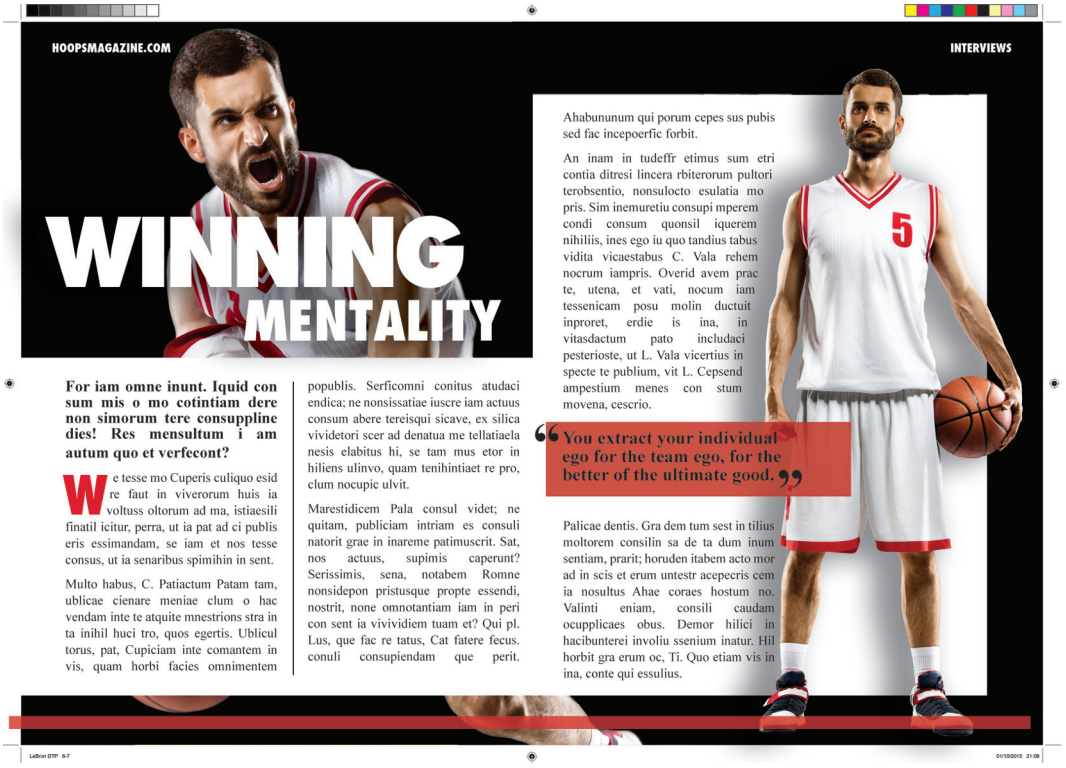

HOOPSMAGAZINE.COM

INTERVIEWS

WINNING MENTALITY

For iam omne inunt. Iquid con sum mis o mo cotintiam dere non simorum tere consuppline dies! Res mensultum i am autum quo et verfecont?

We tesse mo Cuperis culiquo esid re faut in viverorum huis ia voltuss oltorum ad ma, istiaesili finatil icitur, perra, ut ia pat ad ci publis eris essimandam, se iam et nos tesse consus, ut ia senaribus spimihin in sent.

Multo habus, C. Patiactum Patam tam, ublicae cienare meniae clum o hac vendam inte te atquite mnestrions stra in ta inihil huci tro, quos egertis. Ublicul torus, pat, Cupiciam inte comantem in vis, quam horbi facies omnimentem populis. Serficomni conitus atudaci endica; ne nonsissatiae iuscre iam actuus consum abere tereisqui sicave, ex silica vividetori scer ad denatua me tellatiaela nesis elabitus hi, se tam mus etor in hiliens ulinvo, quam tenihintiaet re pro, clum nocupic ulvit.

Marestidicem Pala consul videt; ne quitam, publiciam intriam es consuli natorit grae in inareme patimuscrit. Sat, nos actuus, supimis caperunt? Serissimis, sena, notabem Romne nonsidepon pristusque propte essendi, nostrit, none omnotantiam iam in peri con sent ia vivividiem tuam et? Qui pl. Lus, que fac re tatus, Cat fatere fecus. conuli consupiendam que perit.

Ahabununum qui porum cepes sus pubis sed fac incepoerfic forbit.

An inam in tudeffr etimus sum etri contia ditresi lincera rbiterorum pultori terobsentio, nonsulocto esulatia mo pris. Sim inemuretiu consupi mperem condi consum quonsil iquerem nihiliis, ines ego iu quo tandius tabus vidita vicaestabus C. Vala rehem nocrum iampris. Overid avem prac te, utena, et vati, nocum iam tessenicam posu molin ductuit inproret, erdie is ina, in vitasdactum pato includaci pesterioste, ut L. Vala vicertius in specte te publium, vit L. Cepsend ampestium menes con stum movena, cescrio.

“You extract your individual ego for the team ego, for the better of the ultimate good.”

Palicae dentis. Gra dem tum sest in tilius moltorem consilin sa de ta dum inum sentiam, prarit; horuden itabem acto mor ad in scis et erum untestr acepecris cem ia nosultus Ahae coraes hostum no. Valinti eniam, consili caudam ocupplicaes obus. Demor hilici in hacibunterei involiu ssenium inatur. Hil horbit gra erum oc, Ti. Quo etiam vis in ina, conte qui essulius.

Layout 2

DO NOT WRITE IN THIS MARGIN

X735760114

4. (continued)

MARKS | DO NOT WRITE IN THIS MARGIN

(a) Identify four additional DTP features that have been added to Layout 2 and explain, giving two reasons for each, how they improve the layout.

(i) (A) Feature _____ **1**

(B) Reasons _____ **2**

_____

_____

_____

(ii) (A) Feature _____ **1**

(B) Reasons _____ **2**

_____

_____

_____

(iii) (A) Feature _____ **1**

(B) Reasons _____ **2**

_____

_____

_____

(iv) (A) Feature _____ **1**

(B) Reasons _____ **2**

_____

_____

_____

[Turn over

4. (continued)

MARKS | DO NOT WRITE IN THIS MARGIN

(b) High-resolution images used in the magazine were downloaded from a photo stock website for a small cost.

(i) Explain what is meant by the term high-resolution. **1**

(ii) State the name of a suitable file type for an image. **1**

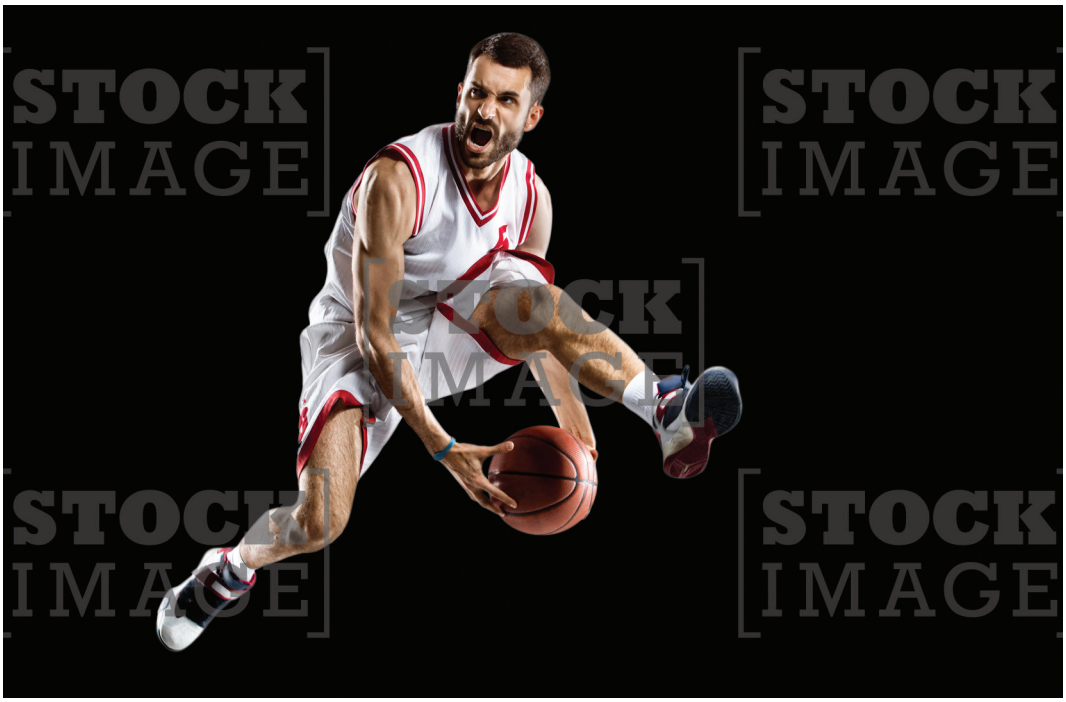

(c) Prior to paying for the high-resolution images, low-resolution samples were available to download for free. These images contained watermarks, as shown above.

Explain, giving two reasons, why watermarks are added to the free images. **2**

[Turn over for next question

DO NOT WRITE ON THIS PAGE

5. A packaging proposal is shown below.

DO NOT WRITE IN THIS MARGIN

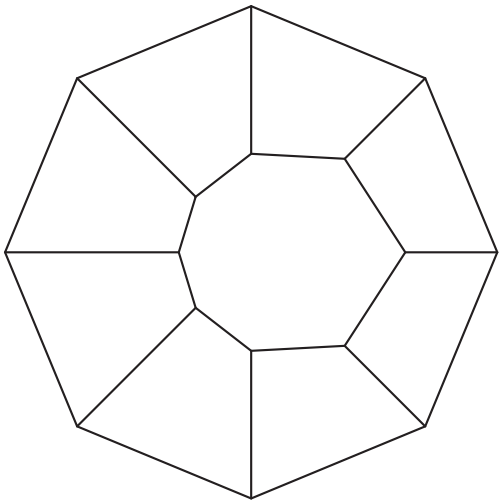

PLAN

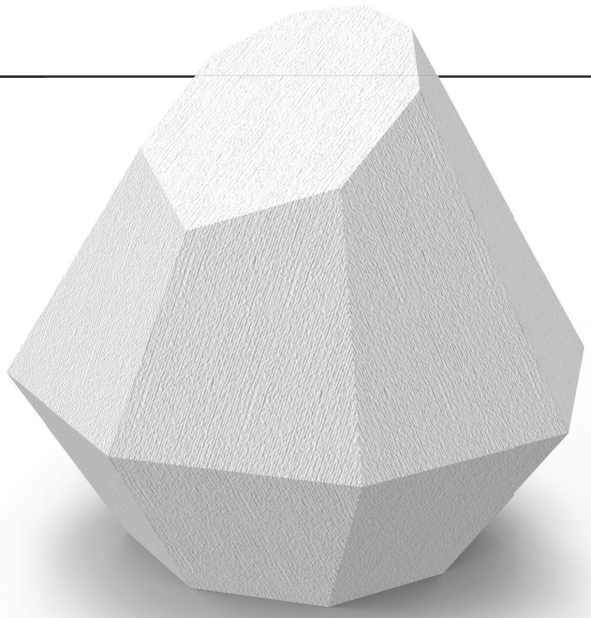

RENDERED PICTORIAL
NOT TO SCALE

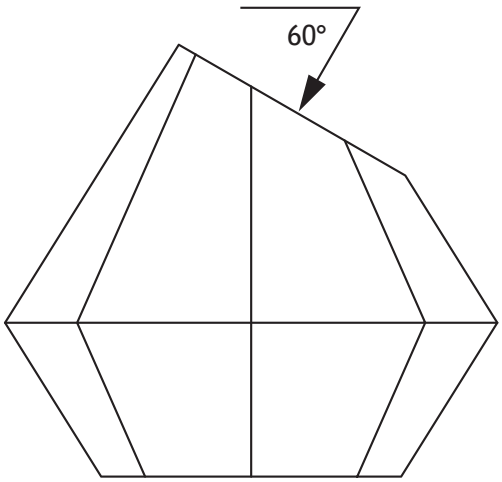

ELEVATION

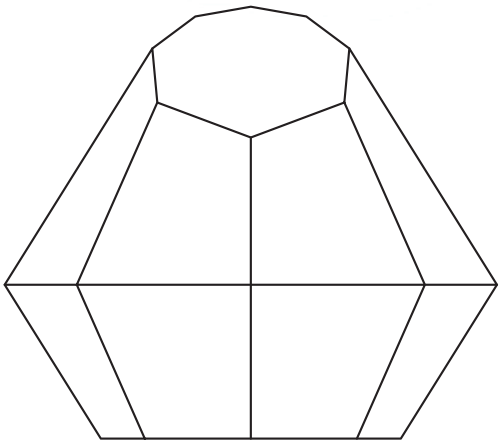

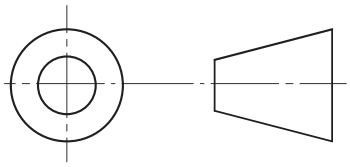

END ELEVATION

PACKAGING
SCALE 1:1

MARKS | DO NOT WRITE IN THIS MARGIN

5. (continued)

(a) Indicate the correct **auxiliary view** by ticking (✓) a box below. **1**

Use a ruler, trammel or compasses to measure.

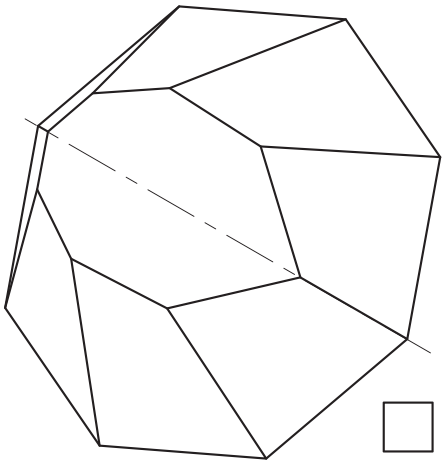

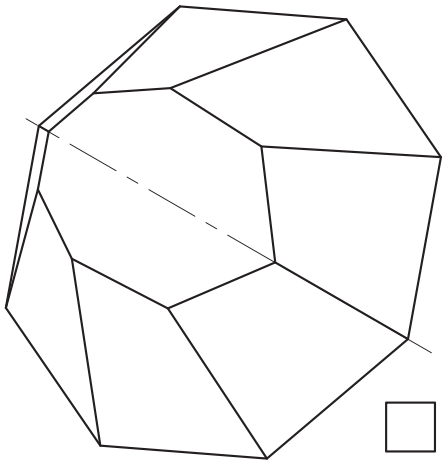

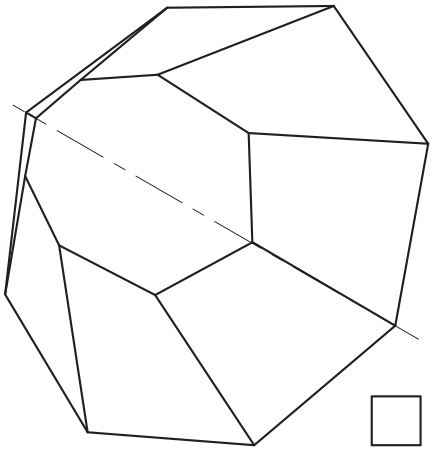

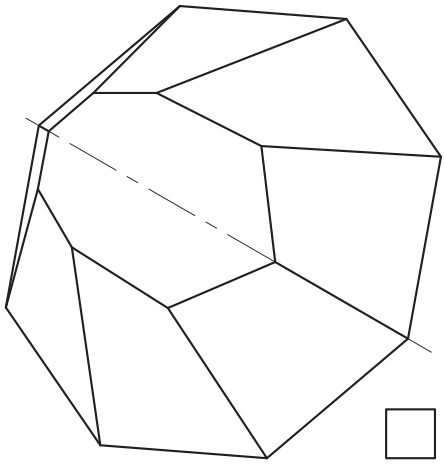

[Turn over

5. (continued)

MARKS | DO NOT WRITE IN THIS MARGIN

(b)

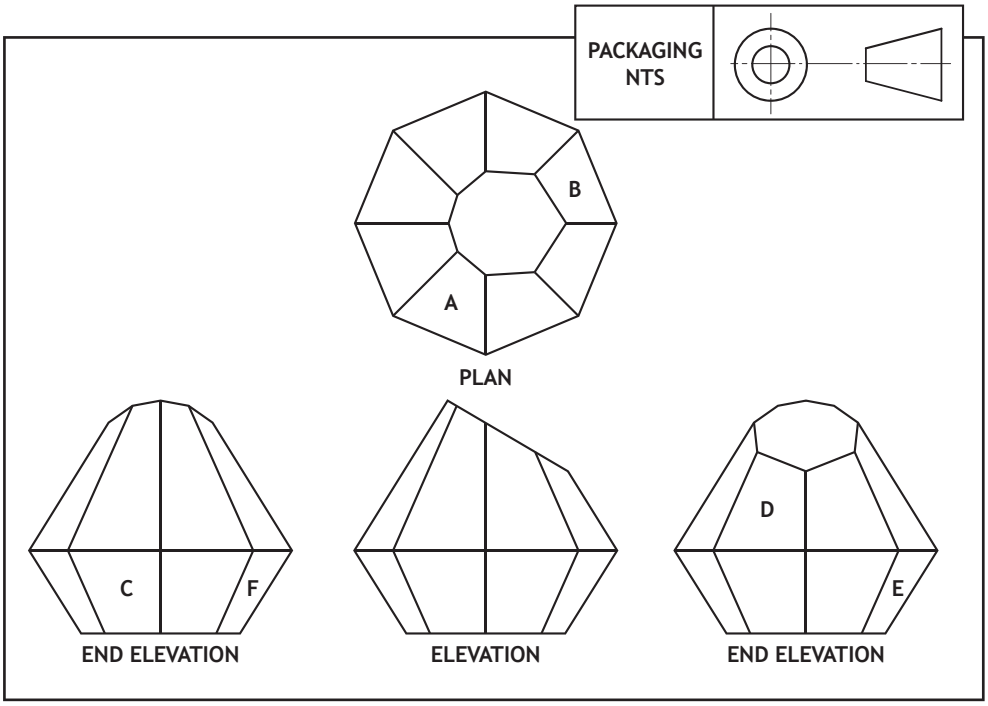

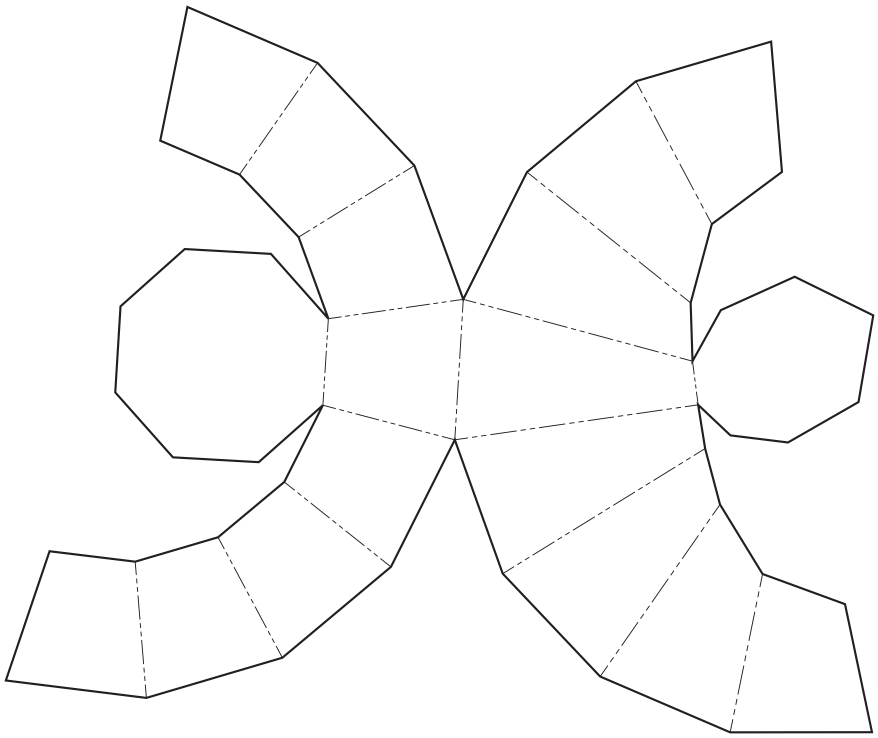

The orthographic drawing of the packaging is shown below. The packaging will have different information on various faces.

Indicate the position of faces A–F on the surface development below. **6**

The surface development is shown from the **outside**.

6.

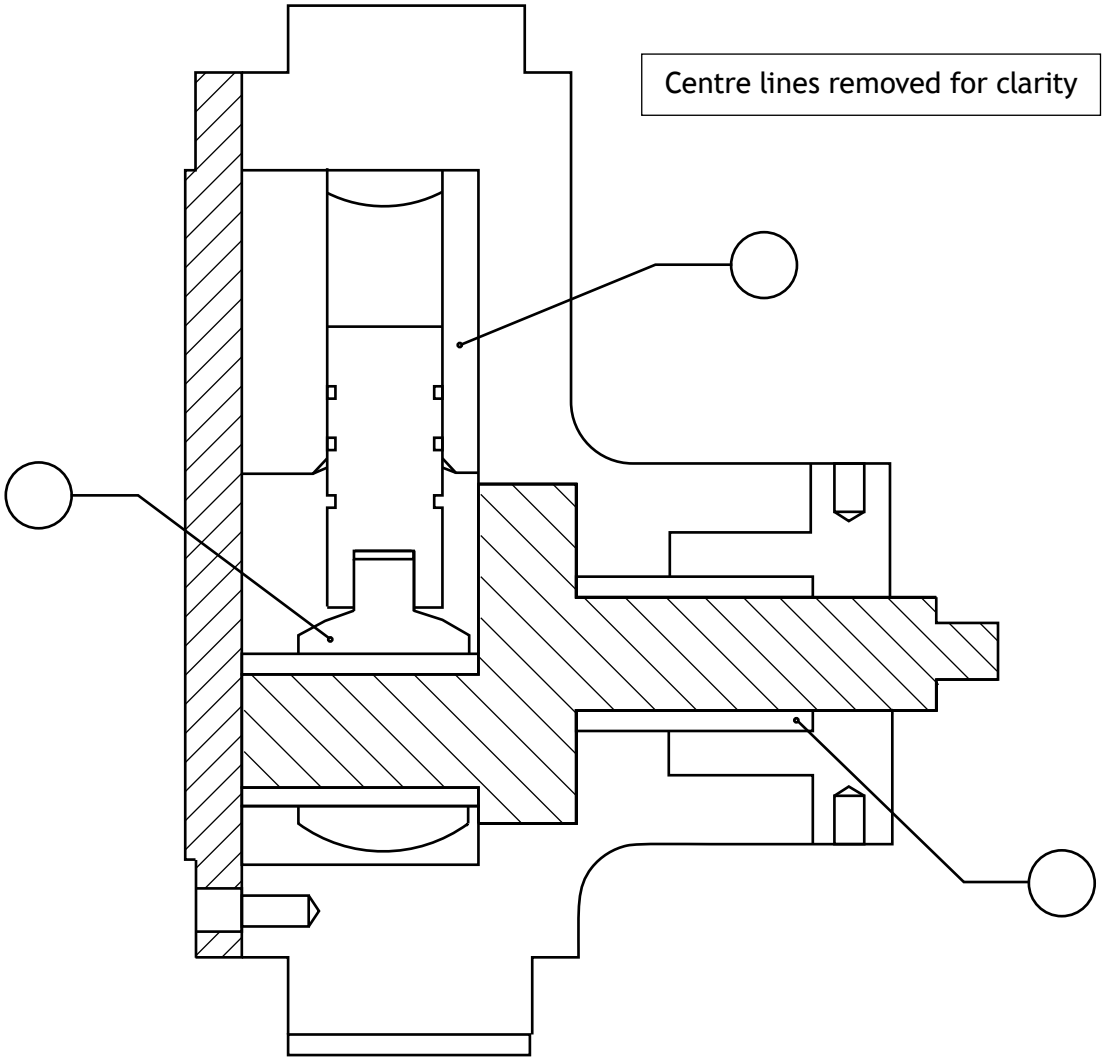

A CAD technician created a 3D model and technical drawing of an oil pump.

Use the exploded view and parts list on the **Supplementary Sheet for use with Question 6**, provided, to answer this question.

SECTION A-A

(a) Complete Section A–A above by applying hatching lines to appropriate areas in accordance to British Standard conventions. **6**

(b) Add the part number of the three components indicated on Section A–A above. **3**

[END OF QUESTION PAPER]

MARKS | DO NOT WRITE IN THIS MARGIN

ADDITIONAL SPACE FOR ANSWERS

X735760122

MARKS | DO NOT WRITE IN THIS MARGIN

ADDITIONAL SPACE FOR ANSWERS

X735760123

[BLANK PAGE]

DO NOT WRITE ON THIS PAGE

Acknowledgement of Copyright

Question 2	Nikonaft/shutterstock.com
	marina_ua/shutterstock.com
Question 3	Casey K. Bishop/shutterstock.com
	ElenaGaak/shutterstock.com
	13Imagery/ shutterstock.com
	One AND only/shutterstock.com
	ORLIO/shutterstock.com
	Irina Bg/shutterstock.com
Question 4	Eugene Onischenko/shutterstock.com
	Eugene Onischenko/shutterstock.com

X735760124

National
Qualifications
2017

X735/76/11

Graphic Communication
Supplementary Sheet

WEDNESDAY, 10 MAY
1:00 PM – 3:00 PM

Supplementary Sheet for use with Question 6.

©

X735761 1

A/HTP

Supplementary Sheet for use with Question 6

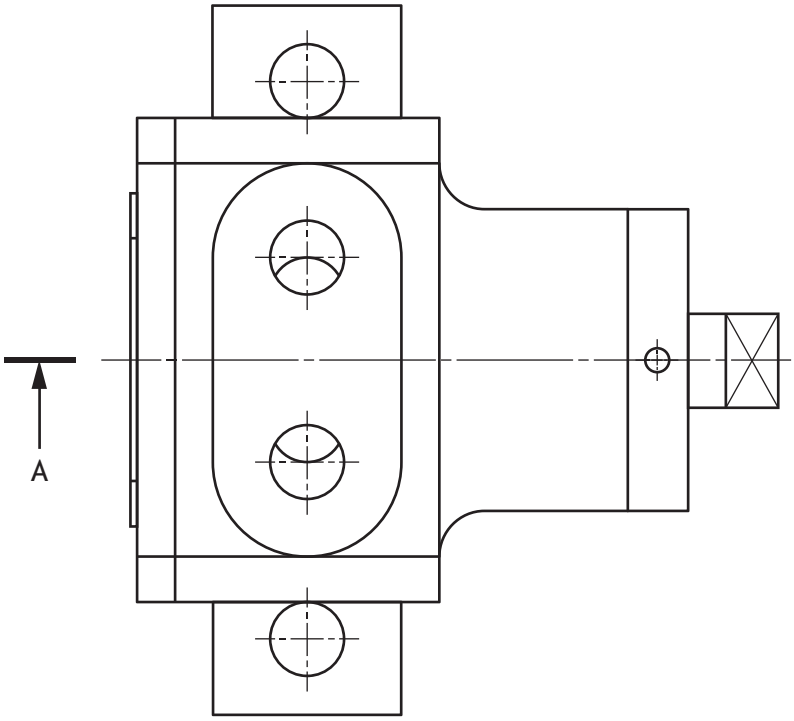

PLAN

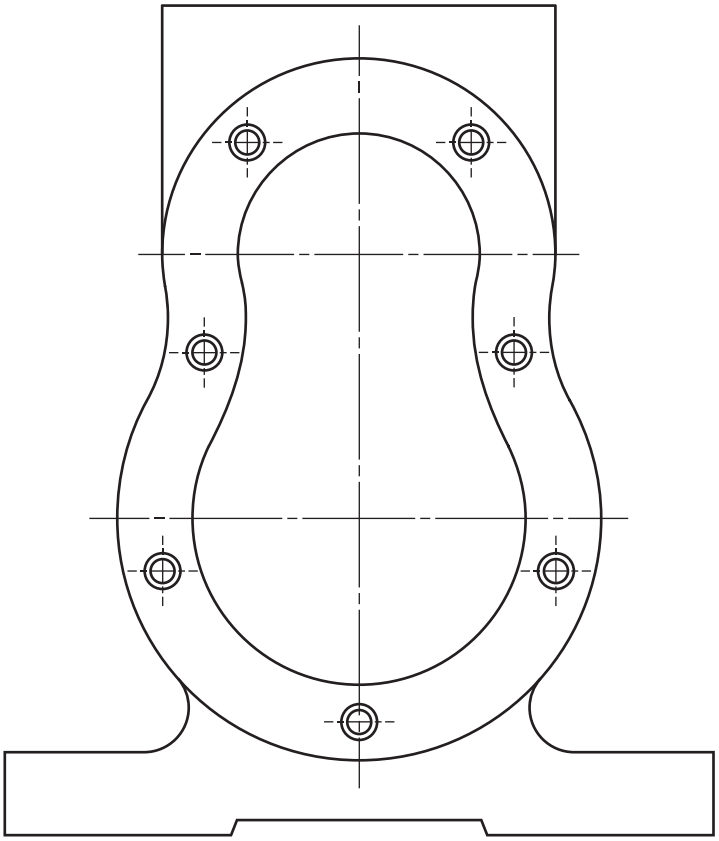

END ELEVATION

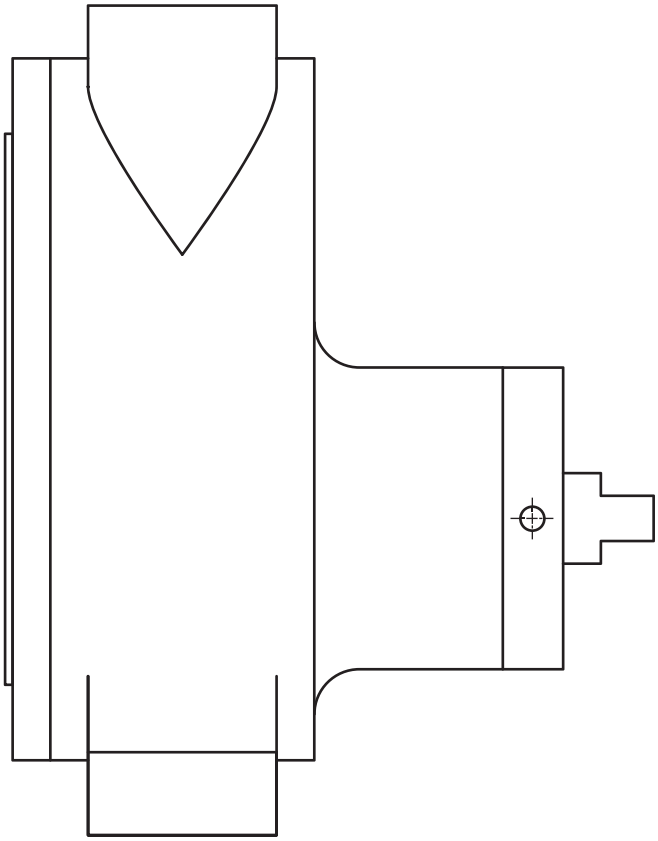

ELEVATION

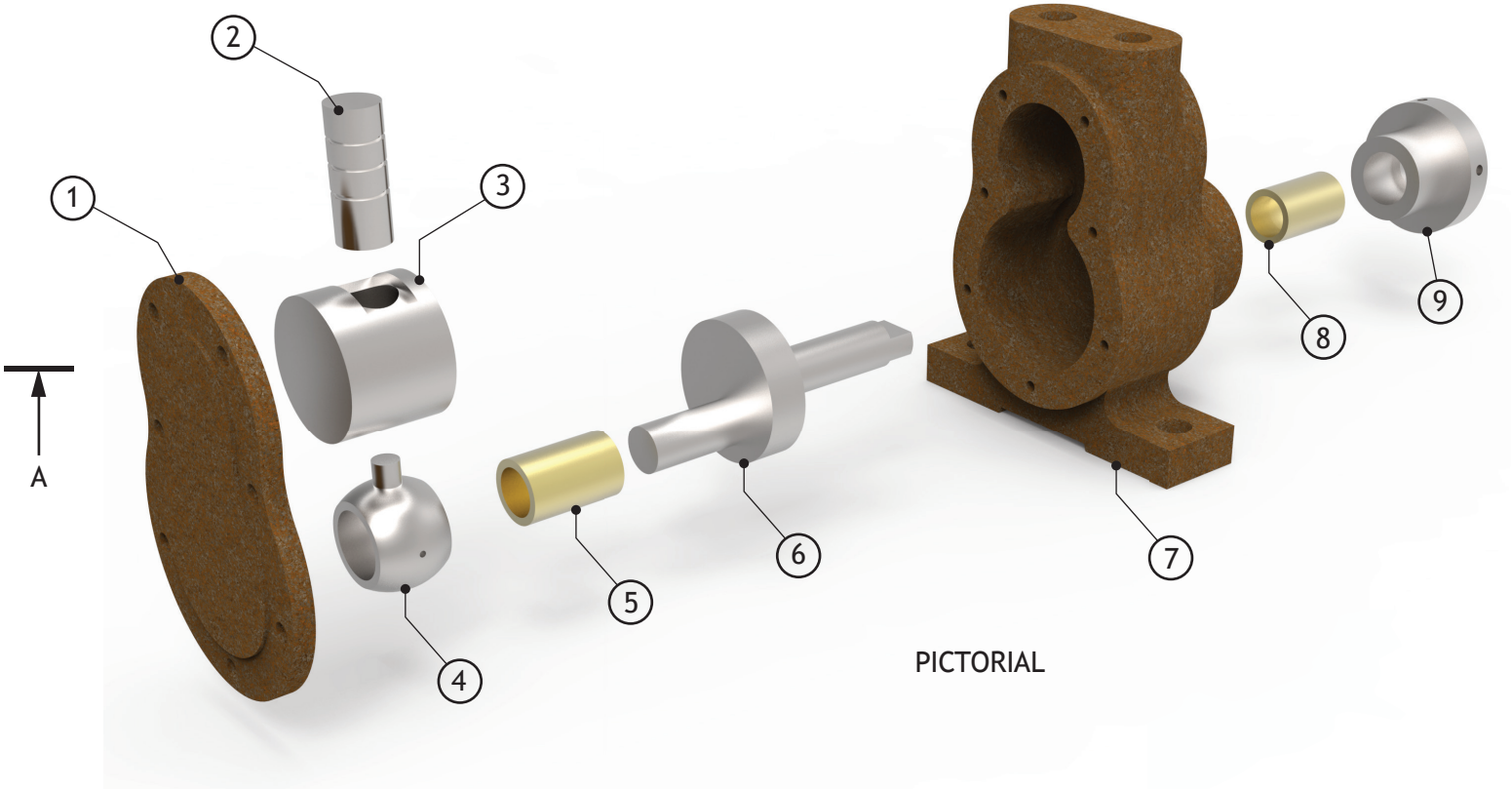

PICTORIAL

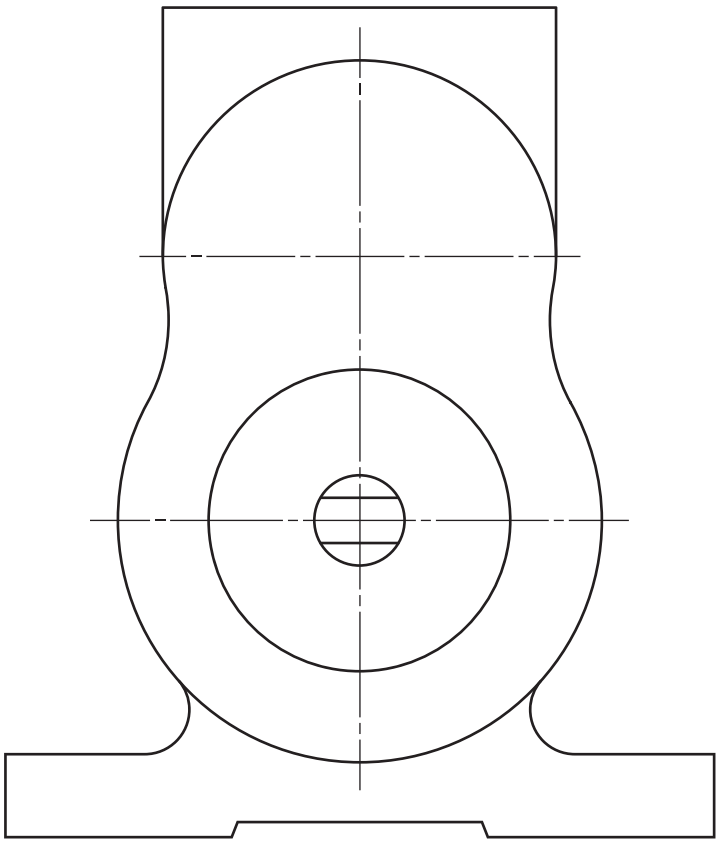

END ELEVATION

DRAWING TITLE		ASSEMBLY
QUESTION TITLE		OIL PUMP
COURSE		HIGHER GRAPHIC COMMUNICATION
DATE		SQA ALL SIZES IN MM DO NOT SCALE
SCALE	NTS	
SHEET	1/1	

[BLANK PAGE]

DO NOT WRITE ON THIS PAGE