National
Qualifications
2023

X840/76/12

Human Biology
Paper 1 — Multiple choice

THURSDAY, 27 APRIL

9:00 AM – 9:40 AM

Total marks — 25

Attempt ALL questions.

You may use a calculator.

Instructions for the completion of Paper 1 are given on *page 02* of your answer booklet X840/76/02.

Record your answers on the answer grid on *page 03* of your answer booklet.

Space for rough work is provided at the end of this booklet.

Before leaving the examination room you must give your answer booklet to the Invigilator; if you do not, you may lose all the marks for this paper.

SQA ©

X8407612

Total marks — 25 marks

Attempt ALL questions

1. Which row in the table matches the type of cell division that occurs in germline cells with a description of the gametes produced?

	Type of division	Gametes produced
A	mitosis	diploid
B	mitosis	haploid
C	meiosis	diploid
D	meiosis	haploid

2. Which of the following statements about DNA replication is correct?

Fragments are formed on the

A leading strand and are joined by DNA polymerase

B lagging strand and are joined by ligase

C lagging strand and are joined by DNA polymerase

D leading strand and are joined by ligase.

3. PCR was used to amplify a region of DNA. After 5 cycles 32 copies were present.

Calculate the number of **additional copies** present after 4 further cycles.

A 224

B 256

C 480

D 512

4. The list shows the nucleic acid molecules involved in gene expression within a cell.

1. rRNA
2. mRNA
3. DNA
4. tRNA

Which of these molecules are required for translation?

A 1 only

B 2 and 4 only

C 1, 2 and 4 only

D 1, 2, 3 and 4

5. A student set up a test tube containing 5 cm^3 of milk and 1 cm^3 of the enzyme trypsin.

The milk became clear and the student concluded that the white milk protein had been broken down by trypsin.

To show that trypsin caused the milk to become clear, a control tube should contain

A 5 cm^3 of milk and 1 cm^3 of distilled water

B 5 cm^3 of distilled water and 1 cm^3 of trypsin

C 5 cm^3 of boiled and cooled milk and 1 cm^3 of trypsin

D 5 cm^3 of boiled and cooled milk and 1 cm^3 of distilled water.

6. Part of a metabolic pathway used to produce the amino acid isoleucine is shown.

$$\text{threonine} \xrightarrow{\textit{threonine deaminase}} \text{ketobutyrate} \longrightarrow \text{isoleucine}$$

Isoleucine is a feedback inhibitor of the enzyme threonine deaminase.

The statements refer to substances in the metabolic pathway.

1. Isoleucine binds to threonine deaminase.
2. Threonine deaminase lowers the activation energy required to convert threonine into ketobutyrate.
3. Ketobutyrate is the substrate of isoleucine.

Which of these statements are correct?

A 1 only

B 1 and 2 only

C 2 and 3 only

D 1, 2 and 3

[Turn over

7. The table shows the effect of a competitive inhibitor on an enzyme's activity.

Concentration of inhibitor (mM)	Enzyme activity (%)
0.00	100
0.10	60
0.20	40
0.30	20
0.40	0
0.50	0

Predict the concentration of inhibitor when half of the active sites of the enzyme are occupied by inhibitor.

A 0.15 mM

B 0.25 mM

C 0.40 mM

D 0.50 mM

8. An investigation was carried out into the effect of substrate concentration on the rate of a reaction in the presence of a competitive inhibitor.

Which of the following would ensure the results were valid?

A Repeating the investigation using a non-competitive inhibitor.

B Keeping the inhibitor concentration constant.

C Repeating the investigation with each concentration of substrate.

D Keeping the substrate concentration constant.

9. During aerobic respiration in a cell, one molecule of glucose yielded 38 molecules of ATP.

During respiration without oxygen in the same cell, one molecule of glucose yielded 2 molecules of ATP.

Calculate the percentage decrease in ATP yield per glucose molecule when this cell carries out respiration without oxygen compared to when it respires aerobically.

A 5%

B 6%

C 95%

D 1800%

10.

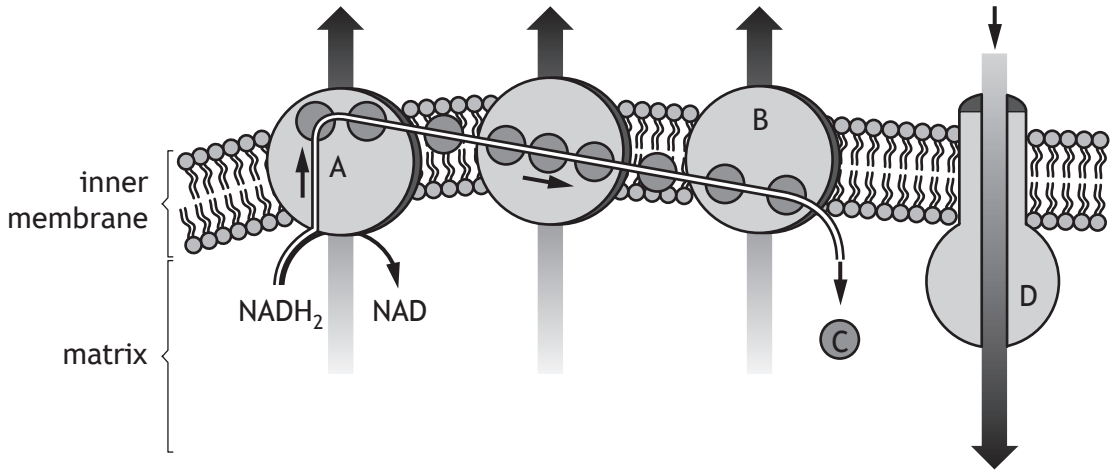

The diagram represents some of the processes that occur in a mitochondrion.

Which letter represents ATP synthase?

11. Which of the following applies to the skeletal muscle fibres that are most useful during a cross-country ski race?

	Number of mitochondria	Blood supply	Generation of ATP
A	low	low	glycolysis only
B	high	large	glycolysis only
C	low	low	aerobic respiration
D	high	large	aerobic respiration

[Turn over

12. Which hormone, found in contraceptive pills, causes thickening of the cervical mucus?

A Oestrogen

B Progesterone

C Luteinising Hormone (LH)

D Follicle Stimulating Hormone (FSH)

13.

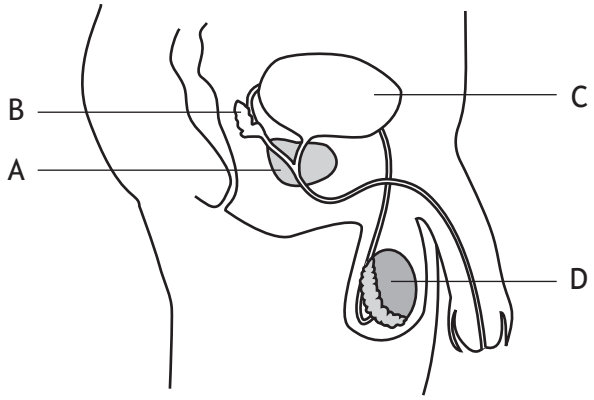

Which letter in the diagram indicates the site of testosterone production?

14.

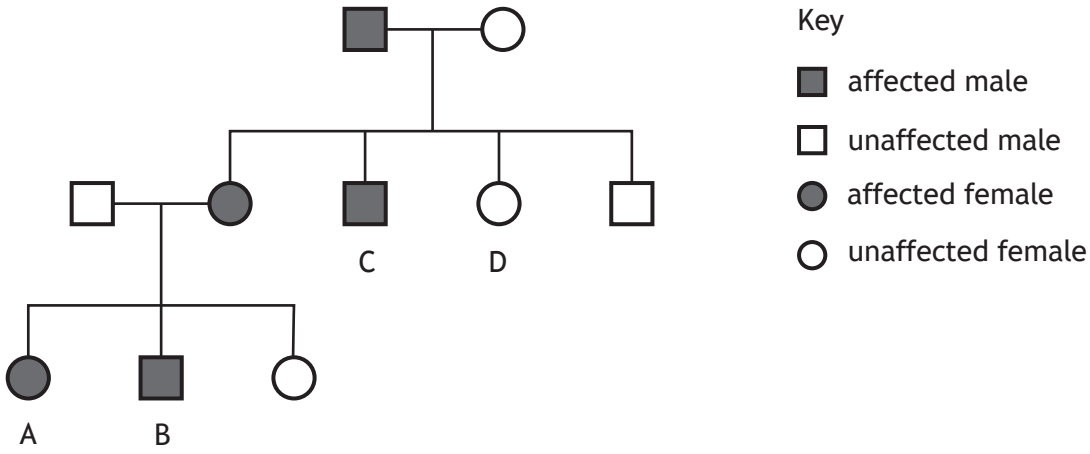

Cystic fibrosis is caused by a recessive allele.

The diagram shows the inheritance of cystic fibrosis in three generations of a family.

Which individual confirms that cystic fibrosis is **not** a sex-linked condition?

15. The following steps are involved in the process of in vitro fertilisation (IVF):

1. Zygotes are incubated.
2. Woman is given drugs to stimulate ovulation.
3. Eggs are mixed with sperm in a culture dish.
4. Eggs are surgically removed.
5. Embryos are implanted.
6. Fertilisation occurs.

Which of the following sequences shows the order in which these events take place?

A 4, 3, 6, 1, 2, 5

B 2, 4, 3, 6, 1, 5

C 4, 3, 1, 6, 5, 2

D 2, 4, 3, 6, 5, 1

16. Measurement of a child's cardiac cycle showed that systole lasted for 0.2 seconds while diastole lasted for 0.4 seconds.

What was the heart rate of this child?

A 60 beats per minute

B 75 beats per minute

C 100 beats per minute

D 150 beats per minute

17. Peripheral vascular disease most commonly occurs in the arteries to the

A leg

B lung

C brain

D heart.

[Turn over

18.

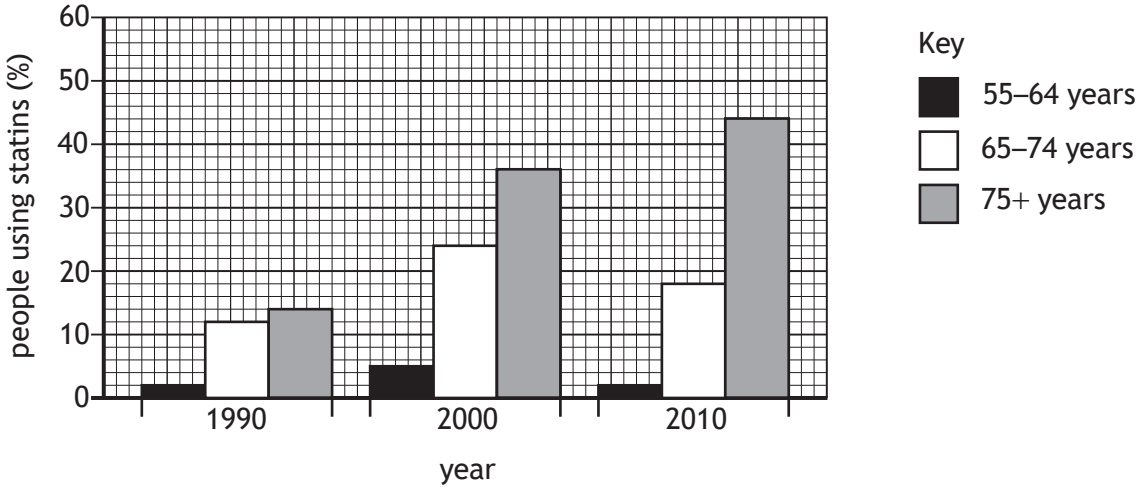

In a study, the percentage of people aged 55 years and older who use statins was recorded in 1990, 2000 and 2010.

The results are shown in the bar graph.

Which of the following statements is correct?

A Between 2000 and 2010, statin use increased in all age groups.

B Between 1990 and 2010, statin use in the 75+ age group tripled.

C Between 1990 and 2000, statin use in the 65–74 age group doubled.

D Between 1990 and 2010, statin use in the 55–64 age group decreased.

19. Which row in the table matches the branch of the autonomic nervous system (ANS) with its effect?

	Branch	**Effect**
A	sympathetic	increases intestinal secretions
B	sympathetic	decreases breathing rate
C	parasympathetic	decreases intestinal secretions
D	parasympathetic	increases peristalsis

20. Which of the following is **not** a method of encoding information into long term memory?

A Chunking

B Rehearsal

C Elaboration

D Organisation

21.

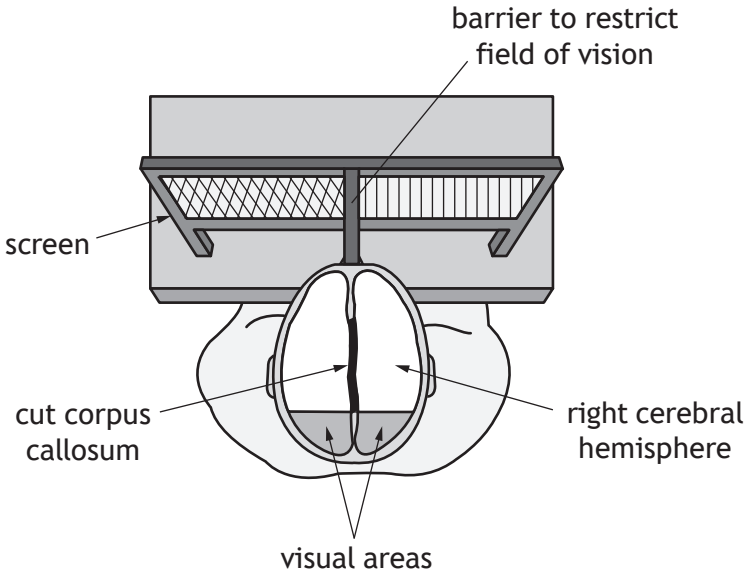

Split-brain patients cannot transfer information between the right and left hemispheres of the cerebral cortex because the corpus callosum has been cut during surgery.

In a study a split-brain patient was asked to press their forehead against a barrier so that their left eye could only see to the left of the barrier and their right eye to the right of the barrier.

The diagram shows the setup of the study.

The patient was asked to look straight ahead and then two patterns were flashed briefly on the screen as shown.

Which of the following diagrams represents where the patterns are interpreted in the visual areas of this patient's cortex?

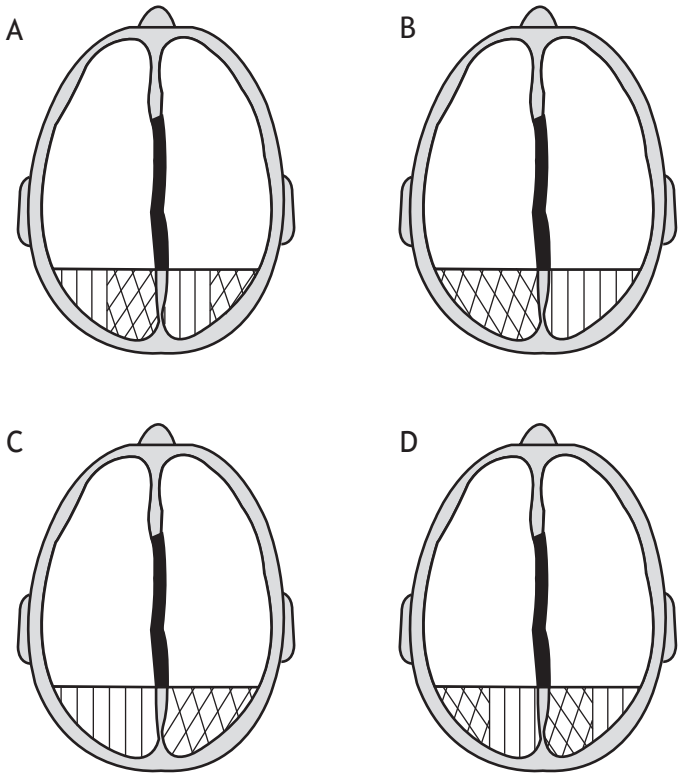

22. An individual displayed a hypersensitive response to a foreign substance.

Which row in the table identifies the cause of this response and the type of lymphocyte involved?

	Cause of response	Type of lymphocyte involved
A	autoimmune disease	B
B	allergy	B
C	autoimmune disease	T
D	allergy	T

23. During an epidemic, the R number refers to the number of cases of a disease that are directly caused by contact with one infected individual.

During an epidemic, an individual becomes infected when the R number is 2. This means that during the first level of transmission, two further people will be infected who will each infect two more people during the second level of transmission.

Predict the **total** number of people infected after four levels of transmission.

A 8

B 15

C 16

D 31

24.

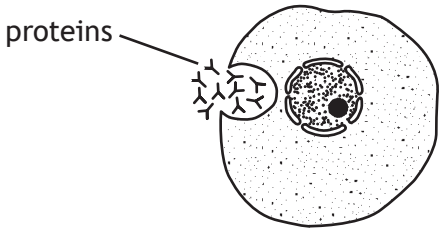

The diagram shows a lymphocyte releasing proteins it has produced.

Which row in the table identifies the type of lymphocyte and the proteins produced?

	Lymphocyte	**Protein**
A	B	antibody
B	T	antigen
C	T	antibody
D	B	antigen

25. The list contains statements about factors considered during the vaccination of a population.

1. The type of disease
2. The population density
3. The effectiveness of the vaccine
4. The percentage of non-immune individuals

Which of the statements refer to factors that can affect the herd immunity threshold?

A 1 only

B 3 only

C 1, 2 and 3 only

D 1, 2, 3 and 4

[END OF QUESTION PAPER]

SPACE FOR ROUGH WORK

SPACE FOR ROUGH WORK

[BLANK PAGE]

DO NOT WRITE ON THIS PAGE

[BLANK PAGE]

DO NOT WRITE ON THIS PAGE

[BLANK PAGE]

DO NOT WRITE ON THIS PAGE

FOR OFFICIAL USE

National Qualifications 2023

Mark

X840/76/01

Human Biology Paper 2

THURSDAY, 27 APRIL

10:10 AM – 12:30 PM

X840760 1

Fill in these boxes and read what is printed below.

Full name of centre

Town

Forename(s)

Surname

Number of seat

Date of birth

Day | Month | Year

Scottish candidate number

Total marks — 95

Attempt ALL questions.

You may use a calculator.

Question 15 contains a choice.

Write your answers clearly in the spaces provided in this booklet. Additional space for answers and rough work is provided at the end of this booklet. If you use this space you must clearly identify the question number you are attempting. Any rough work must be written in this booklet. Score through your rough work when you have written your final copy.

Use **blue** or **black** ink.

Before leaving the examination room you must give this booklet to the Invigilator; if you do not, you may lose all the marks for this paper.

SQA ©

X840760101

MARKS | DO NOT WRITE IN THIS MARGIN

Total marks — 95

Attempt ALL questions

Question 15 contains a choice

1.

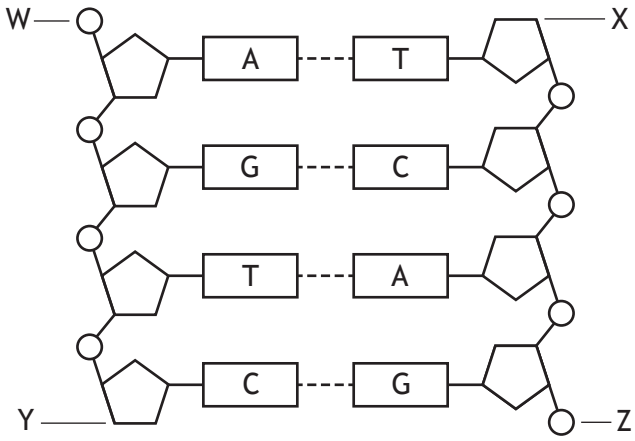

The diagram represents the structure of a section of DNA.

(a) (i) Name the repeating units that make up DNA. **1**

_____

(ii) Name the parts of these units, joined by strong bonds, that make up the backbone of DNA. **1**

_____ and _____

(iii) Identify one letter from the diagram that labels the 3′ end of a DNA strand. **1**

_____

X840760102

MARKS | DO NOT WRITE IN THIS MARGIN

1. (continued)

(b) (i) The first stage in the production of a protein involves the synthesis of mRNA from a section of DNA.

Name this stage. **1**

_____

(ii) Describe how alternative RNA splicing can produce different proteins from one gene. **1**

_____

_____

(iii) Describe the function of tRNA in protein synthesis. **2**

_____

_____

_____

_____

[Turn over

MARKS | DO NOT WRITE IN THIS MARGIN

2.

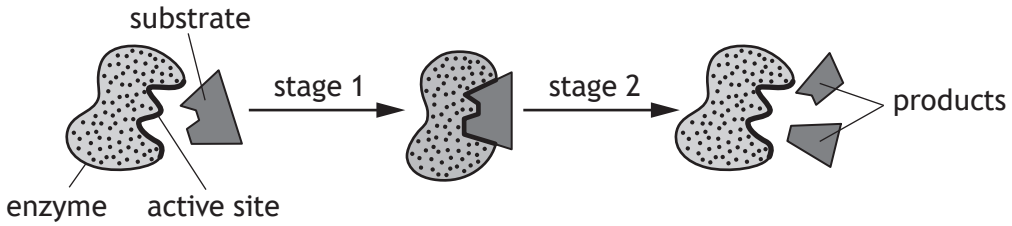

(a) The diagram represents stages of an enzyme-catalysed reaction.

(i) Use the diagram to explain why this reaction can be described as catabolic. **1**

(ii) The diagram shows induced fit occurring between the enzyme and its substrate molecule.

Describe what happens during induced fit. **1**

(iii) Once the reaction is complete the products are released from the active site and the enzyme can be reused.

Explain why the products leave the active site. **1**

* X 8 4 0 7 6 0 1 0 4 *

MARKS | DO NOT WRITE IN THIS MARGIN

2. (continued)

(b)

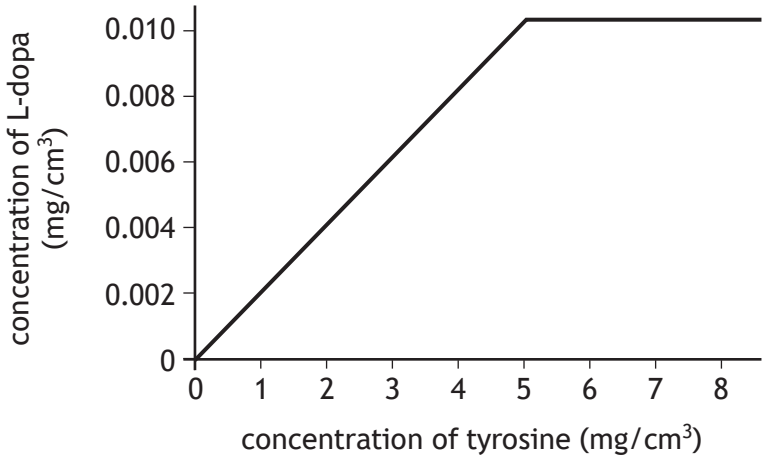

Parkinson's disease is caused by low levels of dopamine in the brain resulting in poor muscle co-ordination. Parkinson's disease can be treated using the drug L-dopa, which is converted to dopamine in the brain.

L-dopa is produced commercially in a reaction vessel using the enzyme tyrosinase as shown.

$$\text{tyrosine} \xrightarrow{\textit{tyrosinase}} \text{L-dopa}$$

The graph shows the results of using different concentrations of the substrate tyrosine on the concentration of L-dopa produced in the reaction vessel.

Using information from the graph, suggest why a tyrosine concentration of 5 mg/cm^3 is used in the commercial production of L-dopa. **1**

(c) Many enzymes are used in commercial processes. When using enzymes in these processes the end-product is regularly removed.

Suggest why end-products are removed during production processes. **1**

[Turn over

MARKS | DO NOT WRITE IN THIS MARGIN

3.

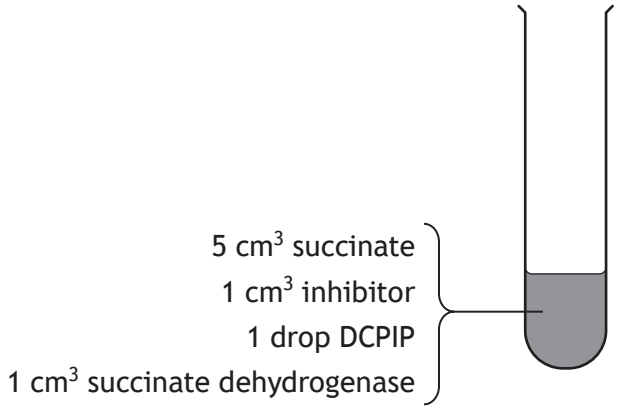

Succinate is converted to fumarate by a dehydrogenase enzyme as shown.

$$\text{succinate} \xrightarrow{\textit{succinate dehydrogenase}} \text{fumarate} + \text{hydrogen}$$

The rate of this reaction can be measured using the indicator DCPIP, which changes colour from blue to colourless when it combines with hydrogen.

An investigation was carried out into the effect of an inhibitor on the rate of this reaction at different concentrations of succinate.

Five test tubes were set up as shown in the diagram, each test tube contained a different concentration of succinate.

The time to decolourise the DCPIP indicator in each tube was measured.

The investigation was repeated without the inhibitor.

The results of the investigation are shown in the table.

	Time to decolourise DCPIP (s)	
Concentration of succinate (M)	**With inhibitor**	**Without inhibitor**
0.2	94	72
0.4	48	30
0.6	24	16
0.8	14	8
1.0	8	8

(a) (i) State one variable, other than those mentioned, that would need to be controlled for a valid conclusion to be drawn. **1**

_____

* X 8 4 0 7 6 0 1 0 6 *

3. (a) (continued) **MARKS** DO NOT WRITE IN THIS MARGIN

(ii) Describe one possible source of error when using DCPIP in this investigation. **1**

(iii) Suggest how the reliability of the results in this investigation could be improved. **1**

(b)

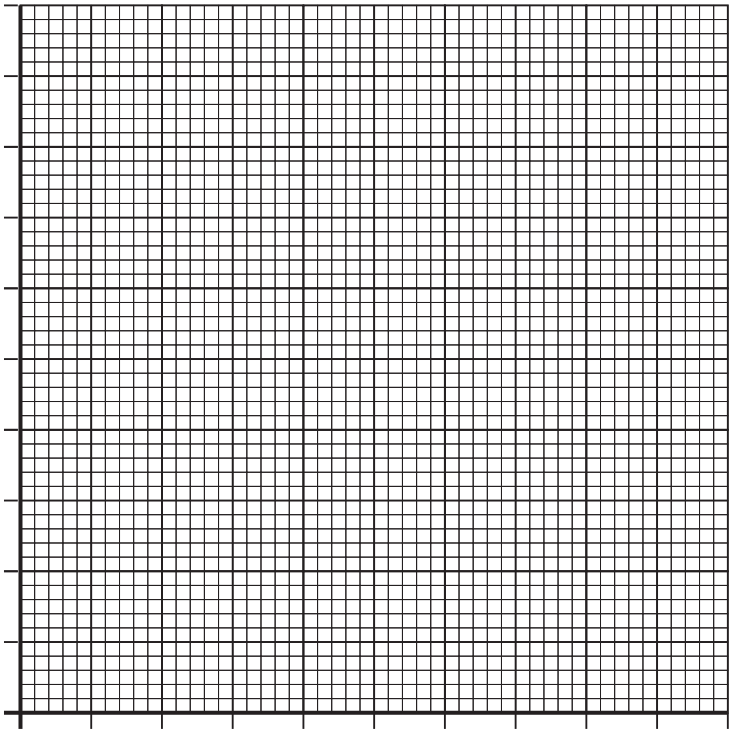

Draw a line graph to show the results of the investigation **with inhibitor**. **2**

(Additional graph paper, if required, can be found on *page 30*.)

(c) Describe how the results show that the inhibitor used is a competitive inhibitor of succinate dehydrogenase. **1**

* X 8 4 0 7 6 0 1 0 7 *

MARKS | DO NOT WRITE IN THIS MARGIN

3. (continued)

(d) Succinate is a metabolite in the citric acid cycle.

(i) State the exact location of the citric acid cycle in a cell. **1**

_____

(ii) Describe the role of dehydrogenase enzymes in the citric acid cycle. **1**

_____

_____

(iii) Name the substance that combines with an acetyl group to form citrate during the citric acid cycle. **1**

_____

X840760108

MARKS | DO NOT WRITE IN THIS MARGIN

4.

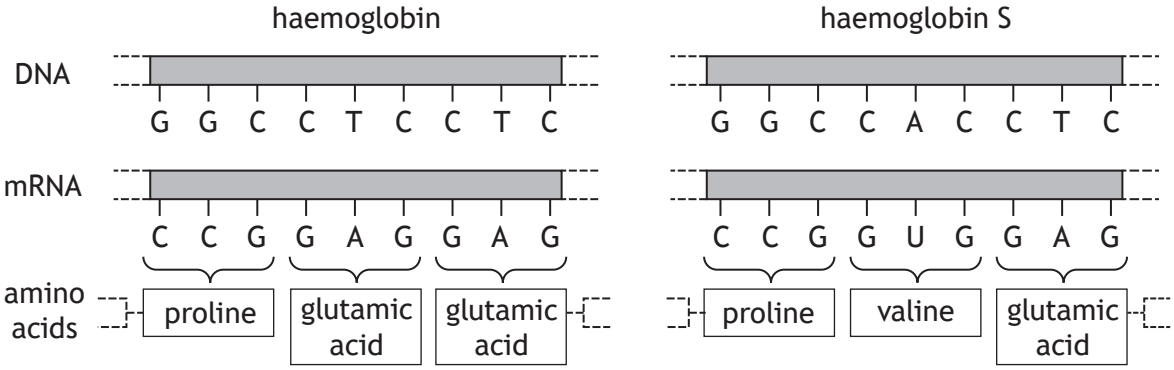

(a) Individuals with sickle cell disease have a form of haemoglobin called haemoglobin S, which is less efficient at carrying oxygen.

The diagram shows how a mutation in the gene coding for haemoglobin causes the production of haemoglobin S.

(i) Sickle cell disease is caused by a substitution mutation.

Describe evidence from the diagram that supports this statement. **1**

_____

_____

(ii) Suggest how changing one amino acid could cause the haemoglobin S protein to function less effectively than haemoglobin. **1**

_____

_____

(b) Compare the effects of frame-shift and missense mutations on the resulting sequence of amino acids in a protein. **2**

_____

_____

_____

_____

[Turn over

MARKS | DO NOT WRITE IN THIS MARGIN

4. (continued)

(c)

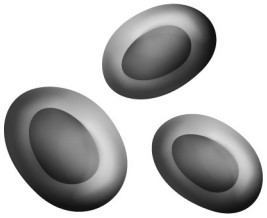

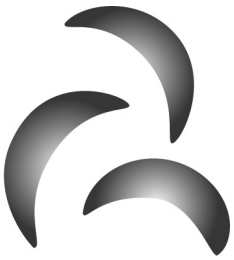

An individual with sickle cell disease has the homozygous genotype SS.

All their haemoglobin is type S. Their red blood cells can develop a distorted sickle shape and are stickier than normal red blood cells.

normal
red blood cells

sickle shaped
red blood cells

An individual with sickle cell trait has the heterozygous genotype HS.

Their red blood cells contain both forms of haemoglobin.

(i) Explain why the inheritance of sickle cell trait is an example of incomplete dominance. **1**

_____

_____

(ii) Suggest why individuals with sickle cell disease have an increased risk of having a stroke. **1**

_____

_____

(iii) When the population of the UK was 67 620 000, one in every 4600 people had sickle cell disease.

Calculate how many people had sickle cell disease. **1**

Space for calculation

_____

X840760110

MARKS | DO NOT WRITE IN THIS MARGIN

5.

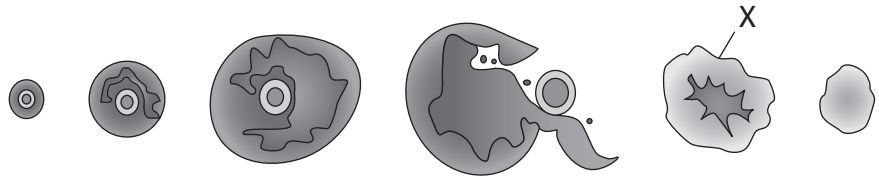

The diagram represents six developmental stages that may be seen within an ovary during a menstrual cycle.

1 2 3 4 5 6

(a) (i) State which of the numbered stages represents ovulation. **1**

_____

(ii) Name structure X. **1**

_____

(b) At the end of the menstrual cycle progesterone concentration decreases.

(i) Describe the process that leads to this decrease. **2**

_____

_____

_____

(ii) Describe one effect of the decrease in progesterone concentration. **1**

_____

_____

(c) One treatment for infertility in women is to administer drugs to stimulate ovulation.

Describe the action of these drugs. **1**

_____

_____

[Turn over

X840760111

6.

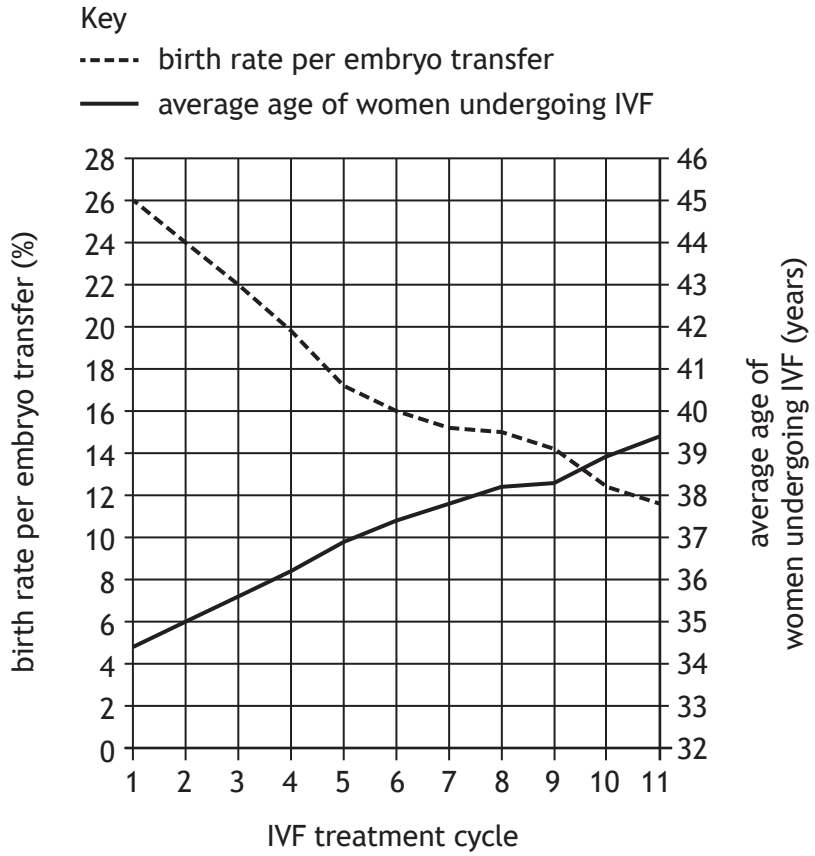

Graph 1

In vitro fertilisation (IVF) is a fertility treatment, which may involve several treatment cycles.

Graph 1 contains information about the success rate of different treatment cycles of IVF in the UK in a year. It also shows the average age of women undergoing each treatment cycle.

(a) (i) Describe the two key trends shown in the graph. **2**

1. _____

_____

2. _____

_____

(ii) State the average age of women undergoing IVF when the birth rate per embryo transfer is 24%. **1**

_____ years

6. (continued)

MARKS | DO NOT WRITE IN THIS MARGIN

(b) The table shows the number of women undergoing IVF and the number of embryos transferred during each treatment cycle.

IVF treatment cycle	Number of women undergoing IVF	Number of embryos transferred
1	23 400	24 000
3	9815	12 143
5	2800	3694
7	800	1119
9	300	341
11	220	300

(i) Calculate the percentage decrease in the number of women undergoing 11 treatment cycles of IVF compared to the number undergoing 1 treatment cycle of IVF. **1**

Space for calculation

_____ %

(ii) **Using data from the table and Graph 1**, calculate the number of babies born after 1 treatment cycle of IVF. **1**

Space for calculation

_____

(iii) Explain why the birth rate per embryo transfer for each IVF treatment cycle is expressed as a percentage in **Graph 1**. **1**

_____

_____

* X 8 4 0 7 6 0 1 1 3 *

6. (continued)

(c)

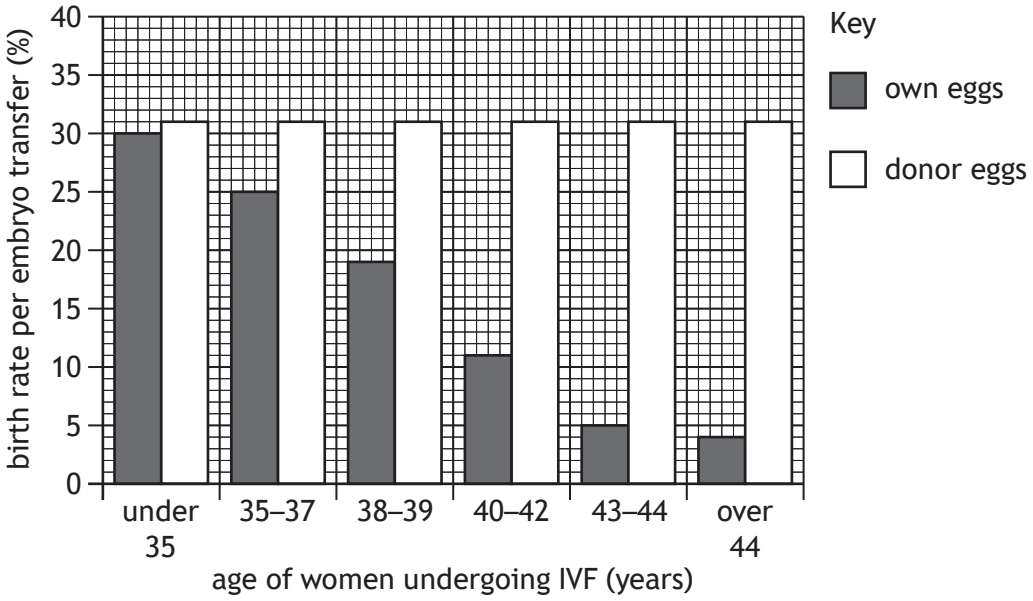

Graph 2

Graph 2 shows the relationship between the age of women undergoing IVF and the birth rate per embryo transfer for women using their own eggs and donor eggs.

(i) State the difference in the birth rate per embryo transfer for women over 44 who use donor eggs instead of their own. **1**

_____ %

(ii) Describe how age affects the birth rate per embryo transfer when women's own eggs are used compared to using donor eggs. **1**

_____

_____

(iii) Suggest why the birth rate per embryo transfer is higher for donor eggs. **1**

_____

_____

MARKS | DO NOT WRITE IN THIS MARGIN

7. The three main types of blood vessels are arteries, capillaries and veins.

(a)

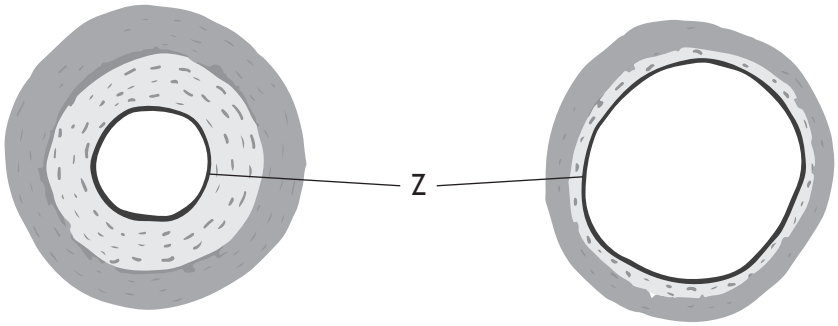

The diagram shows cross sections through two of these blood vessels.

blood vessel X blood vessel Y

(i) Blood vessel X is an artery and Y is a vein.
Describe one feature shown in the diagram that confirms this. **1**

_____

_____

(ii) Name layer Z. **1**

_____

(b) Describe the exchange of materials between blood plasma in capillaries and body cells. **3**

_____

_____

_____

_____

_____

_____

[Turn over

* X 8 4 0 7 6 0 1 1 5 *

MARKS | DO NOT WRITE IN THIS MARGIN

8.

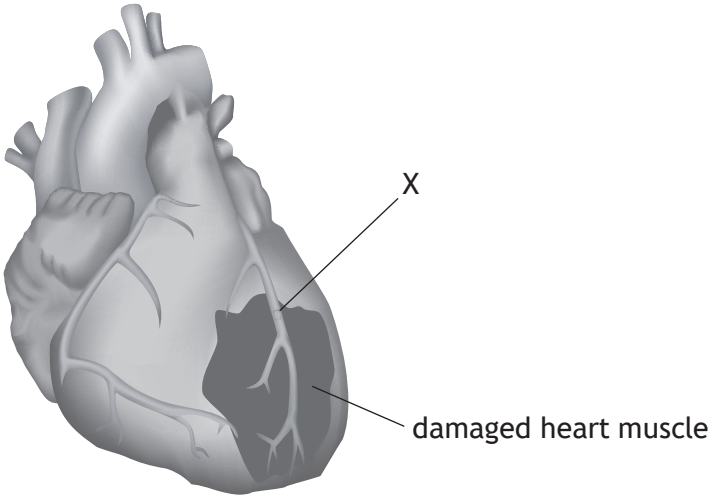

The diagram shows muscle damage in the heart of an individual who has had a heart attack.

(a) (i) Name blood vessel X. **1**

_____

(ii) Explain how the formation of a thrombus in blood vessel X results in heart muscle damage. **1**

_____

_____

(b) Suggest why statins are prescribed to individuals to reduce the risk of a heart attack. **2**

_____

_____

_____

_____

X840760116

MARKS | DO NOT WRITE IN THIS MARGIN

8. (continued)

(c) Obesity is a major risk factor in the development of cardiovascular disease. BMI can be used to measure obesity.

(i) State the minimum BMI value that indicates obesity. **1**

_____

(ii) Calculate the mass of an individual who is 1.8 m tall with a BMI of 35.8. **1**

Space for calculation

_____ kg

[Turn over

MARKS | DO NOT WRITE IN THIS MARGIN

9. Research has shown that some individuals who are obese can prevent the onset of type 2 diabetes by reducing their body mass.

(a) Name the test used to diagnose diabetes. **1**

_____

(b) An individual who weighed 120 kg was advised that they were at risk of developing type 2 diabetes. It was recommended that they reduce their body mass by 5%.

Calculate the individual's target body mass. **1**

Space for calculation

_____ kg

(c) Describe how type 2 diabetes affects liver cells. **2**

_____

_____

_____

_____

(d) Describe how untreated diabetes may damage the retina. **1**

_____

_____

X840760118

MARKS | DO NOT WRITE IN THIS MARGIN

10.

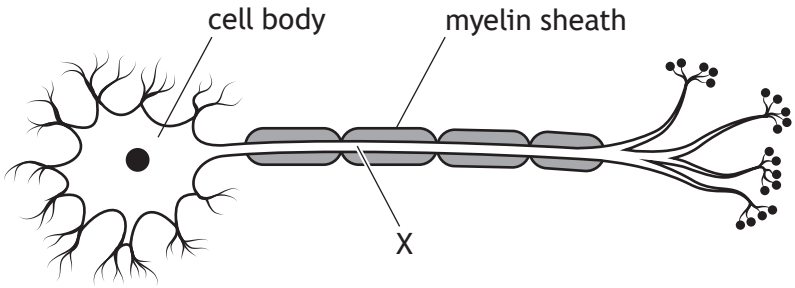

The diagram shows a motor neuron from an adult.

(a) (i) Name structure X. **1**

_____

(ii) State why it is important that structure X is insulated by the myelin sheath. **1**

_____

_____

(iii) Name the type of cell that produces the myelin sheath. **1**

_____

(b) Explain how the structure of motor neurons causes a one year old child to be less coordinated than an adult. **1**

_____

_____

_____

(c) Motor neurons are often part of diverging neural pathways.

State one advantage of neurons being arranged in a diverging pathway. **1**

_____

_____

[Turn over

MARKS | DO NOT WRITE IN THIS MARGIN

11.

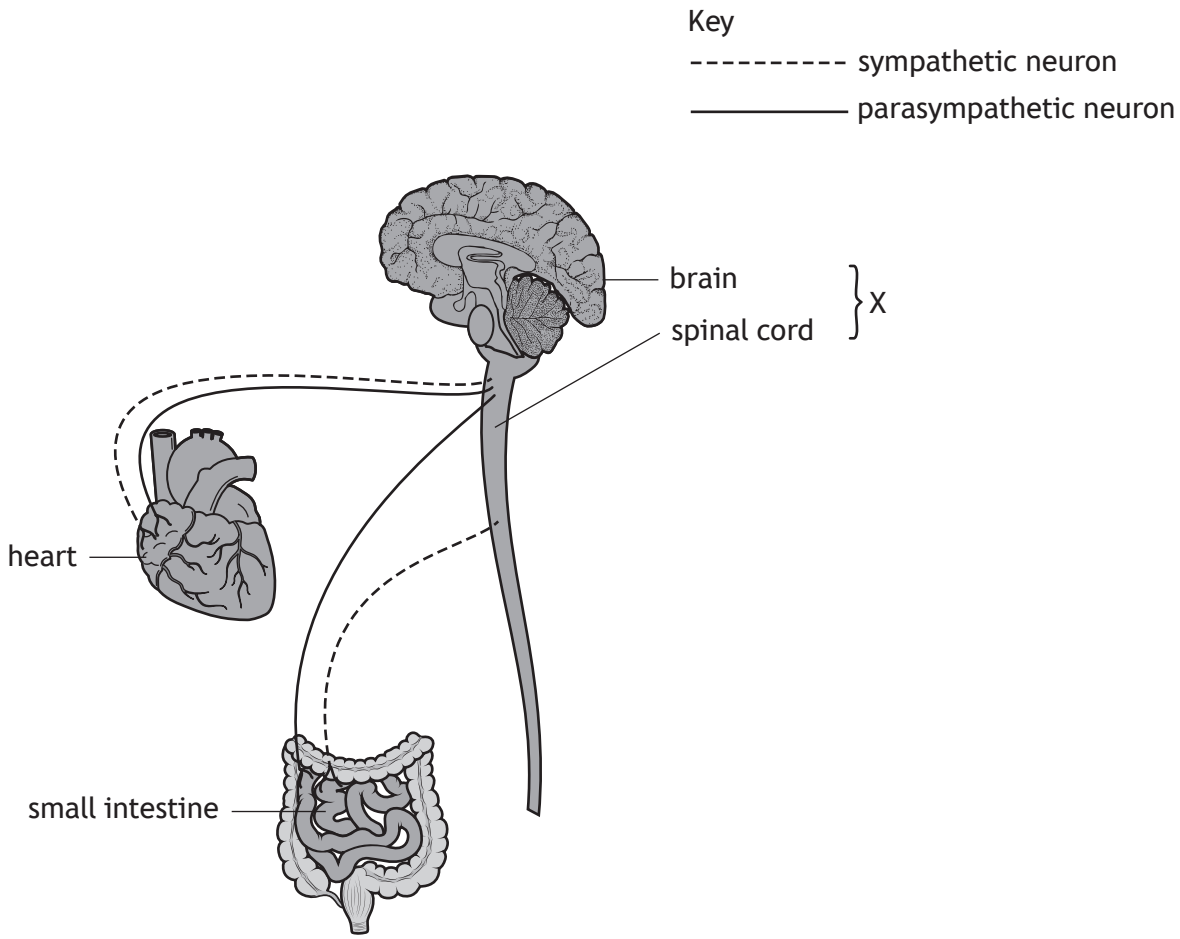

The diagram shows how neurons of the autonomic nervous system connect to some body organs.

(a) Name the system identified by X. **1**

_____

(b) (i) State the term that describes the opposing effect of the sympathetic and parasympathetic nervous systems on body organs. **1**

_____

X840760120

MARKS | DO NOT WRITE IN THIS MARGIN

11. (b) (continued)

(ii) During exercise, stimulation by sympathetic neurons increases heart rate and causes vasoconstriction of arteries in the small intestine.

Explain the importance of increased heart rate and vasoconstriction of arteries in the small intestine during exercise. **2**

Increased heart rate _____

_____

_____

Vasoconstriction of arteries in small intestine _____

_____

_____

[Turn over

X840760121

12. An investigation was carried out into the effect of background rock music on the ability to recall words in a list. **MARKS** DO NOT WRITE IN THIS MARGIN

Students of the same age were arranged into two groups of 20. At the same time of day, each group listened to a list of 10 words being read aloud.

While the words were being read out, one group was played rock music. After the words were read out the music was stopped, and each student was asked to write down the words they had heard.

The other group was a control group.

The results are shown in the tables.

Rock music group	
Position of word in list	**Number of students recalling word**
1	19
2	18
3	15
4	9
5	5
6	3
7	3
8	12
9	17
10	19

Control group	
Position of word in list	**Number of students recalling word**
1	20
2	19
3	17
4	12
5	7
6	6
7	6
8	14
9	19
10	20

(a) State two variables, other than those described above, that would need to be controlled during this investigation. **2**

1. _____

2. _____

(b) Calculate the difference between the two groups in the average number of words recalled per student. **1**

Space for calculation

_____

* X 8 4 0 7 6 0 1 2 2 *

MARKS | DO NOT WRITE IN THIS MARGIN

12. (continued)

(c) Describe the control that was set up for this investigation. **1**

(d) State the conclusion that can be drawn from the results of the investigation. **1**

(e) Explain why there is an increase in the number of students recalling the words towards the end of the list. **1**

[Turn over

MARKS | DO NOT WRITE IN THIS MARGIN

13. After exercise, some individuals experience a pleasant feeling known as 'runner's high' due to the production of endorphins.

(a)

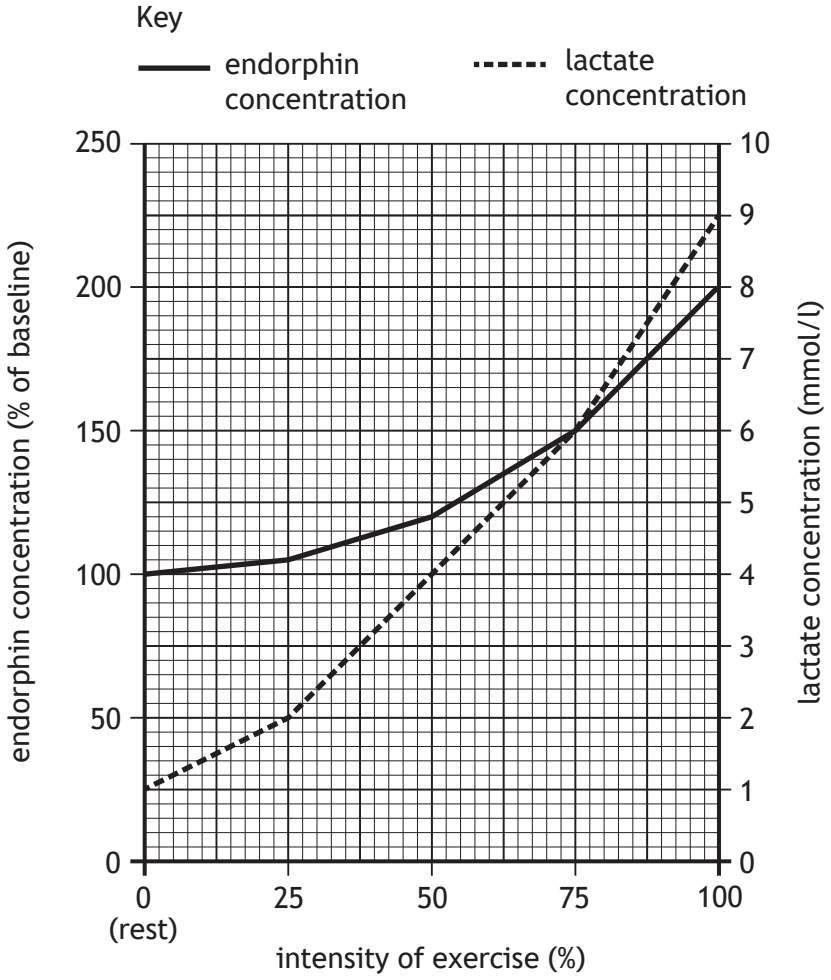

The graph shows the effect of the intensity of exercise on endorphin and lactate concentrations in the blood of an individual.

(i) State the endorphin concentration when the lactate concentration was 2 mmol/l. **1**

_____ % of baseline

(ii) Calculate the percentage increase in lactate concentration as the intensity of exercise increased from 50% to 100%. **1**

Space for calculation

_____ %

* X 8 4 0 7 6 0 1 2 4 *

MARKS | DO NOT WRITE IN THIS MARGIN

13. (a) (continued)

(iii) Explain why lactate concentration increases as the intensity of exercise increases. **2**

_____

_____

_____

_____

(b) State one activity, other than exercise, that may increase endorphin levels. **1**

_____

[Turn over

X840760125

MARKS | DO NOT WRITE IN THIS MARGIN

13. (continued)

(c) The table shows the results of an investigation to compare endorphin concentrations in two individuals of different fitness levels after exercise.

	Endorphin concentration (% of baseline)	
Duration of exercise (minutes)	**Fit individual**	**Unfit individual**
0	100	100
30	110	112
60	140	138
90	160	160

(i) Express, as a simple whole number ratio, the endorphin concentration after 30 minutes of exercise compared to after 90 minutes in an unfit individual. **1**

Space for calculation

_____ : _____

30 minutes 90 minutes

(ii) The investigation shows that endorphin levels increase as the duration of exercise increases.

State one other conclusion that can be drawn from this investigation. **1**

_____

_____

X840760126

MARKS | DO NOT WRITE IN THIS MARGIN

14. Tetanus is a disease caused by a type of bacteria. Tetanus bacteria live in soil and enter the body from the soil through wounds in the skin.

(a) State the term that describes disease-causing organisms such as tetanus bacteria. **1**

_____

(b) When bacteria enter the body, phagocytes often destroy them.

Describe how phagocytes destroy bacteria. **2**

_____

_____

_____

_____

(c) Phagocytes release chemicals called cytokines at the wound site.

Describe one function of cytokines. **1**

_____

_____

(d) Tetanus bacteria produce a toxin. One of the actions of this toxin is to bind to pre-synaptic membranes in synapses between neurons and muscle fibres.

Suggest why binding of this toxin to pre-synaptic membranes would decrease the transmission of impulses to muscle fibres. **1**

_____

_____

(e) Explain why herd immunity would **not** protect unvaccinated individuals against tetanus. **1**

_____

_____

[Turn over

Looking for more resources? Visit https://sqa.my/ – Scotland's #1 Past Paper Archive

MARKS | DO NOT WRITE IN THIS MARGIN

15. Attempt **either** A **or** B.

Write your answer in the space below and on *page 29*.

A Describe the mode of action of recreational drugs and the effects on the body of their repeated use. **8**

OR

B Describe the contents of vaccines and the design of clinical trials used to establish their effectiveness. **8**

You may use labelled diagrams where appropriate.

X840760128

MARKS | DO NOT WRITE IN THIS MARGIN

ADDITIONAL SPACE FOR ANSWER to question 15

[END OF QUESTION PAPER]

X840760129

MARKS | DO NOT WRITE IN THIS MARGIN

ADDITIONAL SPACE FOR ANSWERS AND ROUGH WORK

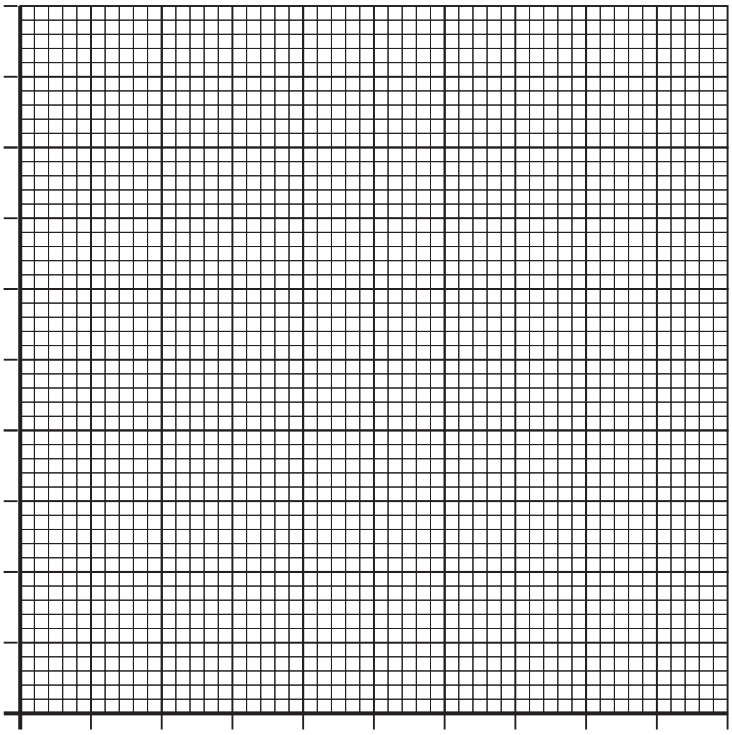

Additional graph paper for question 3 (b)

X840760130

MARKS | DO NOT WRITE IN THIS MARGIN

ADDITIONAL SPACE FOR ANSWERS AND ROUGH WORK

X840760131

MARKS | DO NOT WRITE IN THIS MARGIN

ADDITIONAL SPACE FOR ANSWERS AND ROUGH WORK

Acknowledgement of copyright
Question 8 Maniki_rus/shutterstock.com

X840760132