National
Qualifications
2024

X840/76/12

Human Biology
Paper 1 — Multiple choice

WEDNESDAY, 15 MAY

9:00 AM – 9:40 AM

Total marks — 25

Attempt ALL questions.

You may use a calculator.

Instructions for the completion of Paper 1 are given on *page 02* of your answer booklet X840/76/02.

Record your answers on the answer grid on *page 03* of your answer booklet.

Space for rough work is provided at the end of this booklet.

Before leaving the examination room you must give your answer booklet to the Invigilator; if you do not, you may lose all the marks for this paper.

SQA ©

X8407612

Total marks — 25

Attempt ALL questions

1. Red blood cells are produced in the bone marrow by differentiation of

A multipotent tissue stem cells

B pluripotent tissue stem cells

C multipotent embryonic stem cells

D pluripotent embryonic stem cells.

2. A molecule of DNA has a thymine to guanine ratio of 3:2.

The molecule contains 1245 adenine bases.

The number of guanine bases in the molecule is

A 415

B 498

C 830

D 1660

3. Identify the catabolic reaction.

A small molecules $\xrightarrow{\text{requires energy}}$ large molecule

B small molecules $\xrightarrow{\text{releases energy}}$ large molecule

C large molecule $\xrightarrow{\text{requires energy}}$ small molecules

D large molecule $\xrightarrow{\text{releases energy}}$ small molecules

4.

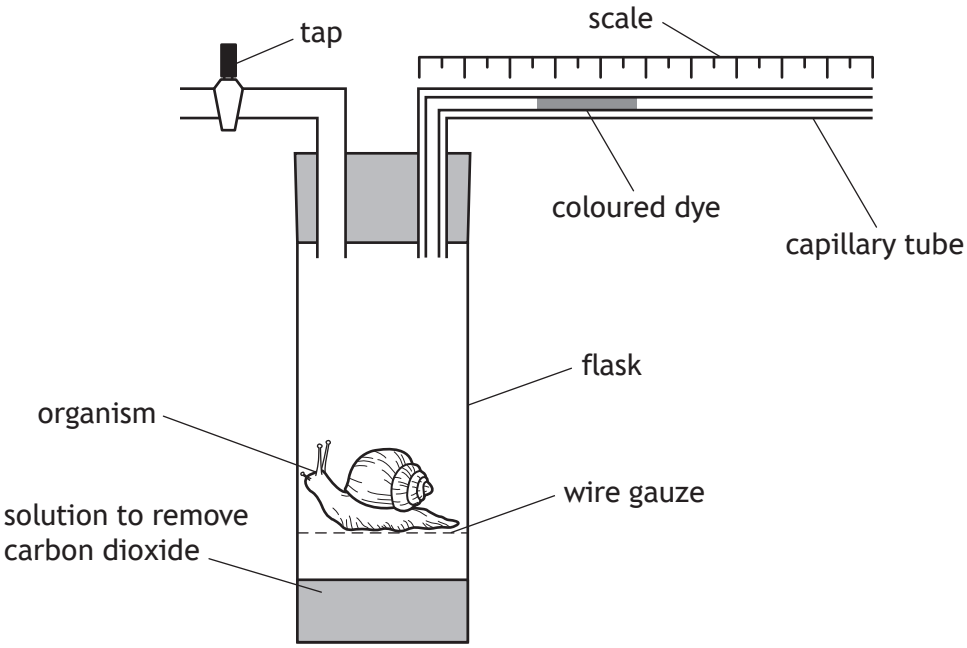

An investigation was carried out to compare the rate of respiration of an organism at different temperatures. The apparatus was set up as shown.

The investigation was repeated at four different temperatures. The organism was left in the apparatus for 30 minutes at each temperature.

A suitable control for this investigation would be to use the same set up with

A more organisms

B a wider range of temperatures

C glass beads in place of organism

D no solution to remove carbon dioxide.

5. What term describes the use of genome information in the choice of drugs that may be prescribed to a patient?

A Bioinformatics

B Human genomics

C Pharmacogenetics

D Genomic sequencing

[Turn over

6.

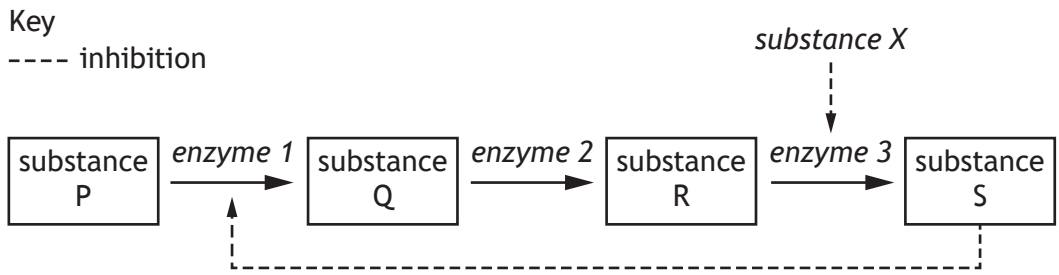

The diagram shows a metabolic pathway and two ways that it can be inhibited.

The effect of both inhibitors is reduced by increasing substrate concentration.

Which row in the table identifies the two types of inhibition?

	Inhibition due to substance S	**Inhibition due to substance X**
A	feedback	competitive
B	competitive	non-competitive
C	feedback	non-competitive
D	non-competitive	competitive

7. Which of the following mutations results in a premature stop codon causing a shorter protein to be produced?

A Missense

B Nonsense

C Splice-site

D Frameshift

8. The diagrams show three pairs of homologous chromosomes before and after chromosome mutations occur.

before mutation

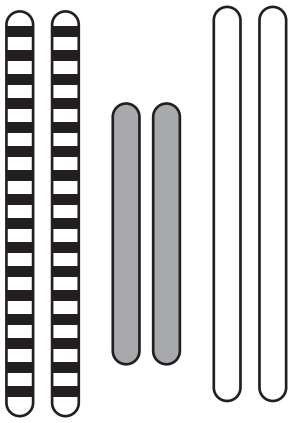

after mutation

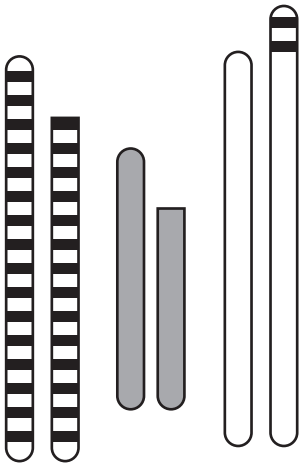

Which of the following types of chromosome mutation have occurred?

A Inversion and translocation

B Deletion and duplication

C Duplication and inversion

D Deletion and translocation

9. During exercise, an oxygen debt can build up.

When the oxygen debt is repaid, lactate is converted in the liver to

A pyruvate and glucose

B carbon dioxide and water

C pyruvate and water

D carbon dioxide and glucose.

[Turn over

10. PCR is a reaction that amplifies a section of DNA and involves three temperature changes per cycle.

Calculate how many temperature changes the reaction would undergo if there were 256 copies of the DNA section produced.

A 3

B 8

C 21

D 24

11. In the testes, sperm are produced by

A mitosis in the seminal vesicles

B meiosis in the seminal vesicles

C mitosis in the seminiferous tubules

D meiosis in the seminiferous tubules.

12.

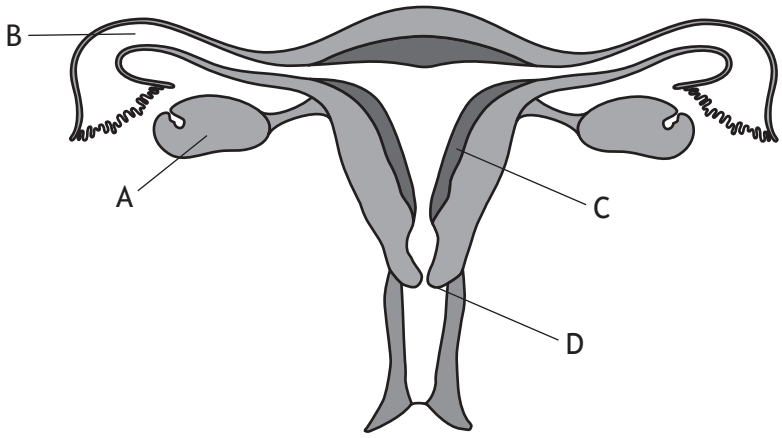

The diagram represents the female reproductive system.

Identify the structure affected by the progesterone-only (mini) pill as a means of contraception.

13.

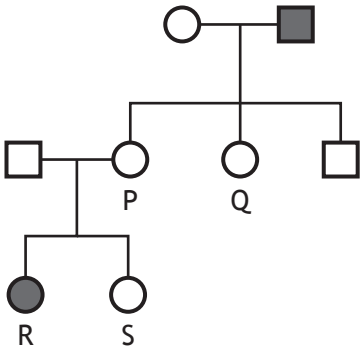

Thalassaemia is a recessive inherited blood condition in which individuals produce abnormal haemoglobin.

The diagram shows the children and grandchildren of a male with thalassaemia and a female who is homozygous.

Key

- unaffected male
- affected male
- unaffected female
- affected female

Which of the labelled individuals confirms that thalassaemia is **not** a sex-linked condition?

A P

B Q

C R

D S

14. Artificial insemination requires

A PGD to identify single gene disorders

B several samples of semen to be collected

C surgical removal of eggs from the ovaries

D the head of a sperm to be drawn into a needle.

[Turn over

15. Phenylketonuria (PKU) is an inherited disorder caused by a mutation that affects a reaction in a metabolic pathway.

Which row in the table identifies the type of mutation and reaction affected?

	Type of mutation	Reaction affected
A	deletion	phenylalanine → tyrosine
B	deletion	tyrosine → phenylalanine
C	substitution	phenylalanine → tyrosine
D	substitution	tyrosine → phenylalanine

16. The table shows some measurements taken from an athlete before and after a 3-month training camp.

	Resting heart rate (bpm)	Stroke volume (l)
Before training	60	0.07
After training	51	0.09

Calculate the increase in cardiac output after training.

A 0.02

B 0.39

C 4.59

D 9.29

17. An atheroma may rupture, damaging the endothelium. This triggers the release of clotting factors, which activates a cascade of reactions.

Which of the following reactions comes first in the cascade?

A Fibrinogen → fibrin

B Fibrin → fibrinogen

C Prothrombin → thrombin

D Thrombin → prothrombin

18. Which of the following would be used to calculate the BMI of an individual?

A Body mass divided by height squared
B Body mass squared divided by height
C Height squared divided by body mass
D Height divided by body mass squared

19. The corpus callosum

A allows the transfer of information between cerebral hemispheres
B allows the localisation of brain functions in the cerebral cortex
C processes information from the opposite side of the cerebrum
D transfers information between short-term memory and long-term memory.

20. Which of the following is **not** a function of the association areas in the cerebral cortex?

A Imagination
B Language processing
C Coordinating balance
D Determining personality and intelligence

21. A recreational drug can stimulate the reward pathway in the brain by

A blocking the dopamine reuptake protein
B blocking the endorphin reuptake protein
C acting as an antagonist at dopamine receptors
D acting as an antagonist at endorphin receptors.

[Turn over

22.

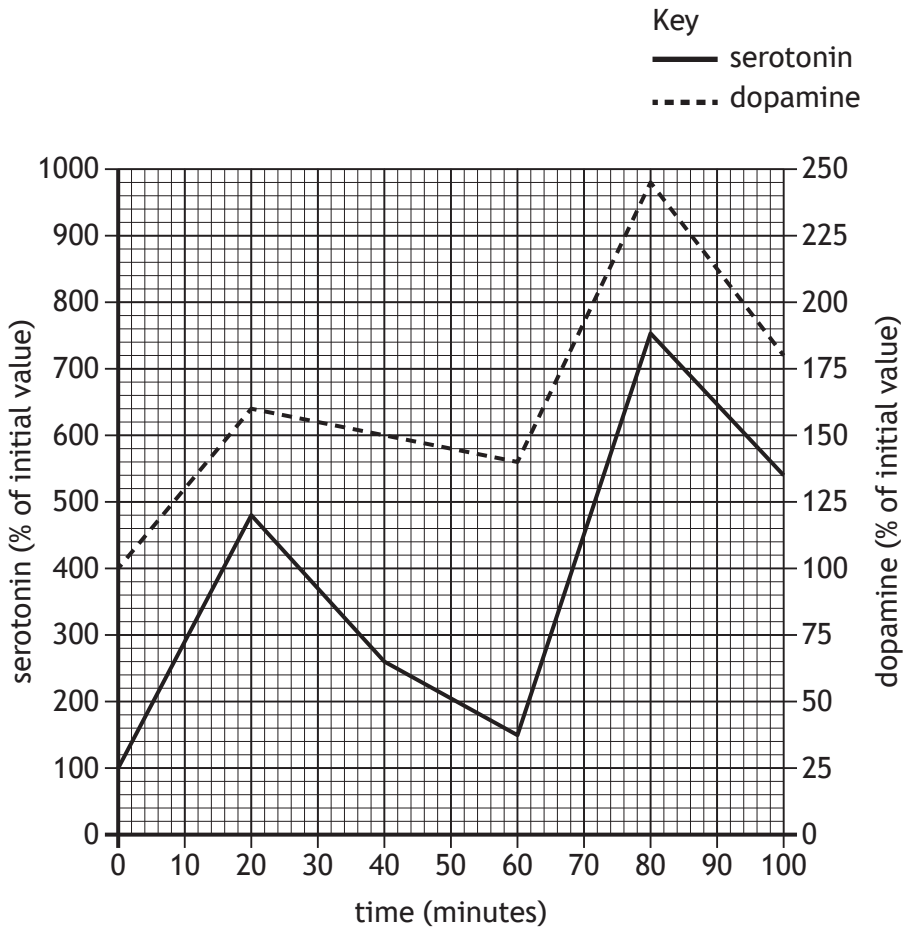

The graph contains information about serotonin and dopamine levels in an individual, following injections of a drug at 0 and 60 minutes.

Predict what the individual's dopamine levels will be at 120 minutes.

A 80%

B 115%

C 320%

D 460%

23. The list shows cell types found in the immune system.

1. Mast cell
2. Phagocyte
3. Lymphocyte

Which of these cell types are involved in non-specific body defences against disease?

A 2 only

B 1 and 2 only

C 2 and 3 only

D 1, 2 and 3

24. An investigation was carried out into the use of different types of adjuvants on the effectiveness of a vaccine.

Four vaccines were prepared, each containing a different type of adjuvant and antigens against the pathogen.

The effectiveness of each vaccine was measured at 7 days and 14 days after immunisation.

Identify the independent variable in this investigation.

A Volume of the vaccine

B Type of adjuvant used

C Effectiveness of the vaccine

D Length of time left after immunisation

25. To establish herd immunity against measles 90% of a population must be successfully vaccinated.

The measles vaccine is not successful in some individuals who have a weakened immune system.

Which of the following populations is most at risk of a measles outbreak?

	Number of vaccinated individuals in the population	**Number of vaccinated individuals where vaccine was not successful**	**Population**
A	600 000	10 000	630 000
B	202 000	2000	220 000
C	410 000	5000	450 000
D	300 000	5000	340 000

[END OF QUESTION PAPER]

SPACE FOR ROUGH WORK

SPACE FOR ROUGH WORK

[BLANK PAGE]

DO NOT WRITE ON THIS PAGE

[BLANK PAGE]

DO NOT WRITE ON THIS PAGE

[BLANK PAGE]

DO NOT WRITE ON THIS PAGE

FOR OFFICIAL USE

National Qualifications 2024

Mark

X840/76/01

Human Biology Paper 2

WEDNESDAY, 15 MAY

10:10 AM – 12:30 PM

X840760 1

Fill in these boxes and read what is printed below.

Full name of centre

Town

Forename(s)

Surname

Number of seat

Date of birth

Day | Month | Year

Scottish candidate number

Total marks — 95

Attempt ALL questions.

You may use a calculator.

Question 15 contains a choice.

Write your answers clearly in the spaces provided in this booklet. Additional space for answers and rough work is provided at the end of this booklet. If you use this space you must clearly identify the question number you are attempting. Any rough work must be written in this booklet. Score through your rough work when you have written your final copy.

Use **blue** or **black** ink.

Before leaving the examination room you must give this booklet to the Invigilator; if you do not, you may lose all the marks for this paper.

SQA ©

X840760101

MARKS | DO NOT WRITE IN THIS MARGIN

Total marks — 95

Attempt ALL questions

Question 15 contains a choice

1.

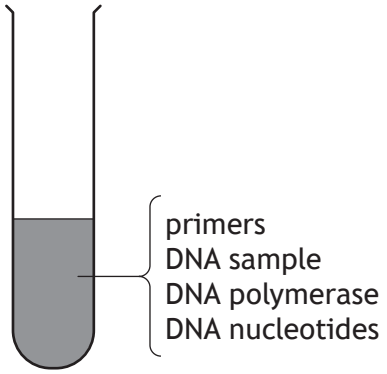

To confirm an individual is infected with the herpes virus, a test to detect viral DNA can be carried out using the polymerase chain reaction (PCR) on a sample from the individual.

The diagram shows substances that are required to allow PCR to take place.

(a)

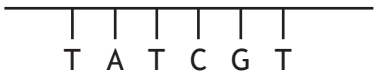

Give the complementary DNA base sequence for the section of viral DNA shown. **1**

_____

(b) (i) State a temperature used to separate the DNA strands during PCR. **1**

_____ °C

(ii) State the role of primers and DNA polymerase in PCR. **2**

Primers _____

_____

DNA polymerase _____

_____

MARKS | DO NOT WRITE IN THIS MARGIN

1. (continued)

(c) State two uses of PCR, other than diagnosing viral infections. **2**

1. _____

2. _____

[Turn over

Looking for more resources? Visit https://sqa.my/ – Scotland's #1 Past Paper Archive

MARKS | DO NOT WRITE IN THIS MARGIN

2.

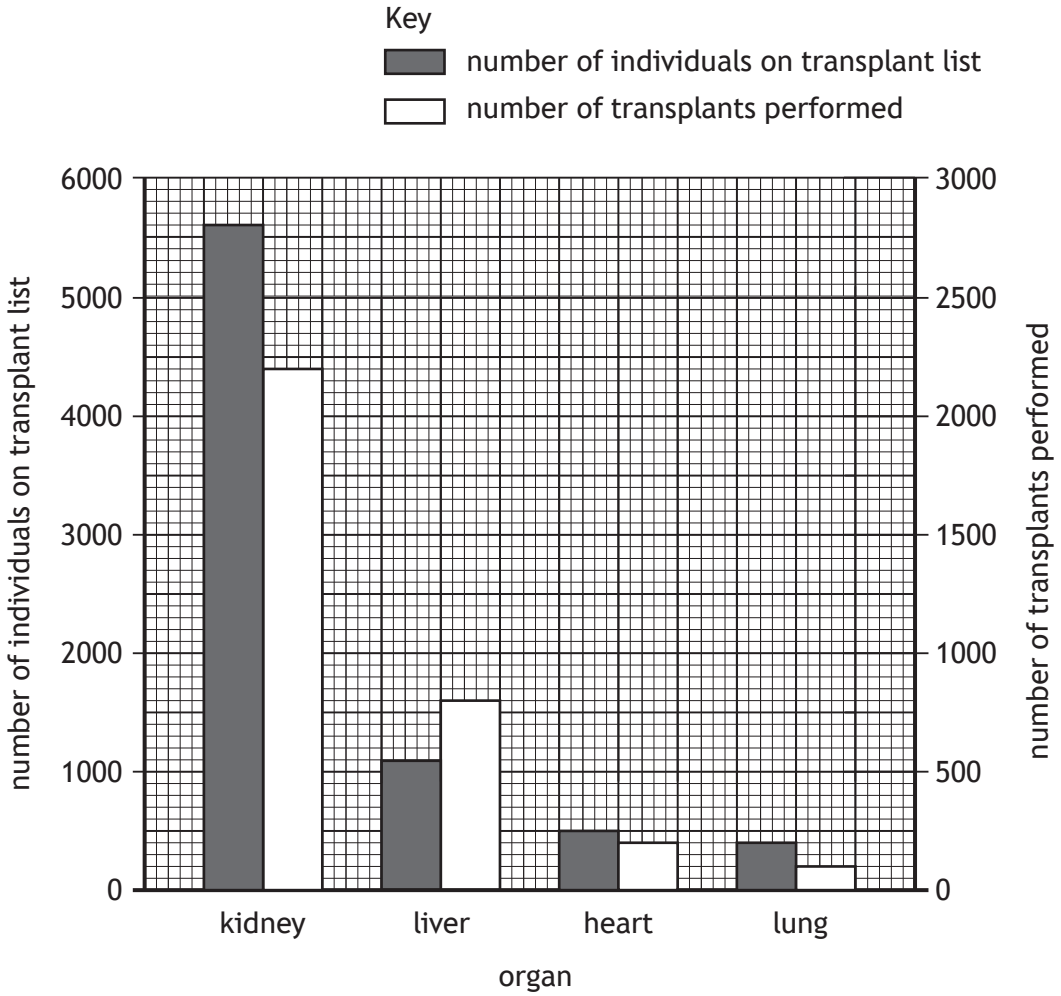

The graph contains information on some organ transplants performed during 2020 in the UK. It also shows the number of individuals waiting on the transplant list at the start of 2020.

(a) (i) State the number of lung transplants performed in 2020. **1**

_____

(ii) Use information from the graph to calculate the percentage of individuals who received a kidney transplant after being on the transplant list at the start of 2020. **1**

Space for calculation

_____ %

* X 8 4 0 7 6 0 1 0 4 *

MARKS | DO NOT WRITE IN THIS MARGIN

2. (continued)

(b) The table shows the total number of transplants performed in three different countries in 2020.

Country	Number of transplants performed (per million of the population)
Scotland	72
England	47
Wales	40

(i) In 2020 the population of England was 57 million.

Calculate how many transplants were performed in England during 2020. **1**

Space for calculation

(ii) Explain why the data are presented as the number of transplants performed per million of the population. **1**

[Turn over

3.

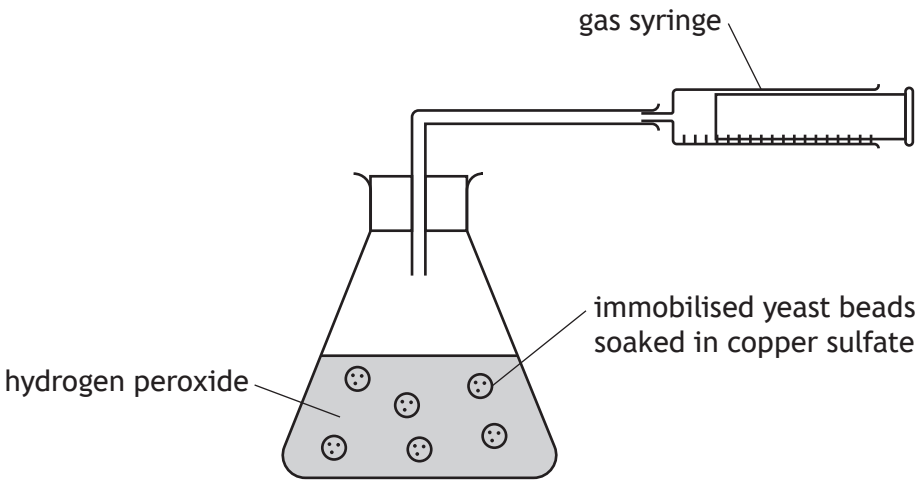

Catalase is an enzyme that breaks down hydrogen peroxide into oxygen and water. An investigation was carried out into the effect of inhibitor concentration on catalase activity.

Yeast cells containing catalase can be trapped in a gel substance to become 'immobilised' as gel beads. The catalase remains active within these beads.

Immobilised yeast beads were placed in different concentrations of the inhibitor copper sulfate for 24 hours. The beads were then added to a flask of hydrogen peroxide and the oxygen produced was collected in a gas syringe over a five-minute period.

The table shows the results of the investigation.

Concentration of copper sulfate (mmol/l)	Volume of oxygen collected (cm^3)		
	Experiment 1	Experiment 2	Average
0	80	84	82
5	65	71	68
10	45	45	45
25	26	24	25
50	15	17	16

(a) (i) State two variables, other than those shown above, that should be controlled so that a valid conclusion can be drawn. **2**

1. _____

2. _____

3. (a) (continued) **MARKS** DO NOT WRITE IN THIS MARGIN

(ii) Suggest an advantage of using immobilised yeast beads rather than yeast in solution. **1**

(iii) Suggest why the immobilised yeast beads were left in the copper sulfate solution for 24 hours before adding them to the hydrogen peroxide. **1**

(b)

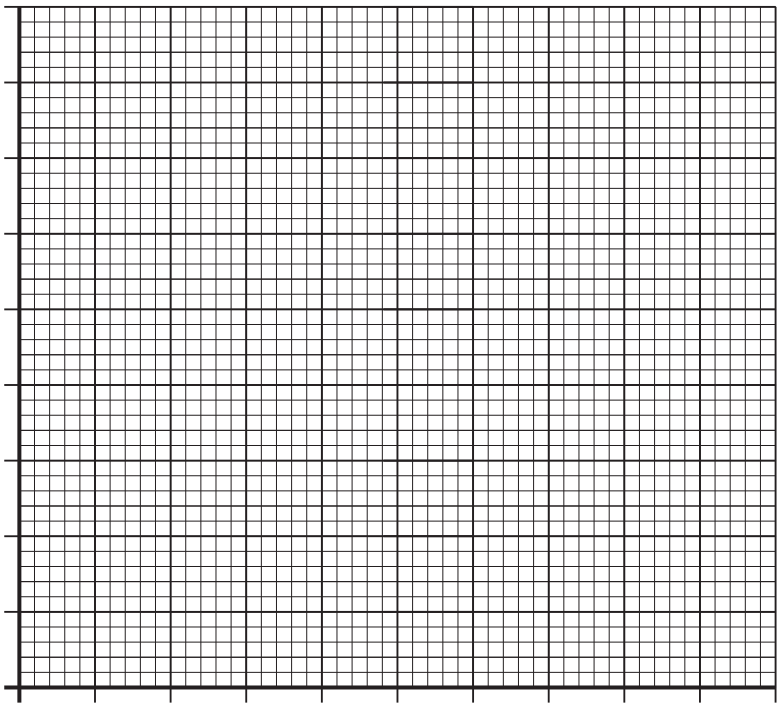

Using data from the table, draw a line graph to show the average volume of oxygen collected. **2**

(Additional graph paper, if required, can be found on *page 31*.)

(c) State the conclusion that can be drawn from this investigation. **1**

MARKS | DO NOT WRITE IN THIS MARGIN

4. Cellular respiration takes place to generate ATP.

(a) The statements refer to events that occur during respiration in a muscle cell.

Letter	Statement
W	Carbon dioxide is released.
X	An acetyl group combines with coenzyme A.
Y	Glucose is broken down into pyruvate.
Z	Dehydrogenase enzymes remove hydrogen ions and electrons.

(i) Use letters from the table to identify the statements that apply to glycolysis. **1**

_____

(ii) Name the substance that is broken down to form the acetyl group that combines with coenzyme A. **1**

_____

(iii) Oxaloacetate combines with an acetyl group to form another substance.

Name this substance. **1**

_____

MARKS | DO NOT WRITE IN THIS MARGIN

4. (continued)

(b)

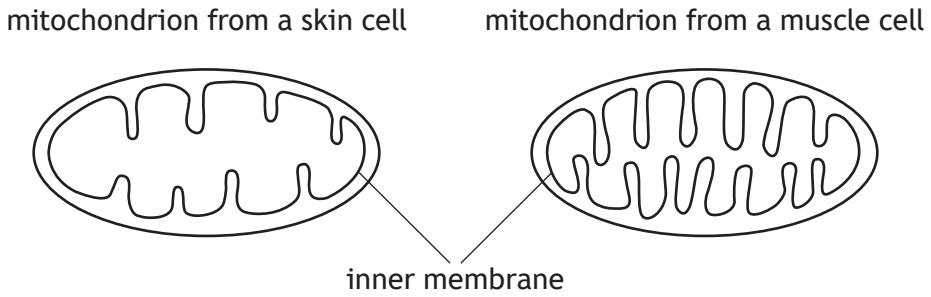

The diagram shows the structure of mitochondria from a skin cell and a muscle cell.

Use the diagram to suggest why mitochondria from muscle cells can generate more ATP than skin cells. **2**

(c) Slow-twitch muscle fibres are useful for endurance activities as they can sustain contractions for long periods of time.

Describe one structural feature of slow-twitch muscle fibres. **1**

[Turn over

MARKS | DO NOT WRITE IN THIS MARGIN

5.

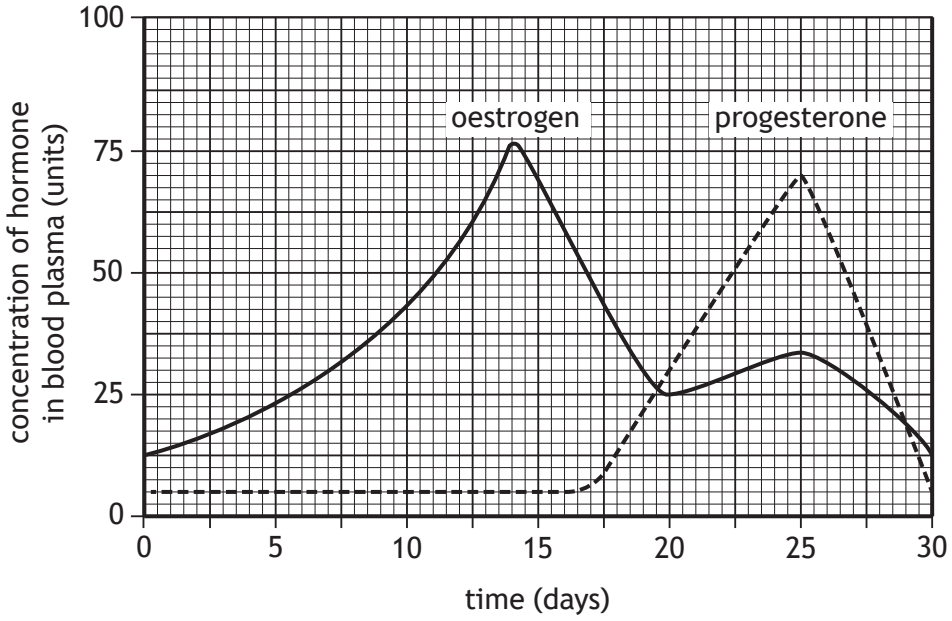

The graph shows the concentrations of the ovarian hormones, oestrogen and progesterone, in a female's blood plasma during the menstrual cycle.

(a) During the first half of the cycle, the concentration of oestrogen in the blood plasma increases.

(i) Describe the role of follicle stimulating hormone (FSH) in causing this increase in oestrogen concentration. **2**

(ii) Describe how this increase in oestrogen concentration would affect the uterus. **1**

(iii) The high concentration of oestrogen at day 14 stimulates a surge in luteinising hormone (LH).

Describe the effect of this surge in LH on the ovary. **1**

* X 8 4 0 7 6 0 1 1 0 *

MARKS | DO NOT WRITE IN THIS MARGIN

5. (continued)

(b) During the second half of the cycle, the concentration of progesterone in the blood plasma increases.

(i) Calculate how many times greater the concentration of progesterone is on day 25 compared to its concentration on day 15. **1**

Space for calculation

_____ times greater

(ii) Name the structure within the ovary that produces progesterone. **1**

_____

(c) This female is receiving treatment for infertility.

(i) Describe evidence from the graph which indicates that she has **not** become pregnant during this menstrual cycle. **1**

_____

_____

(ii) It was discovered that her oviducts were blocked, reducing the chance of successful fertilisation.

Identify a suitable treatment and describe how the treatment would increase the chance of fertilisation. **2**

Treatment _____

Description _____

_____

[Turn over

MARKS | DO NOT WRITE IN THIS MARGIN

6. Routine blood tests are carried out throughout pregnancy to monitor the concentration of marker chemicals.

(a) Describe a problem with the results that could occur if a blood test is carried out at the wrong time during pregnancy. **1**

(b) A blood test showed unusually low levels of a protein in a pregnant female's blood. After medical advice, a diagnostic test called amniocentesis was carried out.

Suggest why amniocentesis was carried out instead of chorionic villus sampling (CVS). **1**

(c)

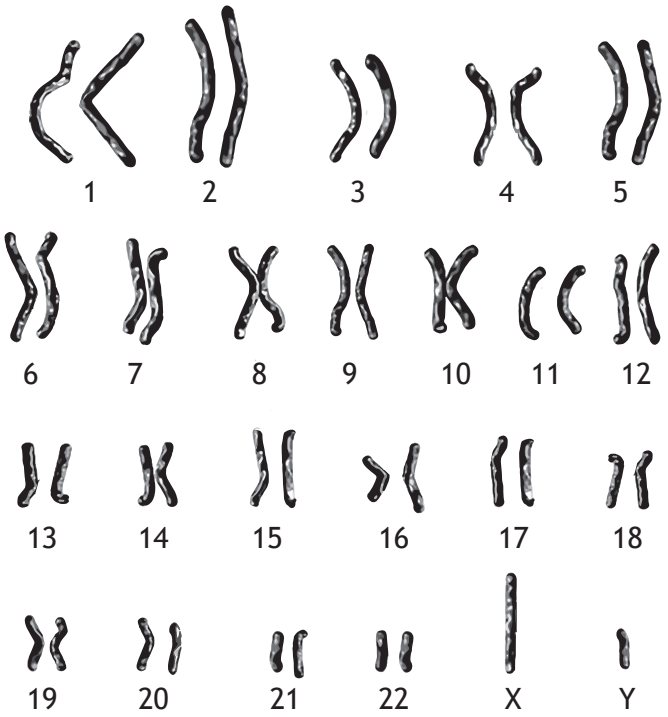

Samples taken during amniocentesis were used to culture cells and the following image showing the fetal chromosomes was then produced.

(i) State the name given to an image of chromosomes arranged in this way. **1**

(ii) State the term used to describe chromosomes 1 to 22. **1**

X840760112

[Turn over for next question

DO NOT WRITE ON THIS PAGE

X840760113

MARKS | DO NOT WRITE IN THIS MARGIN

7. The table shows an individual's blood flow rate to different parts of the body at rest and during exercise.

Part of body	Blood flow rate at rest (cm^3/min)	Blood flow rate during exercise (cm^3/min)
Brain	450	750
Heart muscle	250	1000
Skeletal muscles	1000	12 000
Intestines	1500	500

(a) (i) Calculate the percentage increase in the blood flow rate to the heart muscle from rest to exercise. **1**

Space for calculation

_____ %

(ii) Calculate the simple whole number ratio of the blood flow rate to the individual's intestines, skeletal muscles and brain during exercise. **1**

Space for calculation

_____ : _____ : _____

intestines skeletal muscles brain

(iii) During exercise, blood flow to the intestines and skeletal muscles changes.

Complete the table to show how these changes would occur. **2**

Part of body	Change in blood flow rate	Process controlling blood flow
	decrease	
	increase	

MARKS | DO NOT WRITE IN THIS MARGIN

7. (continued)

(b)

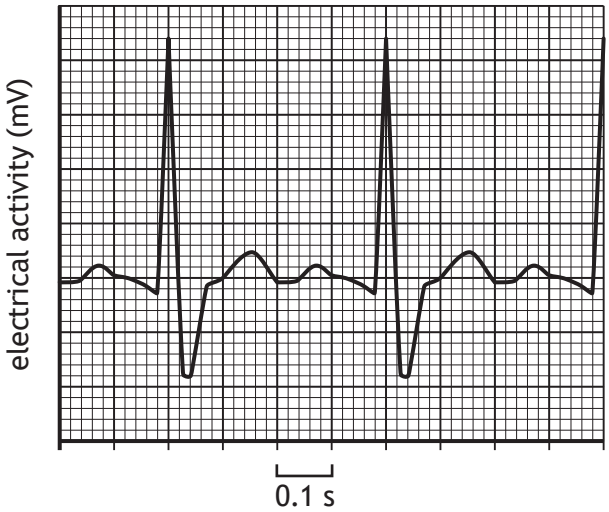

(i) The graph shows part of an ECG trace taken when the individual was exercising.

Use information from the ECG trace to calculate their heart rate during exercise. **1**

Space for calculation

_____ beats/minute

(ii) Describe the role of nerves in the autonomic nervous system to bring about an increase in heart rate. **1**

_____

_____

[Turn over

* X 8 4 0 7 6 0 1 1 5 *

MARKS | DO NOT WRITE IN THIS MARGIN

8.

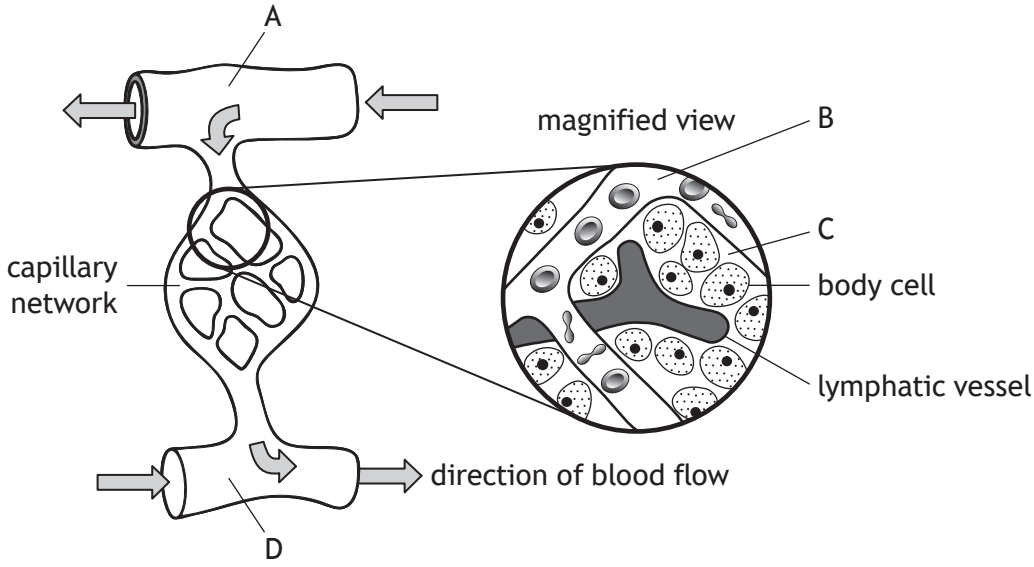

The diagram represents a capillary network and its associated blood vessels.

(a) (i) Name liquid B. **1**

_____

(ii) Name the process that forms liquid C. **1**

_____

(b) Explain why blood vessel A requires a thicker muscular wall than blood vessel D. **1**

_____

_____

(c) (i) Describe a feature of blood capillaries that allows the rapid diffusion of molecules into and out of the bloodstream to occur. **1**

_____

_____

(ii) Name a type of molecule that is normally unable to leave the bloodstream in a capillary network. **1**

_____

X840760116

MARKS | DO NOT WRITE IN THIS MARGIN

8. (continued)

(d) (i) Describe the function of the lymphatic vessel shown in the diagram. **1**

_____

_____

(ii) Suggest a reason why lymphatic vessels contain valves. **1**

_____

_____

[Turn over

MARKS | DO NOT WRITE IN THIS MARGIN

9. A medical investigation was carried out into the effect of energy drinks on blood pressure. Energy drinks contain glucose and caffeine.

20 participants were divided into two groups.

Group 1 participants consumed 250 cm^3 of an energy drink.

Group 2 participants consumed 250 cm^3 of water.

Each participant's blood pressure was measured before consuming the drink and again three hours later.

(a) Describe how a sphygmomanometer is used to measure systolic blood pressure. **2**

(b) **Table 1** shows the average blood pressures of both groups.

Table 1

	Average blood pressure (mmHg)	
Group	**Before consuming drink**	**Three hours after consuming drink**
1	123/75	123/84
2	122/74	122/74

(i) Identify the dependent variable in this investigation. **1**

(ii) State one conclusion that can be drawn from these results. **1**

X840760118

MARKS | DO NOT WRITE IN THIS MARGIN

9. (b) (continued)

(iii) The mean arterial blood pressure (MAP) can be calculated using the formula:

$$\text{MAP} = \text{diastolic pressure} + \left(\frac{\text{pulse pressure}}{3}\right)$$

Pulse pressure is the difference between systolic and diastolic pressure.

Three calculated MAP values are shown in **Table 2**.

Table 2

	MAP (mmHg)	
Group	**Before consuming drink**	**Three hours after consuming drink**
1	91	
2	90	90

Use the information in **Table 1** to complete **Table 2** to show the MAP for group 1 after consuming the energy drink. **1**

Space for calculation

(c) Name the condition in which an individual has sustained high blood pressure. **1**

_____

[Turn over

MARKS | DO NOT WRITE IN THIS MARGIN

10. A study was carried out to determine if there is a link between low levels of vitamin D and type 1 diabetes.

Vitamin D blood concentrations were measured in a group of individuals with type 1 diabetes and in a control group. There were equal numbers in both groups.

The results are shown in the table.

Group	Individuals with low concentrations of vitamin D (%)
Individuals with type 1 diabetes	91
Control	59

(a) (i) State one variable that would have to be taken into account when allocating individuals to the groups in this study. **1**

_____

(ii) A student concluded from these results that low concentrations of vitamin D increases the risk of developing type 1 diabetes.

Suggest why this conclusion may be incorrect. **1**

_____

_____

(iii) The total number of individuals involved in the study was 400.

Calculate the number of individuals in the control group who had low concentrations of vitamin D. **1**

Space for calculation

_____

(iv) Describe how the reliability of the study could be increased. **1**

_____

_____

X840760120

MARKS | DO NOT WRITE IN THIS MARGIN

10. (continued)

(b)

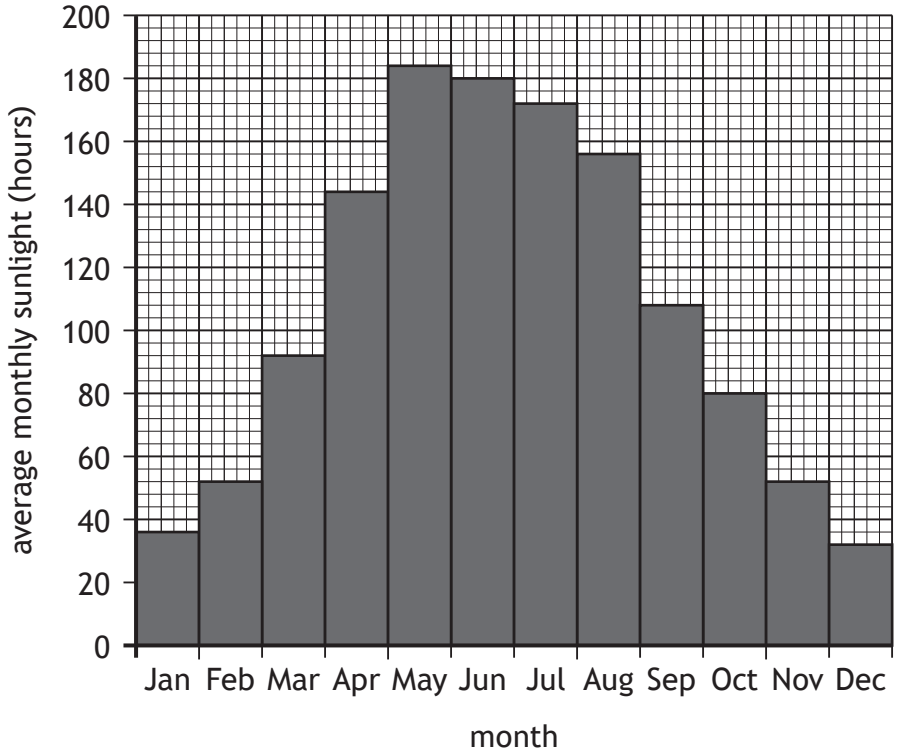

When skin is exposed to sunlight the production of vitamin D increases.

The graph shows the average monthly hours of sunlight in a city in Scotland throughout the year.

(i) Use data from the graph to describe the changes that occur in the average monthly hours of sunlight throughout the year. **2**

(ii) Most individuals produce enough vitamin D in their skin when the levels of sunlight are higher than 100 hours per month.

During which months would an individual living in this city need to obtain more of their vitamin D from their diet? **1**

[Turn over

MARKS | DO NOT WRITE IN THIS MARGIN

11.

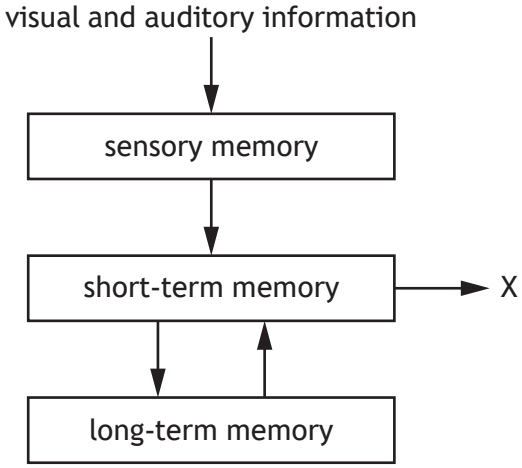

The diagram represents the flow of information from the environment through memory.

(a) Name process X. **1**

_____

(b) Name the model that is used to explain the ability of the short-term memory to perform simple cognitive tasks. **1**

_____

(c) A mobile phone number typically consists of 11 numbers.

Explain why it is difficult to store a mobile phone number in the short-term memory. **1**

_____

_____

MARKS | DO NOT WRITE IN THIS MARGIN

11. (continued)

(d) In an investigation into the recall of information from long term memory, a large group of students was divided into two sub-groups.

The students were then given a list of 20 words to memorise in one minute.

Group 1 was given a list of the words arranged into four different categories.

Group 2 was given a list that contained the same words but in a random order.

Five minutes later the students had to write down all the words they could recall from the list.

(i) Suggest a method that could be used to randomly allocate the students to each sub-group. **1**

_____

_____

(ii) Explain why students in group 1 recalled more words than students in group 2. **1**

_____

_____

_____

(e) Recalling the events that occurred when information was encoded into long term memory can help the later retrieval of the information.

Name the term that is used to describe these events. **1**

_____

[Turn over

MARKS | DO NOT WRITE IN THIS MARGIN

12.

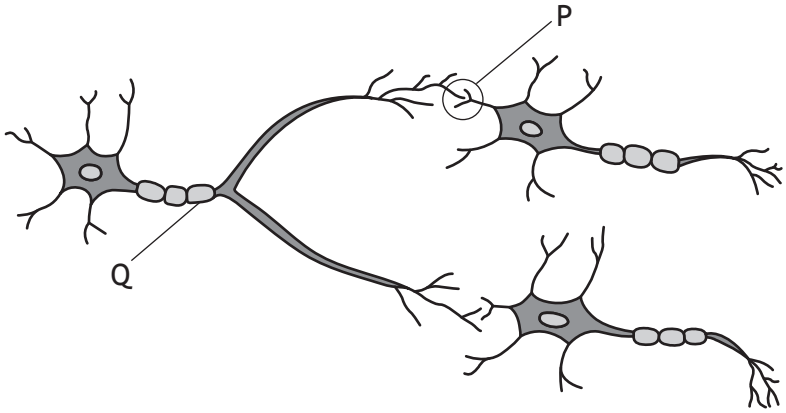

The diagram shows the arrangement of some motor neurons.

(a) Name structure P. **1**

_____

(b) (i) Name the type of neural pathway shown in the diagram. **1**

_____

(ii) Explain how this arrangement of neurons helps with fine motor control when writing. **1**

_____

_____

(c) (i) Name structure Q. **1**

_____

(ii) Structure Q develops from birth to adolescence.

Describe why this development allows children to become more coordinated as they get older. **1**

_____

_____

X840760124

MARKS | DO NOT WRITE IN THIS MARGIN

12. (continued)

(d) (i) Myasthenia gravis is a disease where the neurotransmitter receptors on skeletal muscles are destroyed.

Suggest how this results in problems with movement. **1**

(ii) Myasthenia gravis is an autoimmune disease.

Describe the immune response that results in an autoimmune disease. **2**

(iii) The populations of three countries are shown in the table.

Country	Population (million)
Scotland	5.4
England	57.0
Wales	3.1

The incidence of Myasthenia gravis throughout the UK is 20 per 100 000.

Calculate how many more people suffer from the disease in England compared to Scotland. **1**

Space for calculation

[Turn over

MARKS | DO NOT WRITE IN THIS MARGIN

13. B lymphocytes form part of the specific immune system.

(a) Describe the mechanism of action of B lymphocytes against pathogens. **3**

(b) The specific immune system can respond to substances that are harmless to the body.

State the term used for this response. **1**

MARKS | DO NOT WRITE IN THIS MARGIN

14.

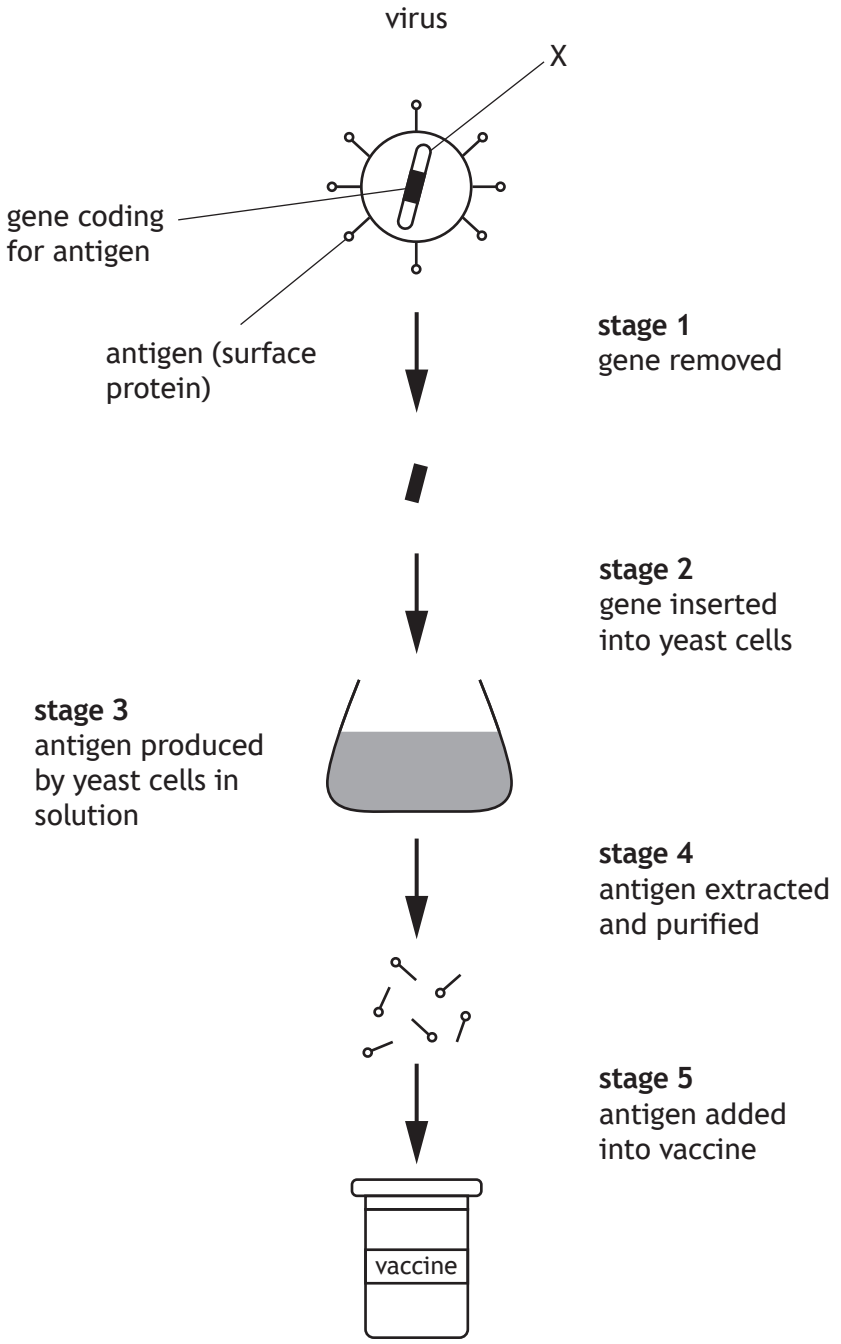

The diagram shows stages in the development of a vaccine against a virus.

(a) Suggest what structure X represents. **1**

_____

[Turn over

MARKS | DO NOT WRITE IN THIS MARGIN

14. (continued)

(b) The development of this vaccine involves using part of the virus as an antigen.

State another source of antigens that can be used to produce vaccines. **1**

(c) (i) Explain why new vaccines must be subjected to clinical trials before being licensed for use. **1**

(ii) Describe how a double-blind procedure prevents a biased interpretation of the results from a clinical trial. **1**

(d) A new influenza vaccine is developed every year.

Explain why this is required to protect the body from the influenza virus. **2**

X840760128

MARKS | DO NOT WRITE IN THIS MARGIN

15. Attempt **either** A **or** B.

Write your answer in the space below and on *page 30*.

A Write notes on somatic and germline cells, including cell divison in both these cell types. **8**

OR

B Write notes on the production of the primary and mature mRNA transcripts. **8**

You may use labelled diagrams where appropriate.

X840760129

MARKS | DO NOT WRITE IN THIS MARGIN

ADDITIONAL SPACE FOR ANSWER to question 15

[END OF QUESTION PAPER]

X840760130

MARKS | DO NOT WRITE IN THIS MARGIN

ADDITIONAL SPACE FOR ANSWERS AND ROUGH WORK

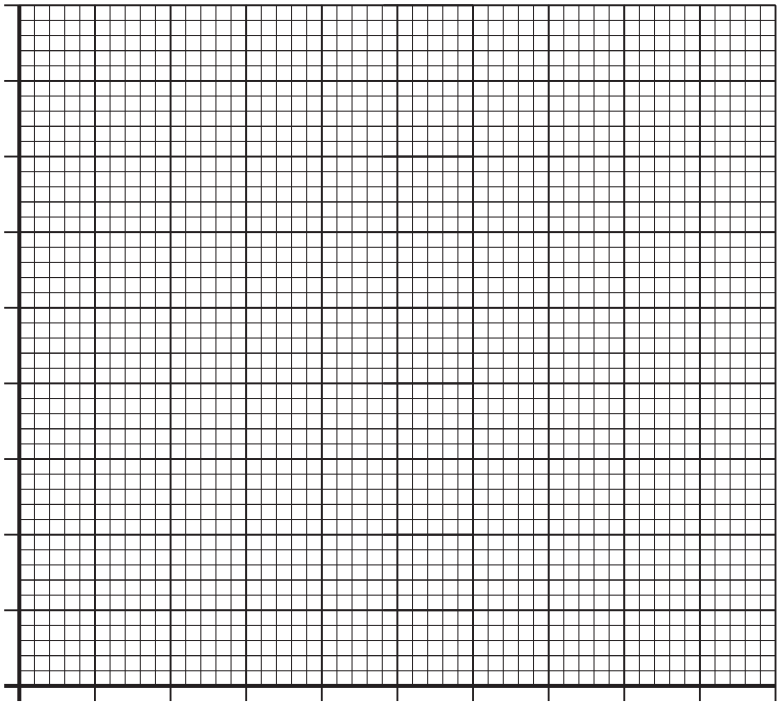

Additional graph paper for question 3 (b)

X840760131

MARKS | DO NOT WRITE IN THIS MARGIN

ADDITIONAL SPACE FOR ANSWERS AND ROUGH WORK

X840760132

MARKS | DO NOT WRITE IN THIS MARGIN

ADDITIONAL SPACE FOR ANSWERS AND ROUGH WORK

X840760133

[BLANK PAGE]

DO NOT WRITE ON THIS PAGE

X840760134

[BLANK PAGE]

DO NOT WRITE ON THIS PAGE

X840760135

[BLANK PAGE]

DO NOT WRITE ON THIS PAGE

X840760136