FOR OFFICIAL USE

National
Qualifications
2021 ASSESSMENT RESOURCE

Mark

X855/76/01 Photography

Duration — 1 hour

X855760 1

Fill in these boxes and read what is printed below.

Full name of centre

Town

Forename(s)

Surname

Number of seat

Date of birth

Day Month Year

Scottish candidate number

Total marks — 30

SECTION 1 — MULTIPLE CHOICE — 10 marks

Attempt ALL questions.

SECTION 2 — ANALYSIS — 20 marks

Attempt BOTH questions.

Write your answers clearly in the spaces provided in this booklet. Additional space for answers is provided at the end of this booklet. If you use this space you must clearly identify the question number you are attempting.

Use **blue** or **black** ink.

Before leaving the examination room you must give this booklet to the Invigilator; if you do not, you may lose all the marks for this paper.

SQA ©

X855760101

MARKS | DO NOT WRITE IN THIS MARGIN

SECTION 1 — MULTIPLE CHOICE — 10 marks

Attempt ALL questions

Tick (✓) one box in each question

1. What are the three settings within the exposure triangle? **1**

- ☐ EV number, ISO and aperture
- ☐ White balance, shutter speed and EV number
- ☐ Shutter speed, aperture and ISO
- ☐ ISO, shutter speed and white balance

2.

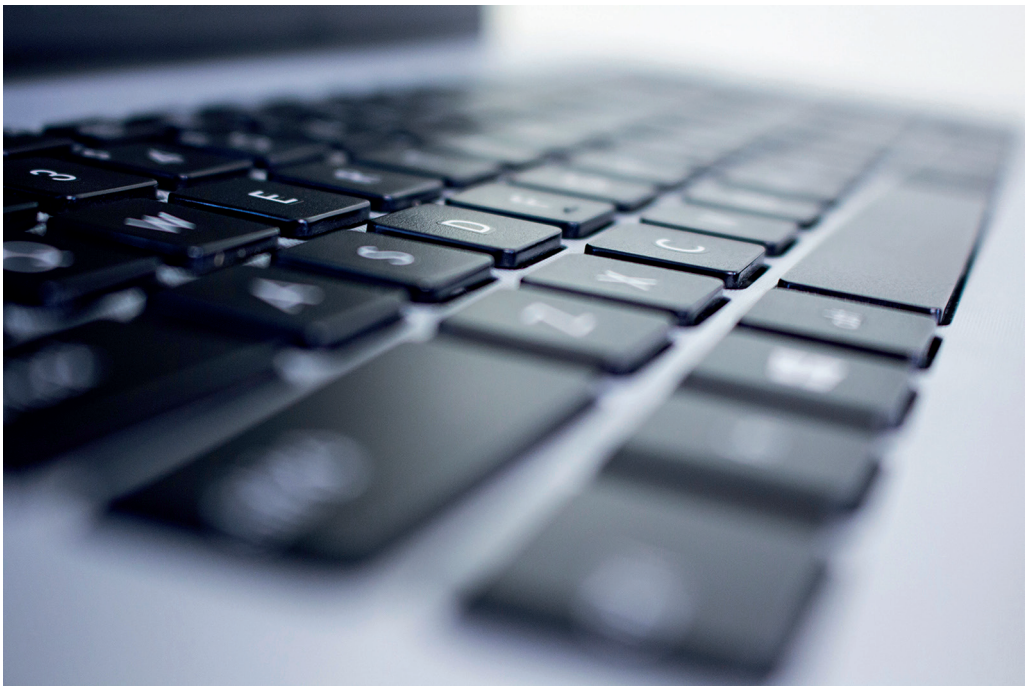

Which camera setting did the photographer use to achieve the shallow depth of field in this image? **1**

- ☐ ISO 100
- ☐ f1.4
- ☐ 1/800 second
- ☐ EV+1

X855760102

MARKS | DO NOT WRITE IN THIS MARGIN

3. Which lighting effect is achieved by placing a diffuser in front of a light source? **1**

- [ ] Hard
- [ ] Back
- [ ] Rim
- [ ] Soft

4. Which image was taken using the fastest shutter speed setting? **1**

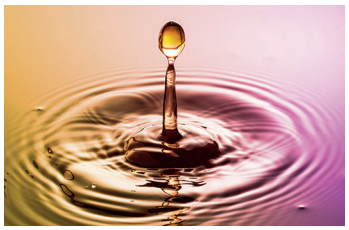

[ ]

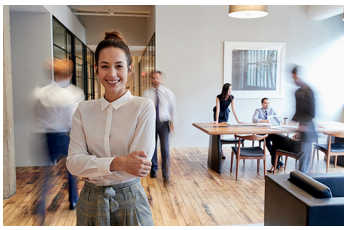

[ ]

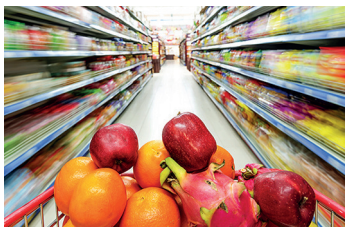

[ ]

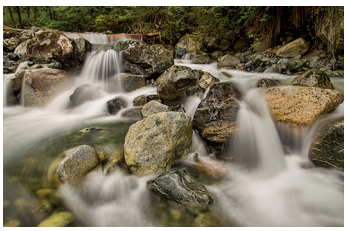

[ ]

[Turn over

MARKS | DO NOT WRITE IN THIS MARGIN

5. The photographer changed the camera's white balance setting after taking Image 1, which resulted in Image 2.

Image 1

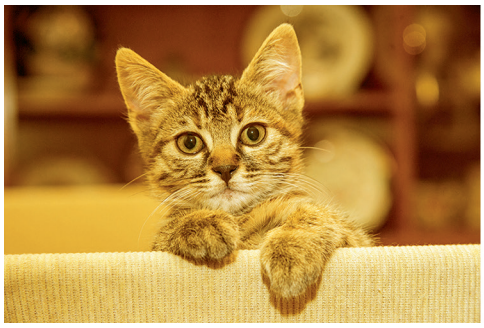

Image 2

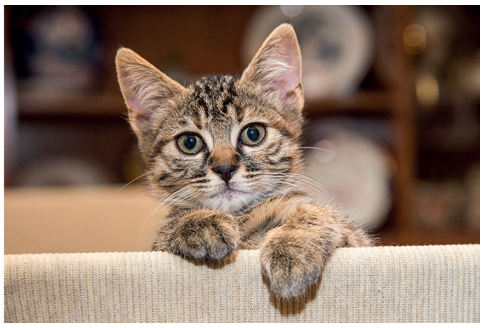

Which white balance setting was used in Image 2? **1**

- [ ] Daylight
- [ ] Cloudy
- [ ] Tungsten
- [ ] Fluorescent

6. A photographer selects landscape pre-set mode on their DSLR camera.
Which statement is correct? **1**

- [ ] Aperture is closed down
- [ ] Focal length is adjusted
- [ ] Camera shake is eliminated
- [ ] Resolution is increased

X855760104

MARKS | DO NOT WRITE IN THIS MARGIN

7. A photographer has prepared an image at 72 dots per inch.

Which output would be the most appropriate for this image? **1**

- [ ] Magazine cover
- [ ] Website graphic
- [ ] A4 photographic print
- [ ] A1 advertising poster

8.

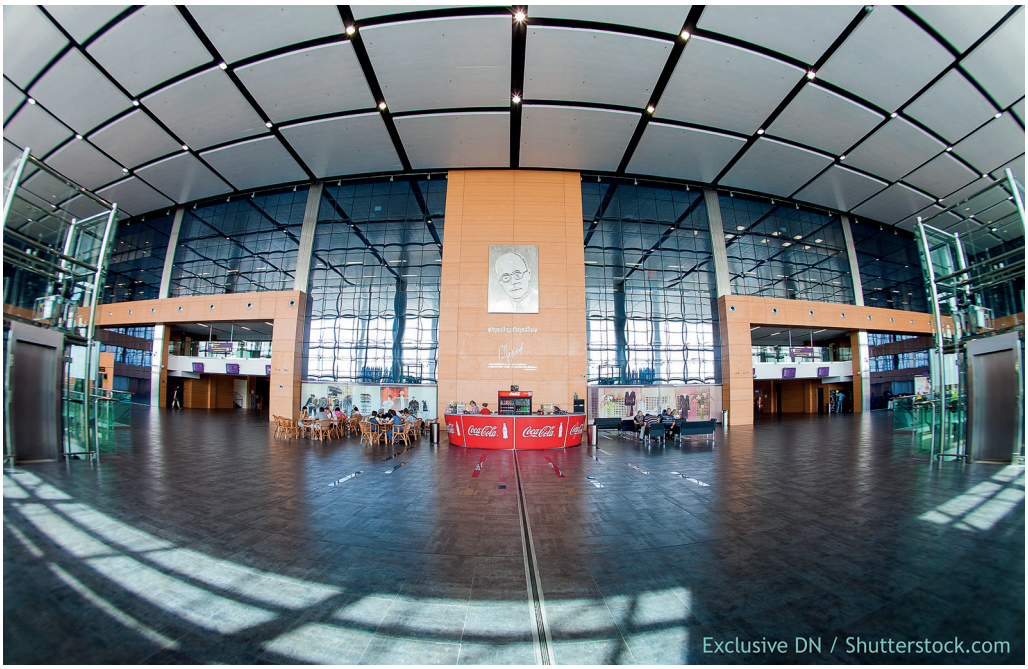

Which focal length did the photographer use to achieve the creative effect in this image? **1**

- [ ] 300 mm
- [ ] 8 mm
- [ ] 35 mm
- [ ] 70 mm

X855760105

MARKS | DO NOT WRITE IN THIS MARGIN

9. Which of the following would cause digital noise in an image? **1**

- ☐ A short focal length
- ☐ A slow shutter speed
- ☐ A high ISO
- ☐ A low resolution

10.

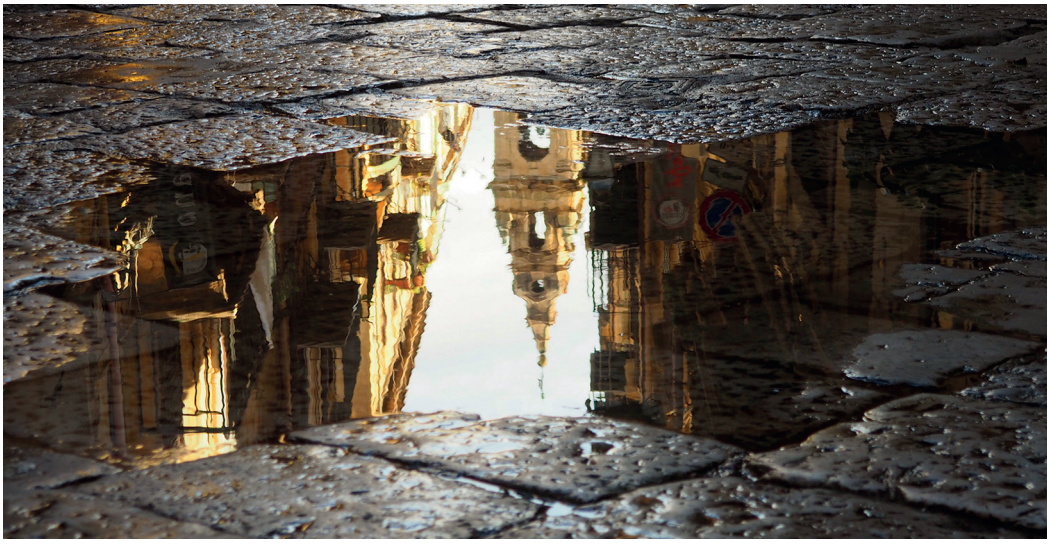

Which of the diagrams below correctly illustrates the specular reflection shown in this image? **1**

Key

→ incident light

- - - - - → reflected light

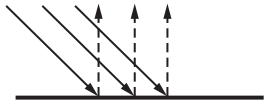

☐

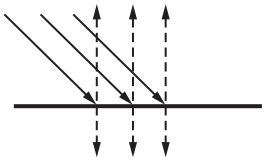

☐

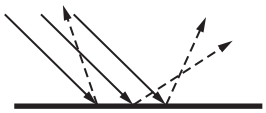

☐

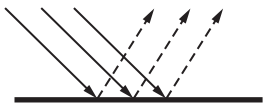

☐

X855760106

MARKS | DO NOT WRITE IN THIS MARGIN

SECTION 2 — ANALYSIS — 20 marks

Attempt BOTH questions

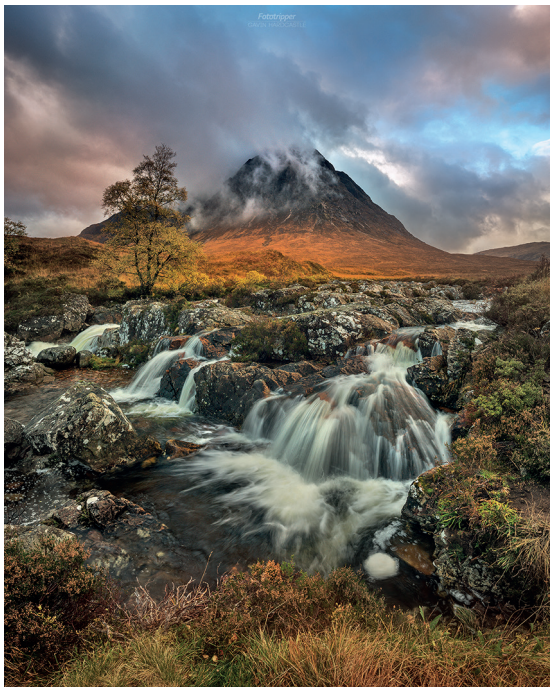

Refer to this image on the supplementary sheet when answering question 11.

Smoke and Water (2017) by Gavin Hardcastle

11. (a) Identify the specific camera control which the photographer has used in this image to capture the appearance of the water.

Explain how the photographer has used this camera control to create this effect. **2**

Camera control _____

Explanation _____

_____

_____

_____

_____

_____

_____

X855760107

MARKS | DO NOT WRITE IN THIS MARGIN

11. (continued)

(b) Identify **four** pieces of equipment, apart from a camera, which could have been used when taking this image.

Explain why the photographer would have chosen to use each piece of equipment. **4**

Equipment 1 _____

Explanation _____

_____

_____

_____

_____

_____

_____

_____

Equipment 2 _____

Explanation _____

_____

_____

_____

_____

_____

_____

_____

X855760108

DO NOT WRITE IN THIS MARGIN

11. (b) (continued)

Equipment 3 _____

Explanation _____

_____

_____

_____

_____

_____

_____

_____

Equipment 4 _____

Explanation _____

_____

_____

_____

_____

_____

_____

_____

[Turn over

X855760109

MARKS | DO NOT WRITE IN THIS MARGIN

11. (continued)

(c) Explain how the photographer has used compositional techniques for visual effect in this image. **4**

DO NOT WRITE IN THIS MARGIN

11. (c) (continued)

X855760111

MARKS | DO NOT WRITE IN THIS MARGIN

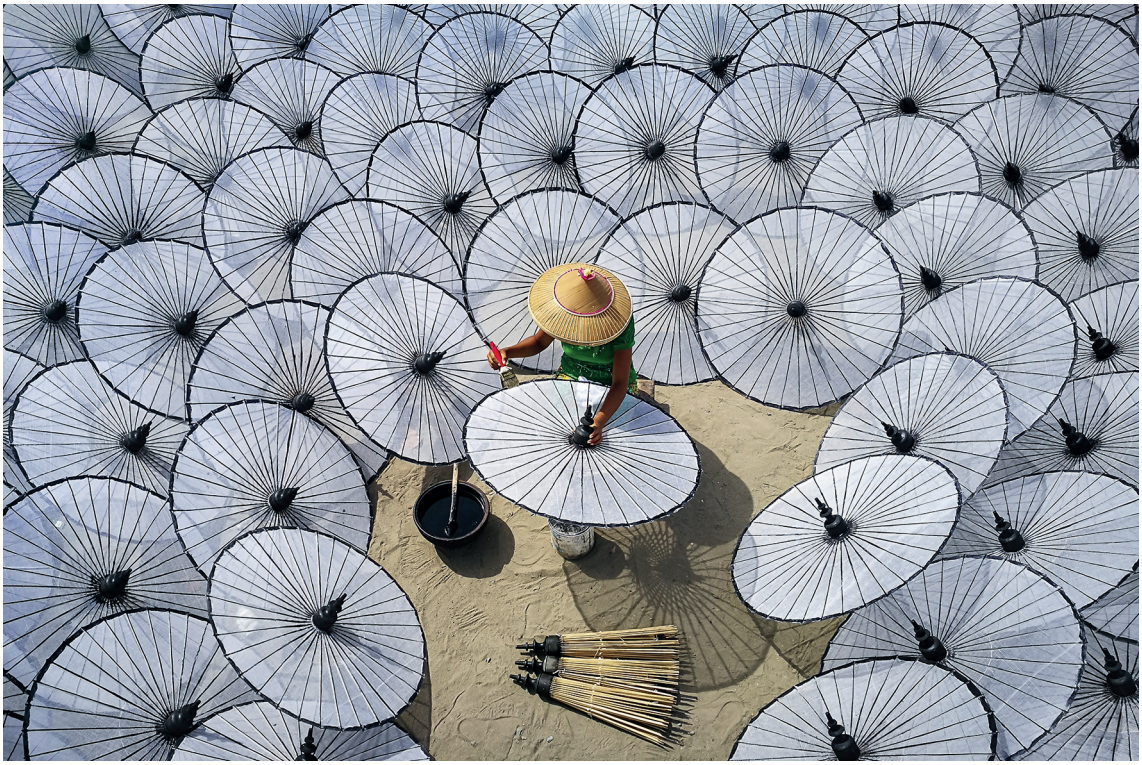

Refer to this image on the supplementary sheet when answering question 12.

Among the white umbrellas (2018) by Aung ThuYa

12. Discuss the **technical** and **creative** factors which the photographer would have considered when setting up this shot. **10**

DO NOT WRITE IN THIS MARGIN

12. (continued)

X855760113

DO NOT WRITE IN THIS MARGIN

12. (continued)

X855760114

DO NOT WRITE IN THIS MARGIN

12. (continued)

X855760115

DO NOT WRITE IN THIS MARGIN

12. (continued)

[END OF QUESTION PAPER]

X855760116

DO NOT WRITE IN THIS MARGIN

ADDITONAL SPACE FOR ANSWERS

X855760117

DO NOT WRITE IN THIS MARGIN

ADDITONAL SPACE FOR ANSWERS

X855760118

[BLANK PAGE]

DO NOT WRITE ON THIS PAGE

X855760119

[BLANK PAGE]

DO NOT WRITE ON THIS PAGE

Acknowledgement of copyright

Section 1 Question 2	Jock115/shutterstock.com
Section 1 Question 4	Water drip — Margaret Clavell/shutterstock.com
	Woman in Office — Monkey Business Images/shutterstock.com
	Shopping Trolley — hxdyl/shutterstock.com
	Waterfall — James Wheeler/shutterstock.com
Section 1 Question 5	rocco d'errico/shutterstock.com
Section 1 Question 8	Exclusive Dn/shutterstock.com
Section 1 Question 10	Franziska Locher/shutterstock.com
Section 2 Question 11	Image, “Smoke and Water” by Gavin Hardcastle.
Section 2 Question 12	Image, “Among the White Umbrellas” by Aung ThuYa.

SQA has made every effort to trace the owners of copyright of this item and seek permissions. We are happy to discuss permission requirements and incorporate any missing acknowledgement. Please contact question.papers@sqa.org.uk.

X855760120