National
Qualifications
2025

X857/76/12

Physics
Paper 1 — Multiple choice

THURSDAY, 15 MAY

9:00 AM – 9:45 AM

Total marks — 25

Attempt ALL questions.

You may use a calculator.

Instructions for the completion of Paper 1 are given on *page 02* of your answer booklet X857/76/02.

Record your answers on the answer grid on *page 03* of your answer booklet.

Reference may be made to the data sheet on *page 02* of this question paper and to the relationships sheet X857/76/22.

Space for rough work is provided at the end of this booklet.

Before leaving the examination room you must give your answer booklet to the Invigilator; if you do not, you may lose all the marks for this paper.

SQA

X857761 2

A/HTP

DATA SHEET

COMMON PHYSICAL QUANTITIES

Quantity	Symbol	Value	Quantity	Symbol	Value
Speed of light in vacuum	c	3.00×10^{8} m s^{-1}	Planck's constant	h	6.63×10^{-34} J s
Magnitude of the charge on an electron	e	1.60×10^{-19} C	Mass of electron	m_e	9.11×10^{-31} kg
Universal Constant of Gravitation	G	6.67×10^{-11} m^3 kg^{-1} s^{-2}	Mass of neutron	m_n	1.675×10^{-27} kg
Gravitational acceleration on Earth	g	9.8 m s^{-2}	Mass of proton	m_p	1.673×10^{-27} kg
Hubble's constant	H_0	2.3×10^{-18} s^{-1}	Speed of sound in air	v_{air}	3.40×10^{2} m s^{-1}

REFRACTIVE INDICES

The refractive indices refer to sodium light of wavelength 589 nm and to substances at a temperature of 273 K.

Substance	Refractive index	Substance	Refractive index
Diamond	2.42	Water	1.33
Crown glass	1.50	Air	1.00

SPECTRAL LINES

Element	Wavelength (nm)	Colour
Hydrogen	656	Red
	486	Blue-green
	434	Blue-violet
	410	Violet
	397	Ultraviolet
	389	Ultraviolet
Sodium	589	Yellow

Element	Wavelength (nm)	Colour
Cadmium	644	Red
	509	Green
	480	Blue

Lasers

Element	Wavelength (nm)	Colour
Carbon dioxide	9550 } 10 590 }	Infrared
Helium-neon	633	Red

PROPERTIES OF SELECTED MATERIALS

Substance	Density (kg m^{-3})	Melting point (K)	Boiling point (K)
Aluminium	2.70×10^{3}	933	2623
Copper	8.96×10^{3}	1357	2853
Ice	9.20×10^{2}	273	. . . .
Sea Water	1.02×10^{3}	264	377
Water	1.00×10^{3}	273	373
Air	1.29	. . . .	. . . .
Hydrogen	9.0×10^{-2}	14	20

The gas densities refer to a temperature of 273 K and a pressure of 1.01×10^{5} Pa.

Looking for more resources? Visit https://sqa.my/ – Scotland's #1 Past Paper Archive

Total marks — 25

Attempt ALL questions

1. A car accelerates uniformly from rest and travels a distance of 18 m in 3.0 seconds.

   The speed of the car at 3.0 seconds is

   A $4.0\ m\,s^{-1}$

   B $6.0\ m\,s^{-1}$

   C $12\ m\,s^{-1}$

   D $36\ m\,s^{-1}$

   E $54\ m\,s^{-1}$.

[Turn over

Looking for more resources? Visit https://sqa.my/ - Scotland's #1 Past Paper Archive

2. A ball is thrown vertically upwards and then falls back to its starting position.
Which of the following acceleration-time graphs represents the motion of the ball?

A

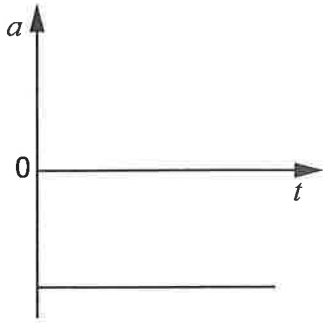

B

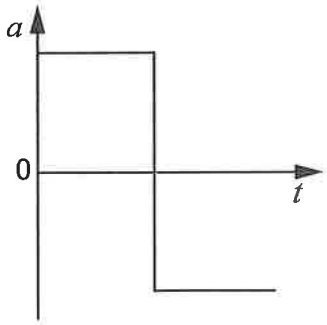

C

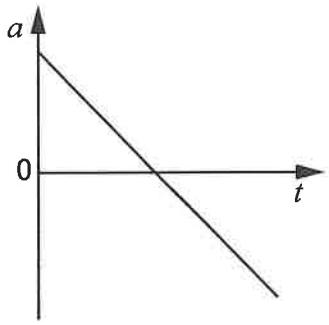

D

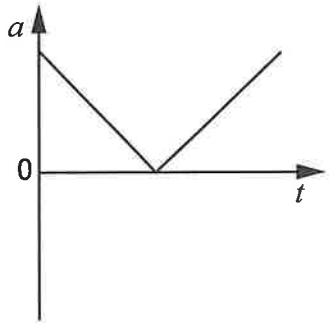

E

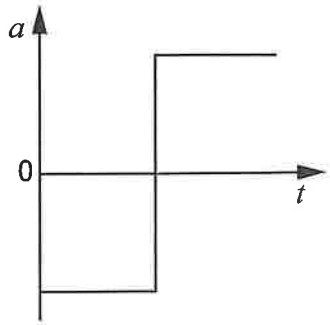

Looking for more resources? Visit https://sqa.my/ – Scotland's #1 Past Paper Archive

3.

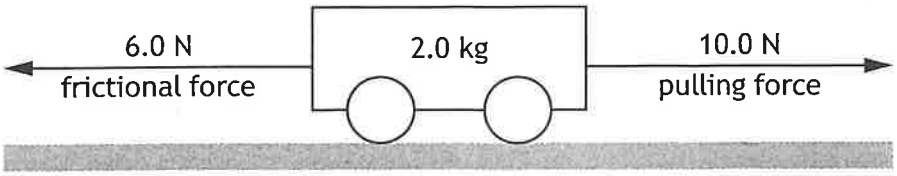

A force of 10.0 N pulls a trolley of mass 2.0 kg along a horizontal surface.

The total frictional force acting on the trolley is 6.0 N.

The acceleration of the trolley is

A $2.0\ \mathrm{m\,s^{-2}}$

B $3.0\ \mathrm{m\,s^{-2}}$

C $5.0\ \mathrm{m\,s^{-2}}$

D $8.0\ \mathrm{m\,s^{-2}}$

E $10.0\ \mathrm{m\,s^{-2}}$.

4.

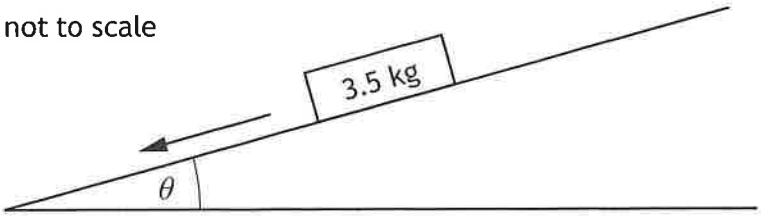

A block of wood of mass 3.5 kg slides down a slope. The block of wood has a constant acceleration of $2.3\ \mathrm{m\,s^{-2}}$ down the slope.

The force of friction acting on the block is 6.4 N.

The angle of the slope θ is

A 2.8°

B 11°

C 14°

D 25°

E 65°.

[Turn over

Looking for more resources? Visit https://sqa.my/ - Scotland's #1 Past Paper Archive

5. An object is released from rest at a height of 1.6 m above the ground.
The mass of the object is 0.20 kg.
The maximum speed of the object just before it hits the ground is

A $4.0\ m\,s^{-1}$
B $5.6\ m\,s^{-1}$
C $13\ m\,s^{-1}$
D $16\ m\,s^{-1}$
E $31\ m\,s^{-1}$.

6. A ball of mass 0.164 kg is dropped from rest and falls towards the ground.
The ball collides with the ground and rebounds upwards.
The speed of the ball just before it hits the ground is $4.85\ m\,s^{-1}$.
The ball is in contact with the ground for 0.180 s.
The speed of the ball immediately after it rebounds from the ground is $3.96\ m\,s^{-1}$.
The mean force exerted by the ball on the ground during the collision is

A 0.146 N
B 0.811 N
C 0.645 N
D 1.44 N
E 8.03 N.

Looking for more resources? Visit https://sqa.my/ – Scotland's #1 Past Paper Archive

7. Two samples of modelling clay, X and Y, have the same shape and mass.

Sample X is made of a softer clay than sample Y.

The samples are both released from the same height and fall towards the ground.

Both samples come to rest when they collide with the ground.

A student makes the following statements about the samples colliding with the ground.

I Sample X comes to rest in less time than sample Y.

II The mean force exerted by the ground on sample X is less than the mean force exerted by the ground on sample Y.

III The change in momentum of sample X is less than the change in momentum of sample Y.

Which of these statements is/are correct?

A I only

B II only

C I and II only

D I and III only

E II and III only

8. The Large Hadron Collider (LHC) is contained in a circular tunnel.

A technician working at the LHC measures the length of the tunnel to be 26.7 km.

Protons in the tunnel are accelerated to a speed of $0.999c$.

The length of the tunnel in the frame of reference of the protons is

A 0.844 km

B 1.19 km

C 26.7 km

D 597 km

E 844 km.

[Turn over

Looking for more resources? Visit https://sqa.my/ - Scotland's #1 Past Paper Archive

9. A student makes the following statements about cosmic microwave background radiation.

I Cosmic microwave background radiation provides evidence for the Big Bang theory.

II Cosmic microwave background radiation reaches the Earth from all directions.

III Measurements of the peak wavelength of cosmic microwave background radiation indicate that the average temperature of the Universe was lower in the past than it is now.

Which of these statements is/are correct?

A I only

B II only

C I and II only

D II and III only

E I, II and III

10.

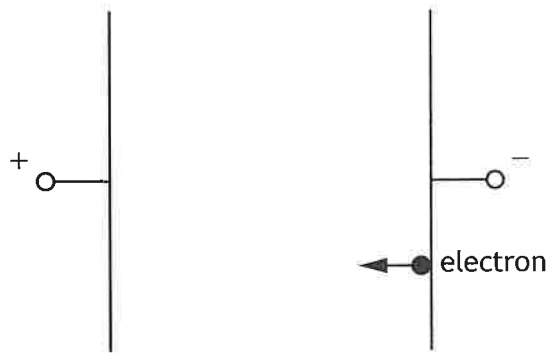

A potential difference of 1.2 kV is applied across two parallel metal plates in a vacuum. An electron is released from rest at the negative plate as shown.

The speed of the electron just before it reaches the positive plate is

A 1.9×10^{-16} m s^{-1}

B 6.5×10^{5} m s^{-1}

C 2.1×10^{7} m s^{-1}

D 4.2×10^{11} m s^{-1}

E 4.2×10^{14} m s^{-1}.

Looking for more resources? Visit https://sqa.my/ - Scotland's #1 Past Paper Archive

11.

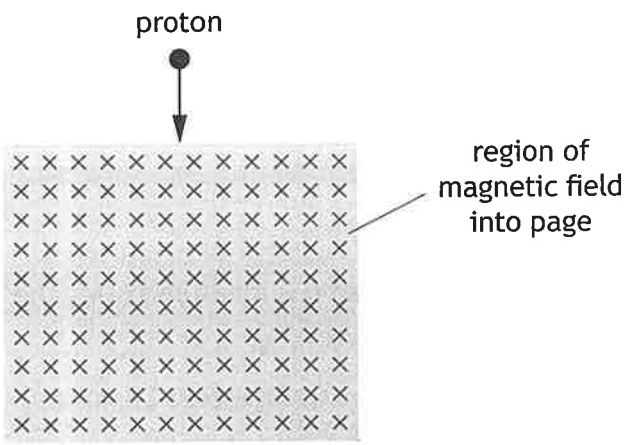

A proton enters a region of magnetic field as shown.

The direction of the force exerted by the magnetic field on the proton as it enters the field is

A into the page

B out of the page

C towards the left of the page

D towards the bottom of the page

E towards the right of the page.

12. The following statement represents a nuclear reaction.

$$^{226}_{88}\text{Ra} \rightarrow {}^{222}_{86}\text{Rn} + \text{X}$$

X represents

A an alpha particle

B a beta particle

C a neutrino

D a neutron

E a proton.

[Turn over

Looking for more resources? Visit https://sqa.my/ – Scotland's #1 Past Paper Archive

13.

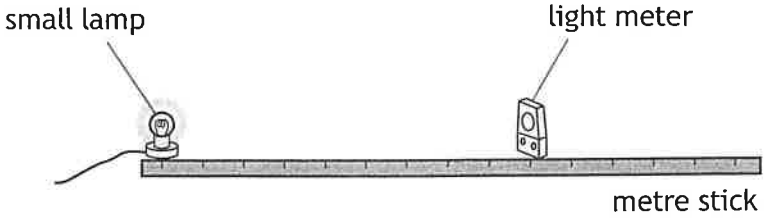

A small lamp is placed 0.40 m from a light meter in a darkened room.

The irradiance of the light from the lamp is measured using the light meter.

The irradiance at this distance is 20 mW m^{-2}.

The light meter is now moved until the irradiance is 80 mW m^{2}.

The distance between the lamp and the light meter is now

A 0.04 m

B 0.10 m

C 0.20 m

D 0.80 m

E 1.60 m.

14.

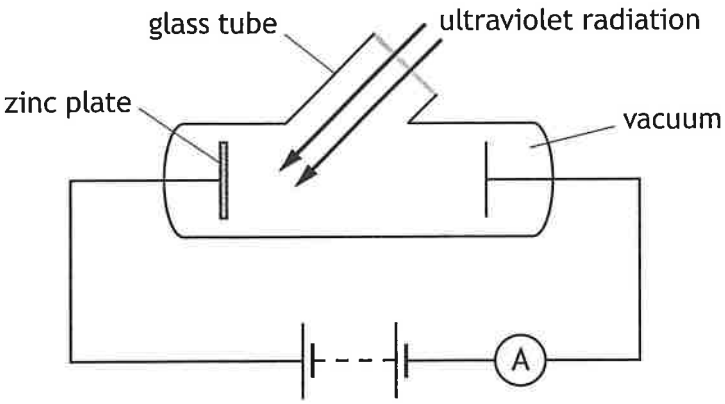

A student sets up the following apparatus to investigate photoemission from a zinc plate.

The reading on the ammeter can be increased by

A replacing the ultraviolet radiation with visible light

B replacing the ultraviolet radiation with infrared radiation

C decreasing the irradiance at the zinc plate

D reversing the connections to the battery

E allowing air into the glass tube.

Looking for more resources? Visit https://sqa.my/ - Scotland's #1 Past Paper Archive

15. Ultraviolet radiation of wavelength 250 nm is incident on a metal surface.

The work function of the metal is 3.1×10^{-19} J.

The energy of each photon of the ultraviolet radiation is

A 1.7×10^{-40} J

B 3.1×10^{-19} J

C 4.9×10^{-19} J

D 8.0×10^{-19} J

E 1.1×10^{-18} J.

[Turn over

Looking for more resources? Visit https://sqa.my/ – Scotland's #1 Past Paper Archive

16.

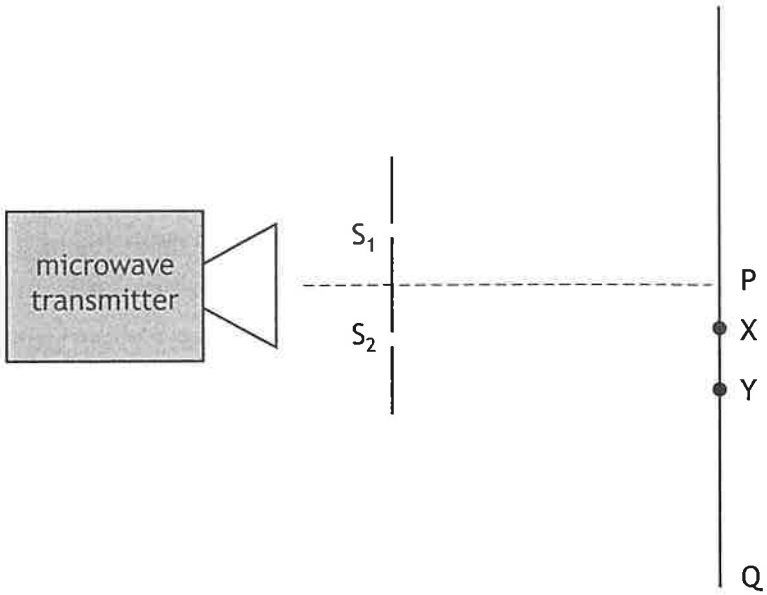

A student sets up the apparatus shown to produce an interference pattern.

S_1 and S_2 provide coherent sources of microwave radiation.

A radiation detector is moved along the line from P to Q.

The first minimum is detected at point X.

The distance from S_1 to X is 300 mm.

The distance from S_2 to X is 250 mm.

The second minimum is detected at Y.

The path difference $S_1Y - S_2Y$ is

A 25 mm

B 75 mm

C 100 mm

D 150 mm

E 250 mm.

Looking for more resources? Visit https://sqa.my/ – Scotland's #1 Past Paper Archive

17.

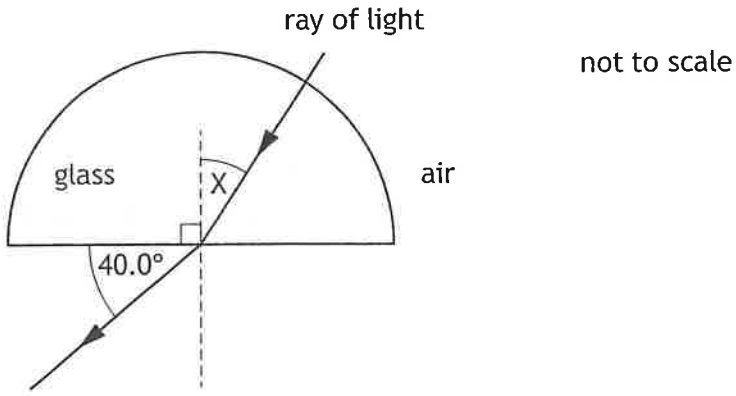

A ray of monochromatic light passes through a glass block into air as shown.

The critical angle for the glass block is 37.0° for this light.

Angle X is

A 22.8°

B 27.5°

C 30.7°

D 62.5°

E 67.2°.

18. A ray of monochromatic light in air has speed c, wavelength λ, and frequency f.

The ray of light passes from air into a substance.

The refractive index of the substance is 2.0 for this light.

Which row in the table shows the speed, wavelength, and frequency of the light in the substance?

	Speed	Wavelength	Frequency
A	c	λ	f
B	c	2λ	$0.5f$
C	$0.5c$	2λ	f
D	$0.5c$	0.5λ	$0.5f$
E	$0.5c$	0.5λ	f

[Turn over

Looking for more resources? Visit https://sqa.my/ – Scotland's #1 Past Paper Archive

19.

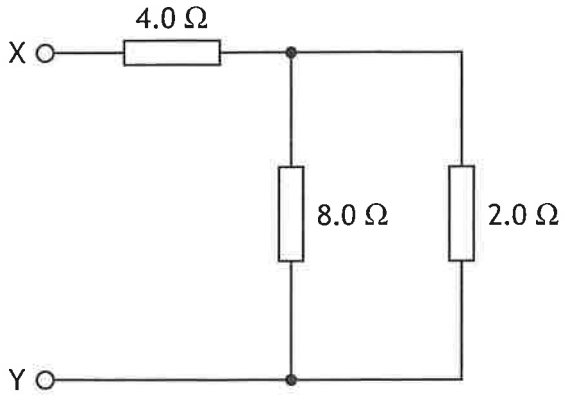

A circuit is set up as shown.

The total resistance between X and Y is

A 1.1 Ω

B 1.7 Ω

C 4.6 Ω

D 5.6 Ω

E 14 Ω.

20. In the circuits shown below, the lamps are identical. The power supply has negligible internal resistance.

In which circuit is the greatest power dissipated in the lamp?

A

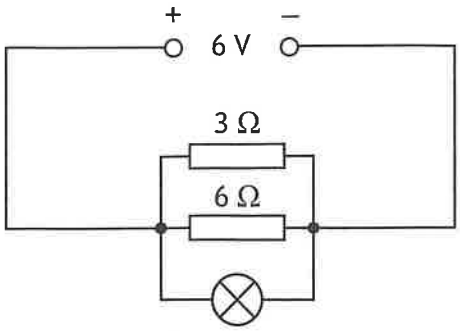

B

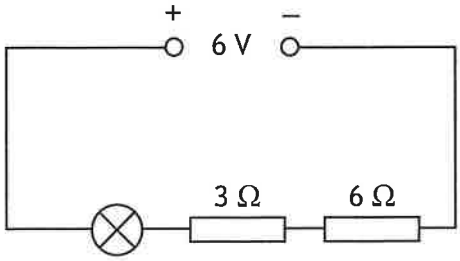

C

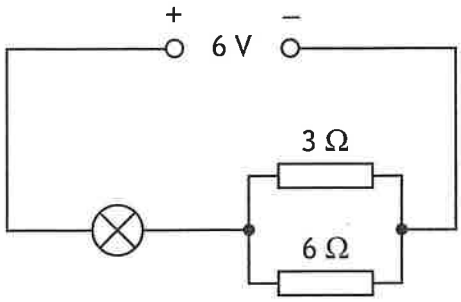

D

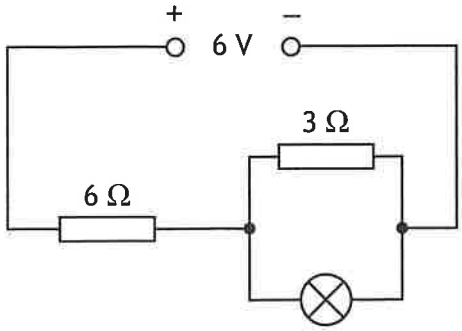

E

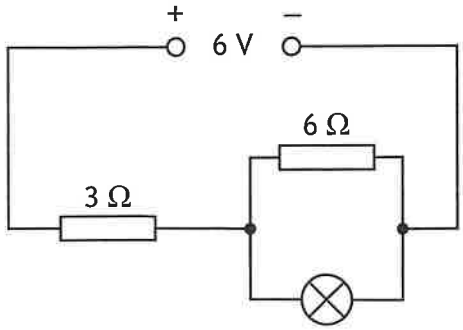

[Turn over

Looking for more resources? Visit https://sqa.my/ – Scotland's #1 Past Paper Archive

21.

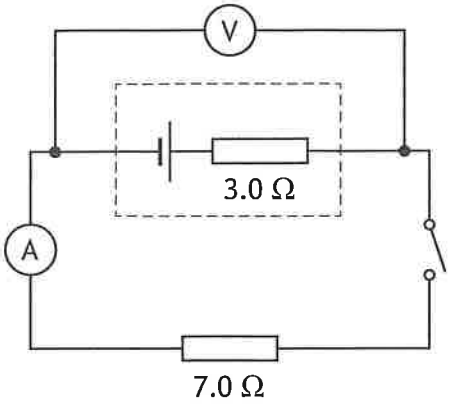

A 7.0 Ω resistor is connected to a cell as shown.

The internal resistance of the cell is 3.0 Ω.

The switch is now closed.

The reading on the ammeter is 0.15 A.

Which row in the table shows the EMF of the cell and the reading on the voltmeter?

	EMF (V)	Reading on voltmeter (V)
A	0.45	1.05
B	1.05	0.45
C	0.60	0.45
D	1.50	1.05
E	1.50	0.45

Looking for more resources? Visit https://sqa.my/ – Scotland's #1 Past Paper Archive

22.

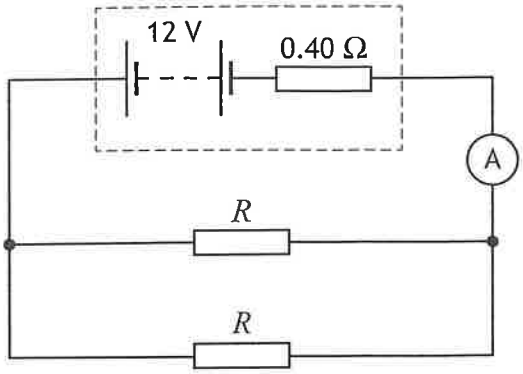

A battery has an EMF of 12 V and an internal resistance of 0.40 Ω.

Two identical resistors each of resistance R are connected to the battery as shown.

The reading on the ammeter is 4.0 A.

The resistance R is

A 0.77 Ω

B 2.6 Ω

C 3.0 Ω

D 3.4 Ω

E 5.2 Ω.

23. A student makes the following statements about red and blue LEDs.

I The gap between the valence band and the conduction band is larger for red LEDs than blue LEDs.

II Red LEDs emit photons of longer wavelength than blue LEDs.

III The potential difference across an LED determines the wavelength of the photons emitted.

Which of these statements is/are correct?

A I only

B II only

C III only

D I and II only

E I, II and III

[Turn over

Looking for more resources? Visit https://sqa.my/ - Scotland's #1 Past Paper Archive

24. A student measures the acceleration of a toy car down a slope.

The experiment is repeated and the following values for the acceleration are recorded.

$0.28\ m\,s^{-2}$ $0.29\ m\,s^{-2}$ $0.34\ m\,s^{-2}$ $0.30\ m\,s^{-2}$ $0.29\ m\,s^{-2}$

Which row in the table shows the mean value of the acceleration and the approximate random uncertainty in the mean value of the acceleration?

	Mean value of the acceleration ($m\,s^{-2}$)	Approximate random uncertainty ($m\,s^{-2}$)
A	0.29	0.01
B	0.29	0.06
C	0.30	0.01
D	0.30	0.06
E	0.34	0.06

25. A black hole can be formed from a star which has become so massive it collapses under its own gravitational force.

The radius r of a black hole is calculated using the relationship

$$r = \frac{2GM}{c^2}$$

where: G is the Universal Constant of Gravitation

M is the mass of the star

c is the speed of light.

A star of mass 1.99×10^{31} kg collapses to form a black hole.

The radius of this black hole is

A 7.37×10^{3} m

B 1.47×10^{4} m

C 2.95×10^{4} m

D 8.85×10^{12} m

E 4.33×10^{15} m.

[END OF QUESTION PAPER]

Looking for more resources? Visit https://sqa.my/ - Scotland's #1 Past Paper Archive